READING TEMPERATURE

Name _____

Score _____

What is the temperature read in each thermometer?

1)

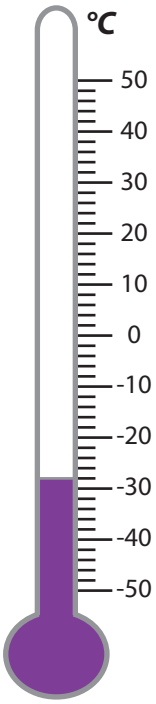

2)

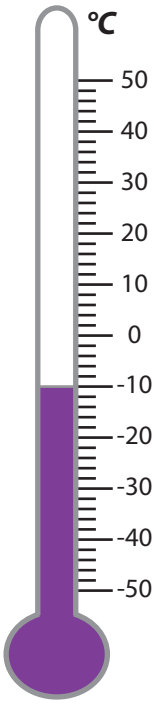

3)

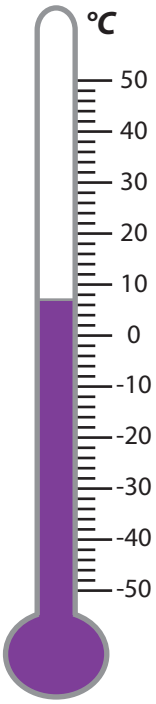

4)

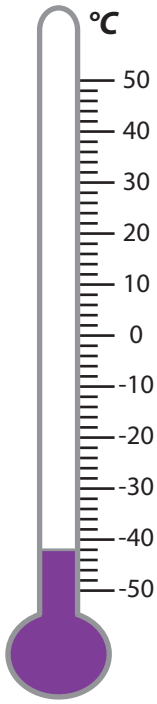

5)

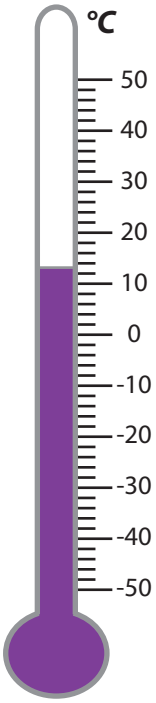

6)

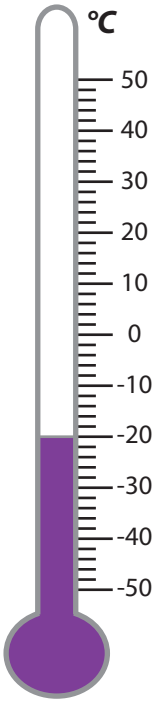

7)

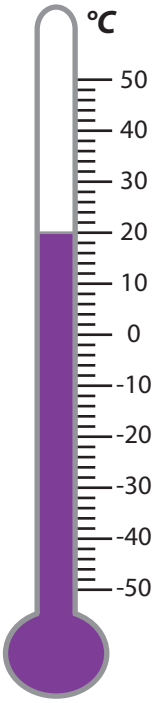

8)

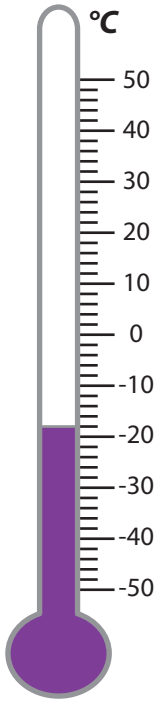

READING TEMPERATURE

Name _____

Score _____

Answer key

What is the temperature read in each thermometer?

1)

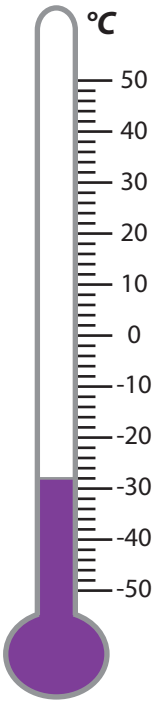

-28 °C

2)

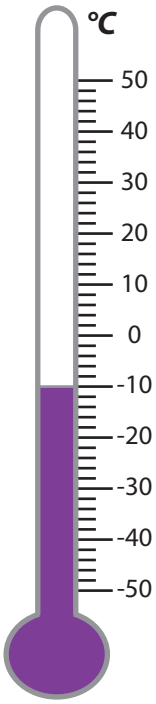

-10 °C

3)

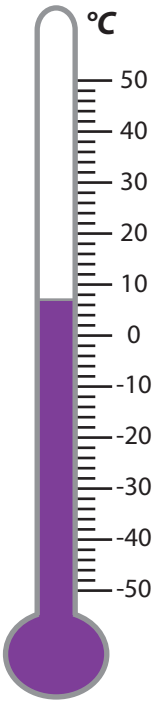

7 °C

4)

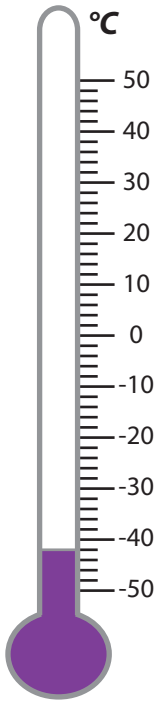

-42 °C

5)

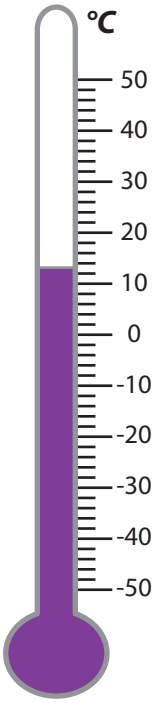

13 °C

6)

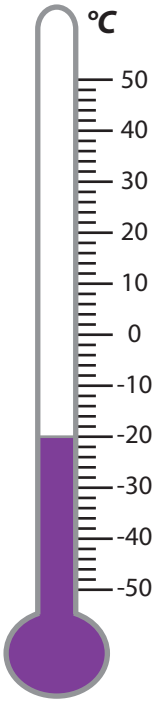

-20 °C

7)

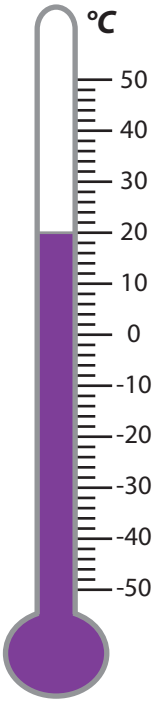

20 °C

8)

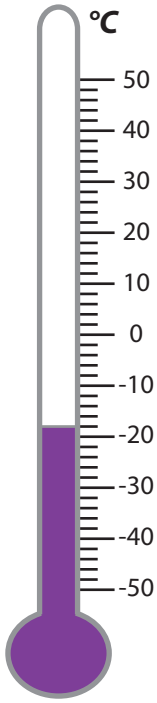

-18 °C