READING TEMPERATURE

Name _____

Score _____

Read the thermometers given below and record the temperature.

1)

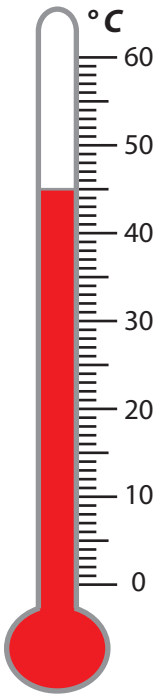

2)

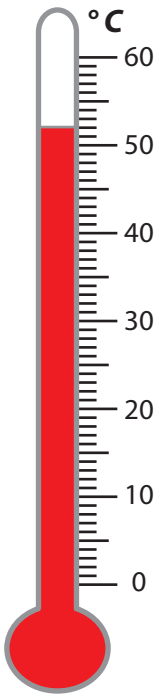

3)

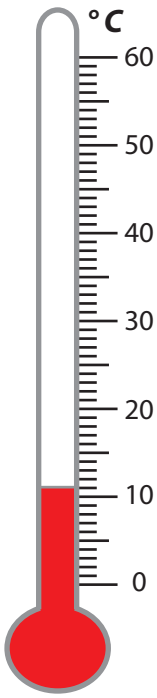

4)

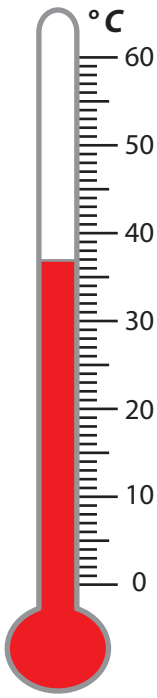

5)

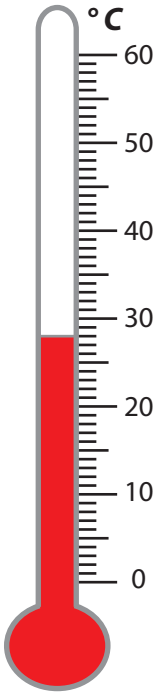

6)

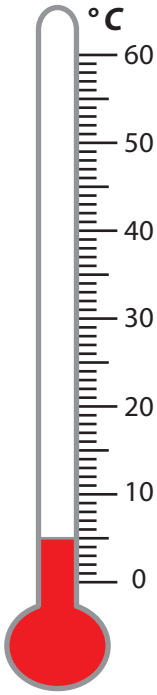

7)

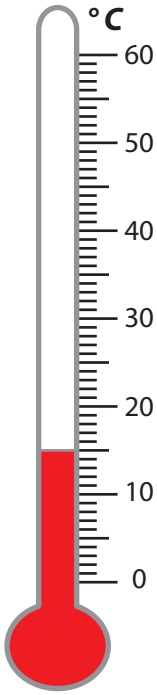

8)

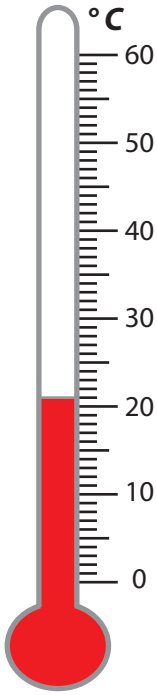

READING TEMPERATURE

Name _____

Score _____

Answer key

Read the thermometers given below and record the temperature.

1) 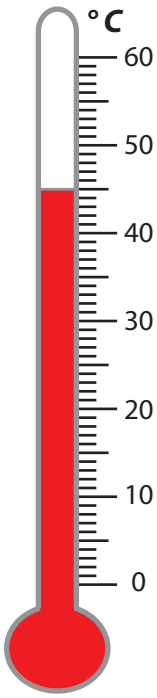

45 °C

2) 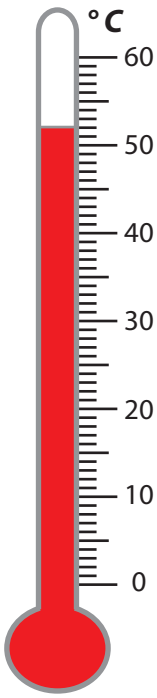

52 °C

3) 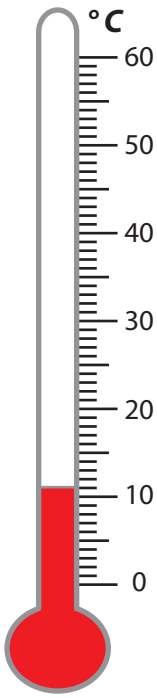

11 °C

4) 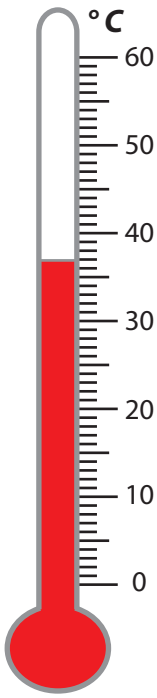

37 °C

5) 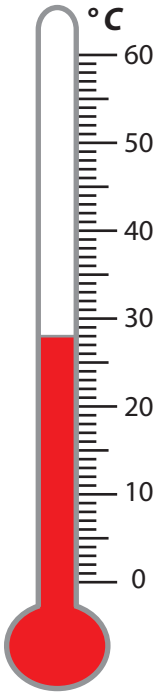

28 °C

6) 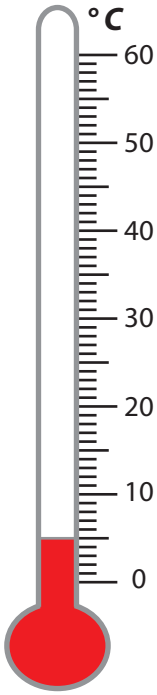

5 °C

7) 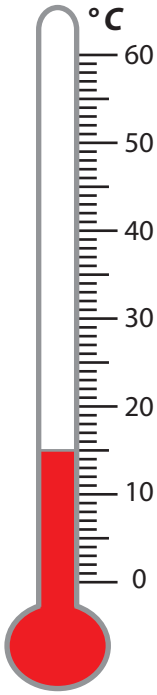

15 °C

8) 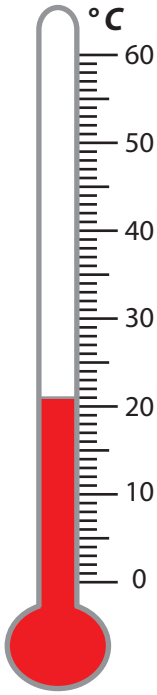

21 °C