READING TEMPERATURE

Name _____

Score _____

Read the thermometers given below and record the temperature.

1)

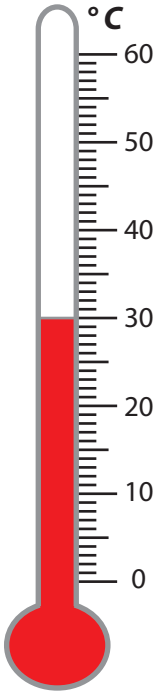

2)

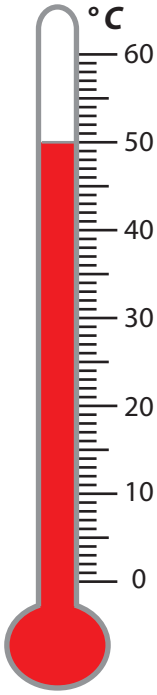

3)

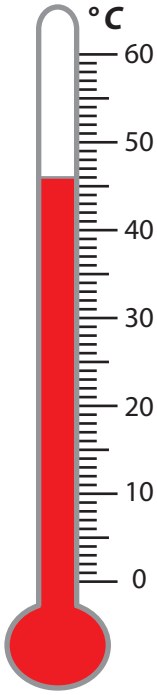

4)

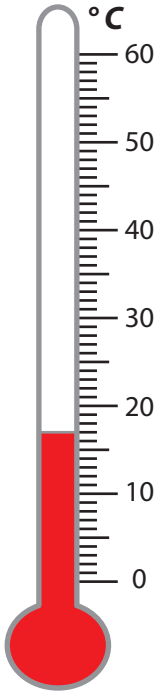

5)

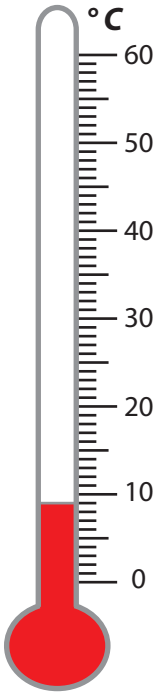

6)

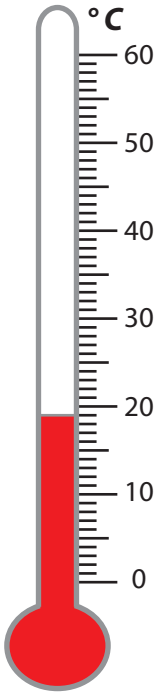

7)

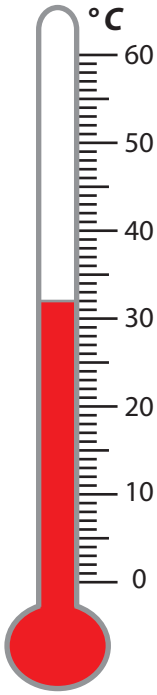

8)

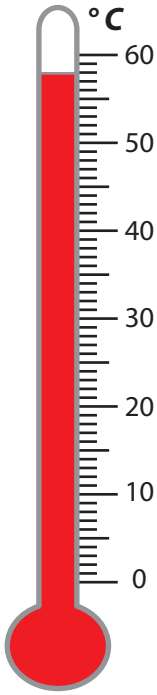

READING TEMPERATURE

Name _____

Score _____

Answer key

Read the thermometers given below and record the temperature.

1)

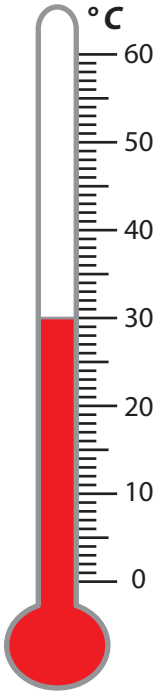

30 °C

2)

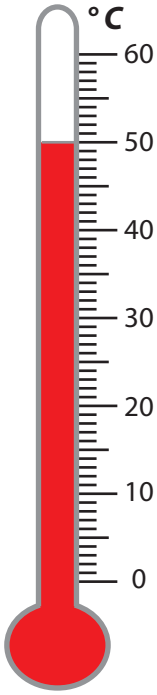

50 °C

3)

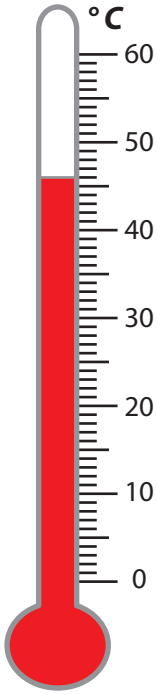

46 °C

4)

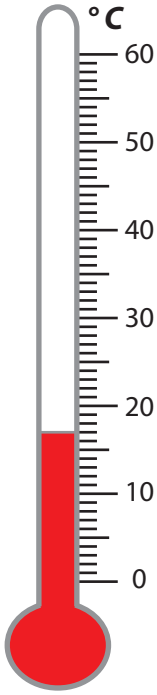

17 °C

5)

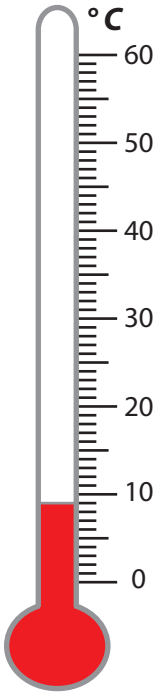

9 °C

6)

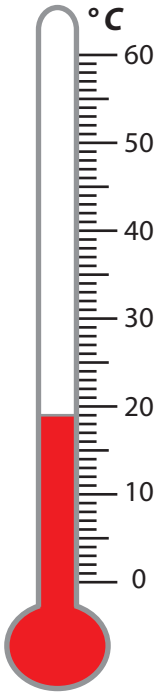

19 °C

7)

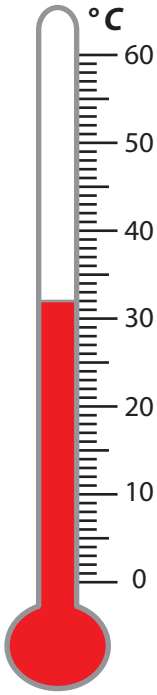

32 °C

8)

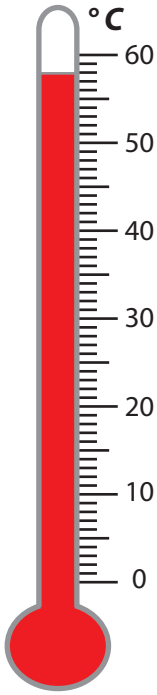

58 °C