




MEASURING WEIGHT

Name _____

Score _____


Use the pointer scale to weigh each item shown.

1)




_____ kg

2)




_____ g

3)




_____ kg

4)




_____ g

5)



_____ kg

6)



_____ kg



MEASURING WEIGHT


Name _____

Score _____

Answer key


Use the pointer scale to weigh each item shown.

1)



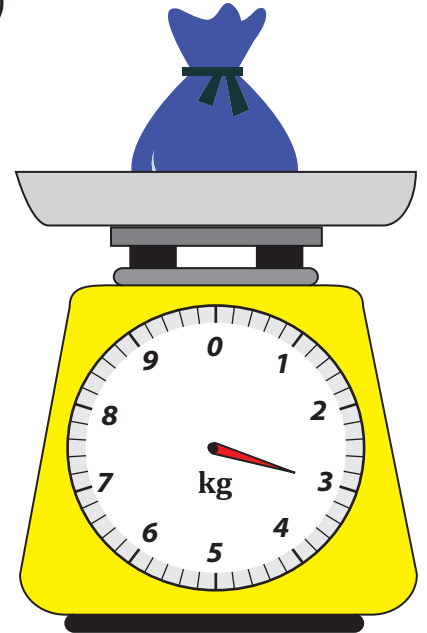
4 kg

2)




400 g

3)



3 kg

4)




600 g

5)



7 kg

6)



2 kg