FRACTIONS

Name _____

Score _____

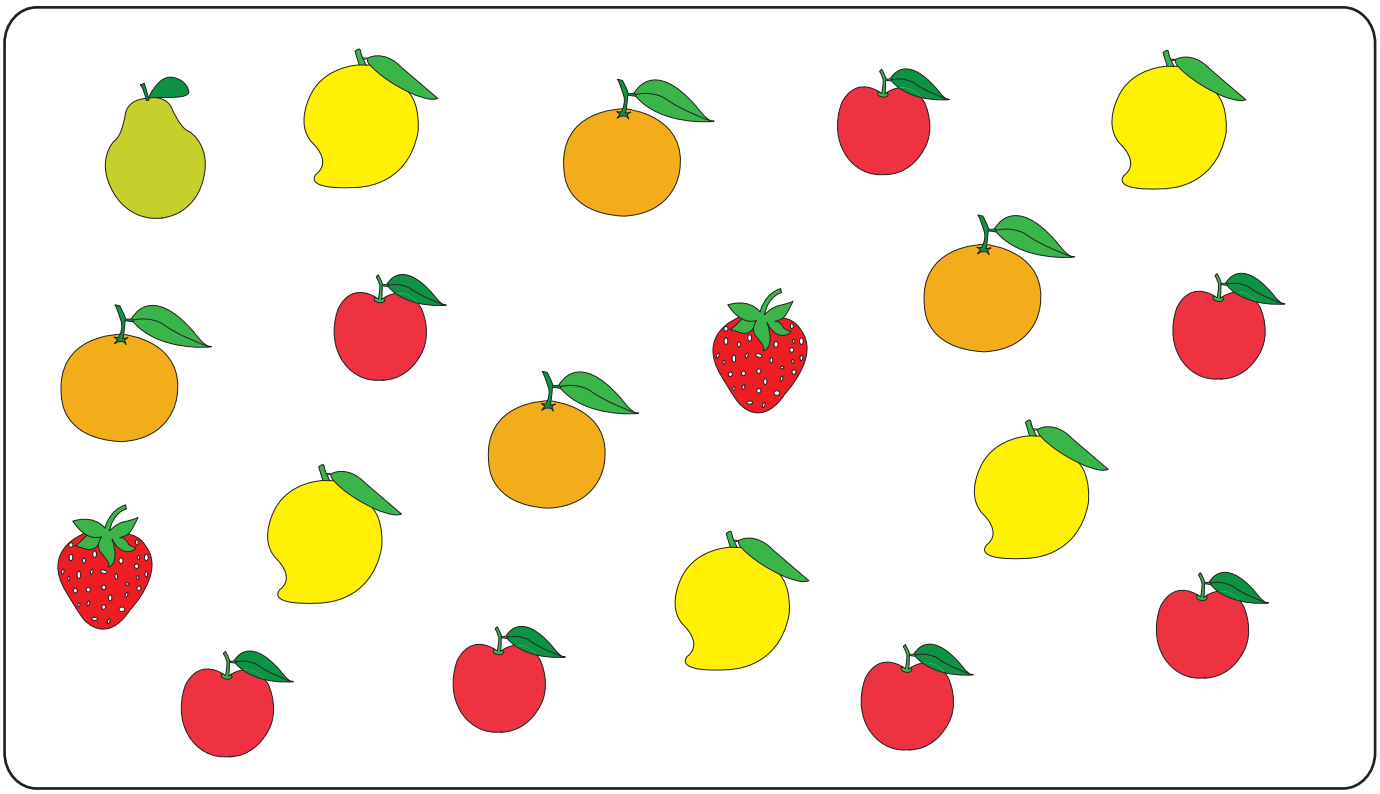

Answer the following.

1) What is the fraction of 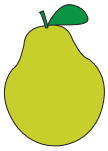 ? _____

2) What is the fraction of 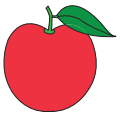 ? _____

3) What is the fraction of 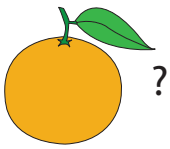 ? _____

4) What is the fraction of 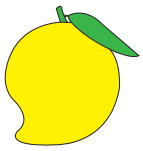 ? _____

5) What is the fraction of 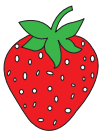 ? _____

FRACTIONS

Answer key

Name _____

Score _____

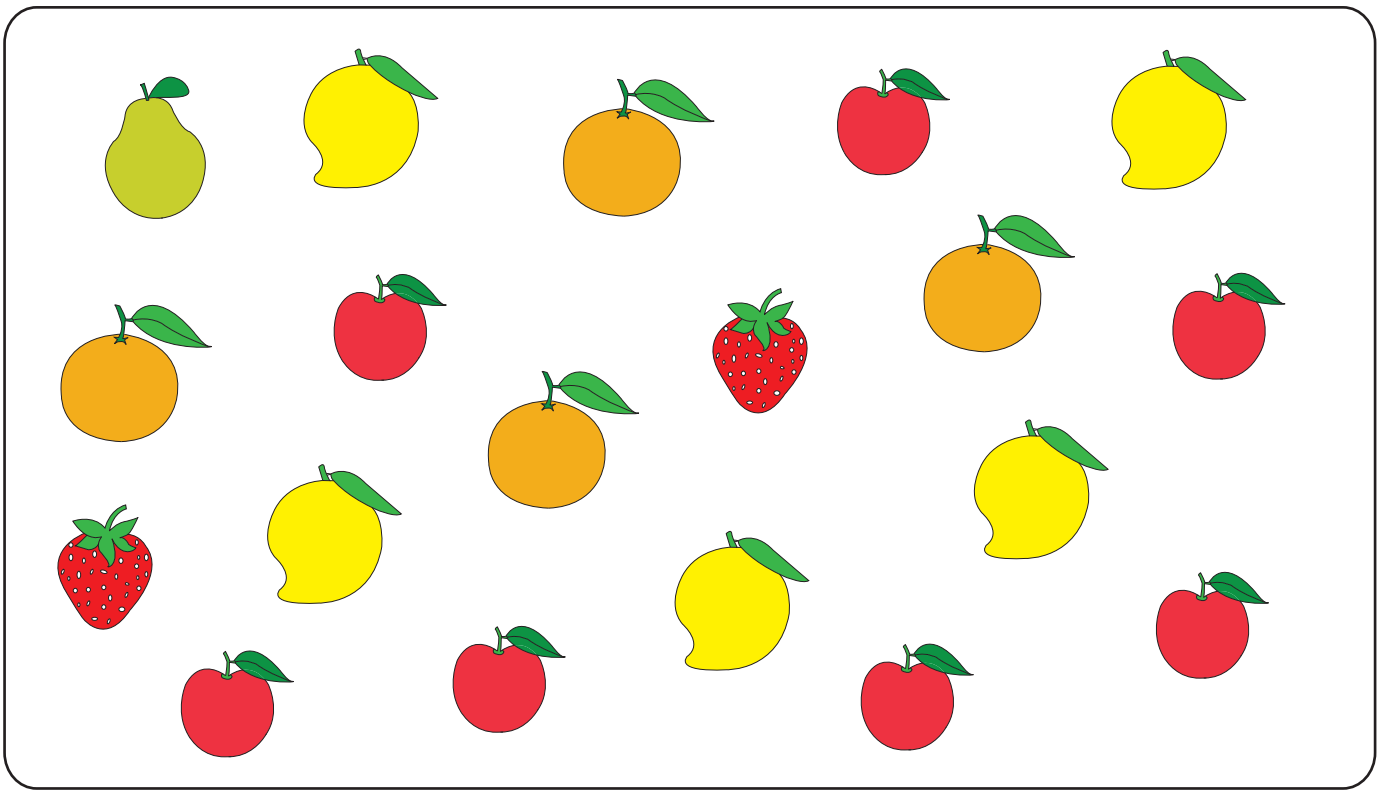

Answer the following.

1) What is the fraction of 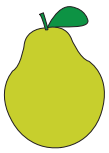 ? $\frac{1}{19}$

2) What is the fraction of 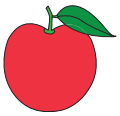 ? $\frac{7}{19}$

3) What is the fraction of 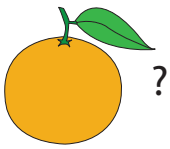 ? $\frac{4}{19}$

4) What is the fraction of 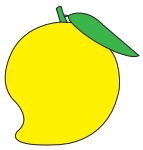 ? $\frac{5}{19}$

5) What is the fraction of 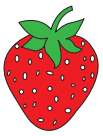 ? $\frac{2}{19}$