FRACTIONS

Name _____

Score _____

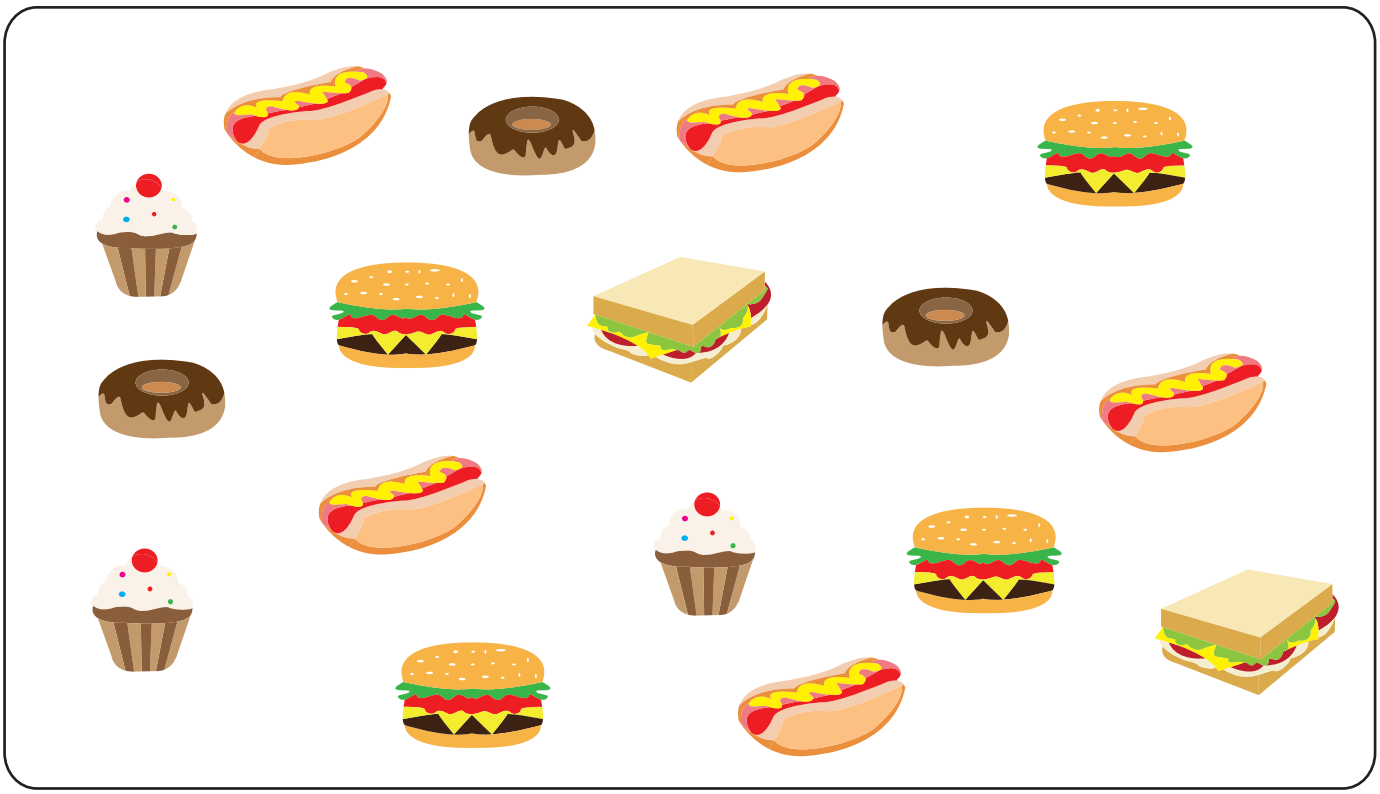

Answer the following.

1) What is the fraction of 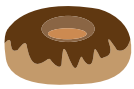 ? _____

2) What is the fraction of 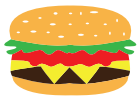 ? _____

3) What is the fraction of 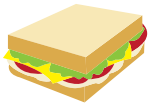 ? _____

4) What is the fraction of 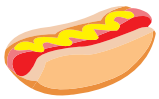 ? _____

5) What is the fraction of 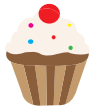 ? _____

FRACTIONS

Answer key

Name _____

Score _____

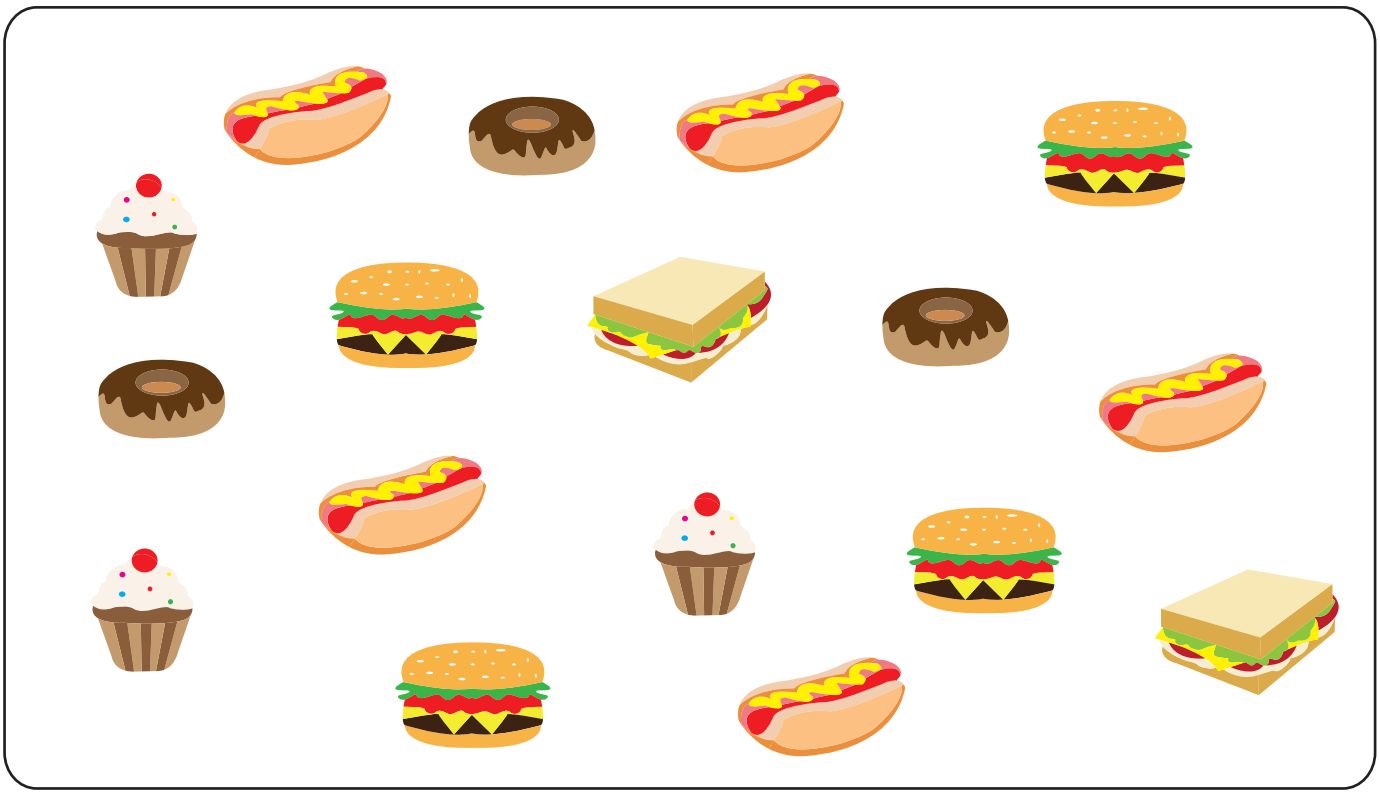

Answer the following.

1) What is the fraction of 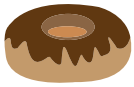 ? $\frac{3}{17}$

2) What is the fraction of 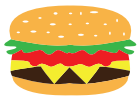 ? $\frac{4}{17}$

3) What is the fraction of 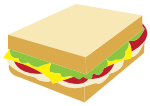 ? $\frac{2}{17}$

4) What is the fraction of 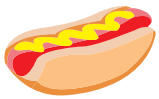 ? $\frac{5}{17}$

5) What is the fraction of 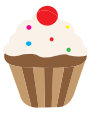 ? $\frac{3}{17}$