FRACTIONS

Name _____

Score _____

What is the fraction of the shaded part?

1)

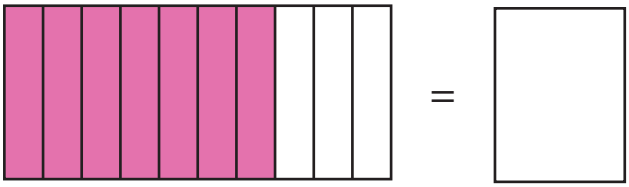

=

2)

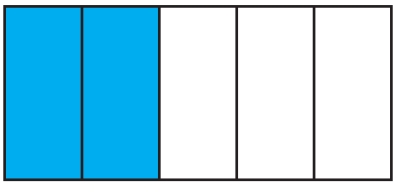

=

3)

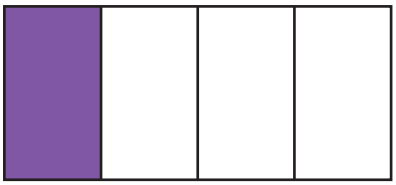

=

4)

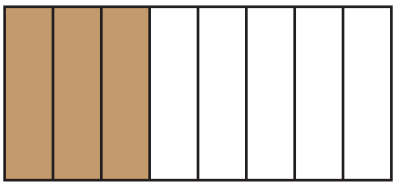

=

Color the figures according to the fractions given.

1)

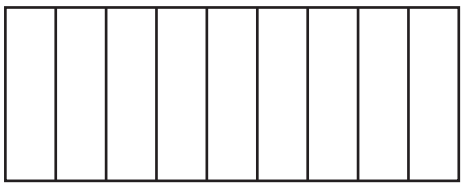

$\frac{5}{9}$ =

2)

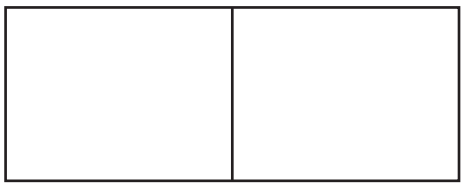

$\frac{1}{2}$ =

3)

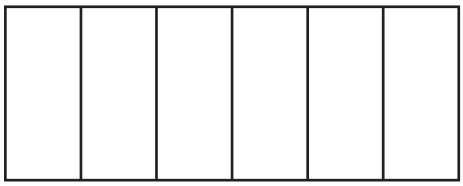

$\frac{2}{6}$ =

4)

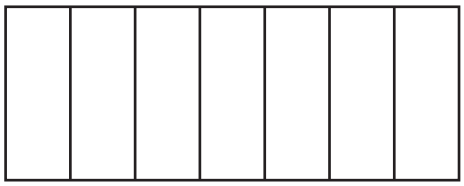

$\frac{3}{7}$ =

FRACTIONS

Name _____

Score _____

Answer key

What is the fraction of the shaded part?

1)

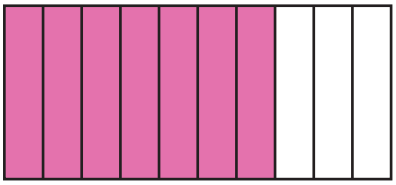

= $\frac{7}{10}$

2)

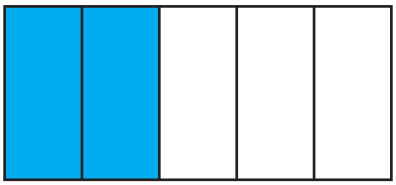

= $\frac{2}{5}$

3)

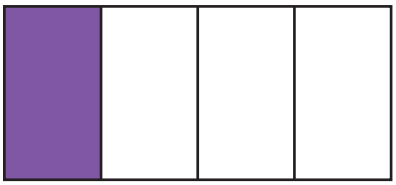

= $\frac{1}{4}$

4)

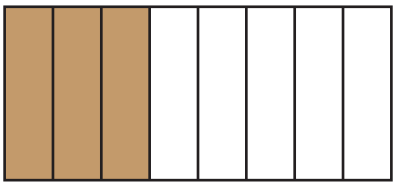

= $\frac{3}{8}$

Color the figures according to the fractions given.

1)

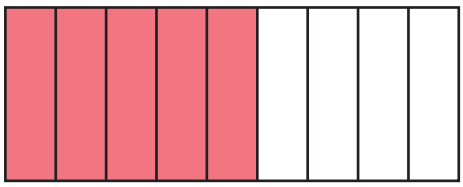

$\frac{5}{9}$ =

2)

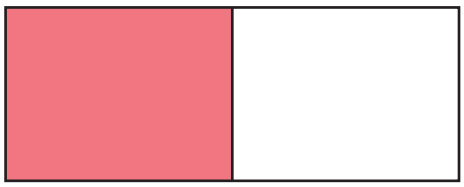

$\frac{1}{2}$ =

3)

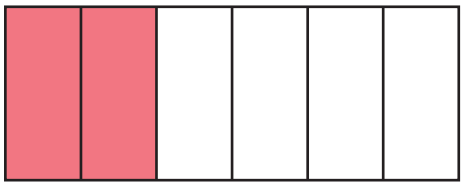

$\frac{2}{6}$ =

4)

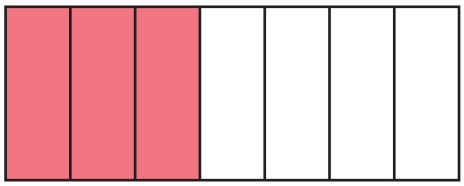

$\frac{3}{7}$ =