FRACTIONS

Name _____

Score _____

What is the fraction of the shaded part?

1)

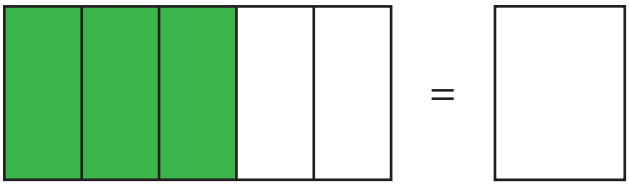

2)

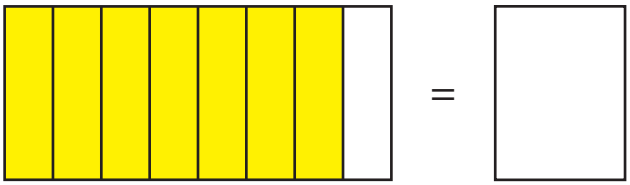

3)

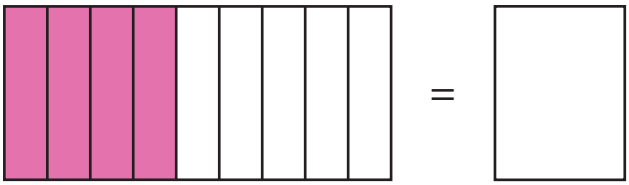

4)

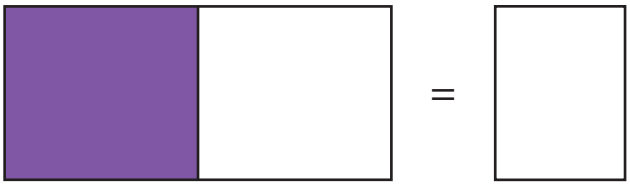

Color the figures according to the fractions given.

1)

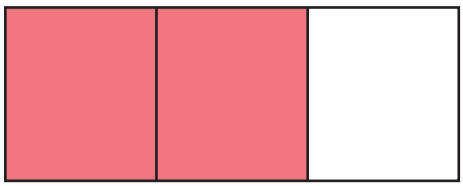

$\frac{2}{3}$ =

2)

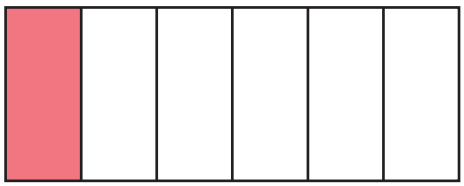

$\frac{1}{6}$ =

3)

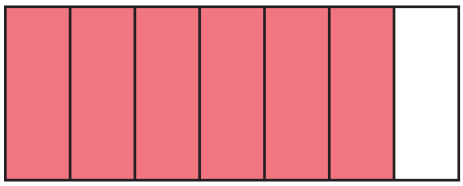

$\frac{6}{7}$ =

4)

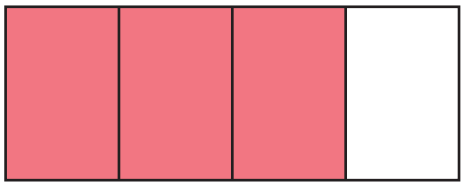

$\frac{3}{4}$ =

FRACTIONS

Name _____

Score _____

Answer key

What is the fraction of the shaded part?

1)

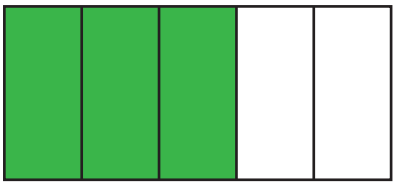

= $\frac{3}{5}$

2)

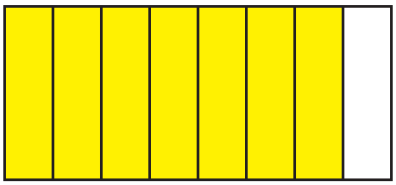

= $\frac{7}{8}$

3)

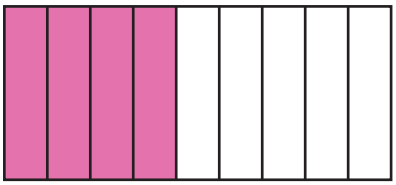

= $\frac{4}{9}$

4)

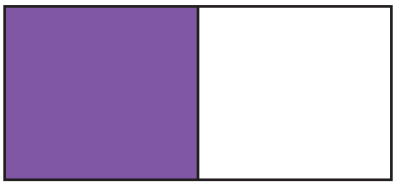

= $\frac{1}{2}$

Color the figures according to the fractions given.

1)

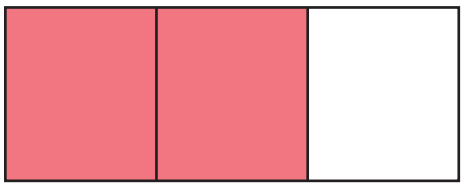

$\frac{2}{3}$ =

2)

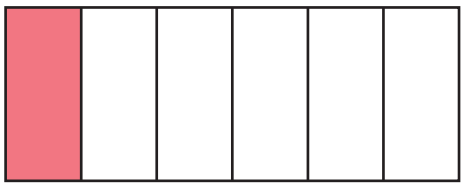

$\frac{1}{6}$ =

3)

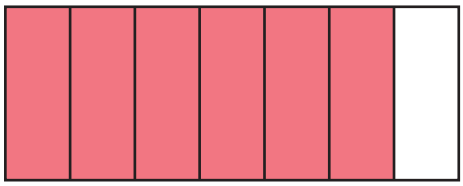

$\frac{6}{7}$ =

4)

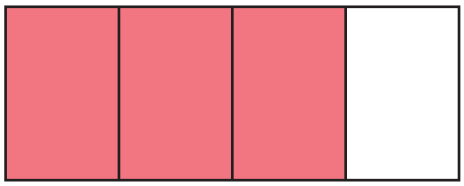

$\frac{3}{4}$ =