FRACTIONS

Name _____

Score _____

What is the fraction of the shaded part?

1)

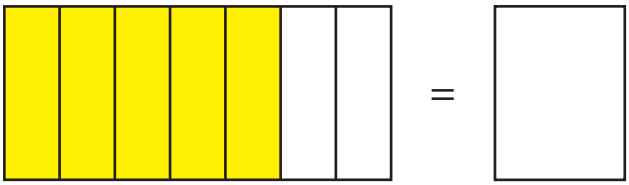

2)

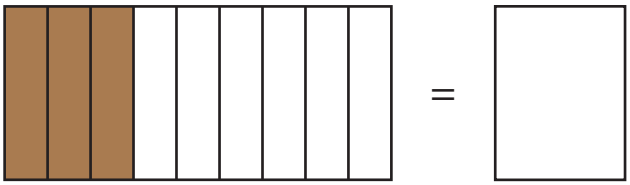

3)

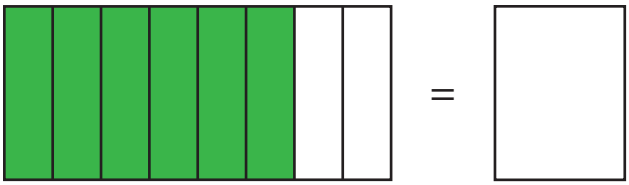

4)

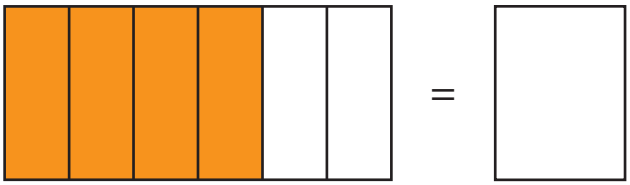

Color the figures according to the fractions given.

1)

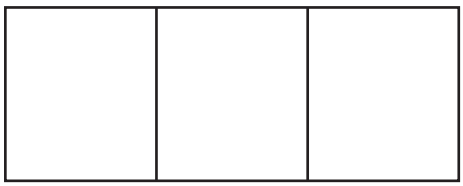

$\frac{1}{3}$ =

2)

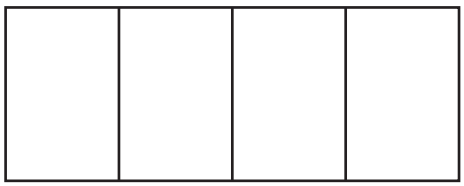

$\frac{2}{4}$ =

3)

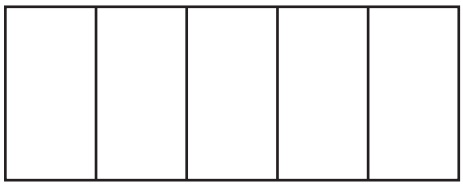

$\frac{4}{5}$ =

4)

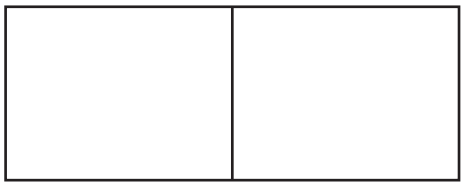

$\frac{1}{2}$ =

FRACTIONS

Name _____

Score _____

Answer key

What is the fraction of the shaded part?

1)

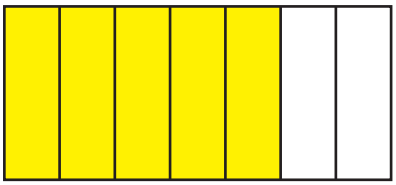

= $\frac{5}{7}$

2)

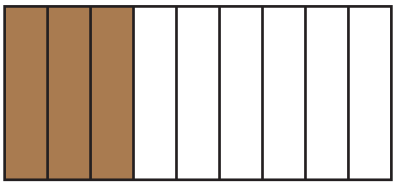

= $\frac{3}{9}$

3)

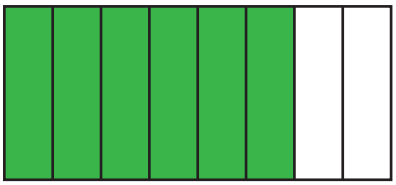

= $\frac{6}{8}$

4)

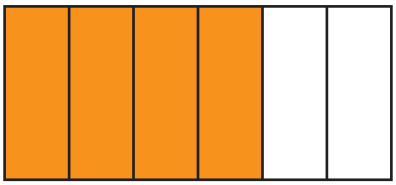

= $\frac{4}{6}$

Color the figures according to the fractions given.

1)

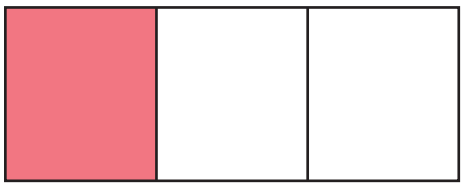

$\frac{1}{3}$ =

2)

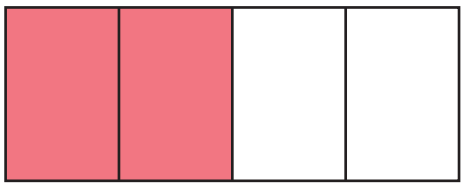

$\frac{2}{4}$ =

3)

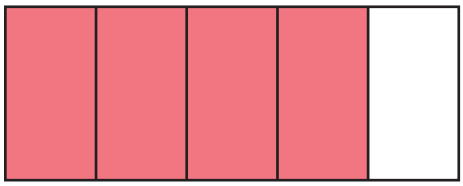

$\frac{4}{5}$ =

4)

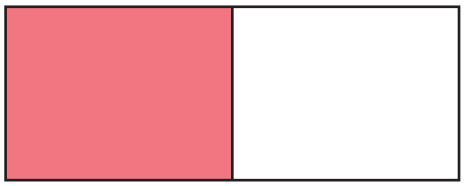

$\frac{1}{2}$ =