FRACTIONS

Name _____

Score _____

What is the fraction of the shaded part?

1) 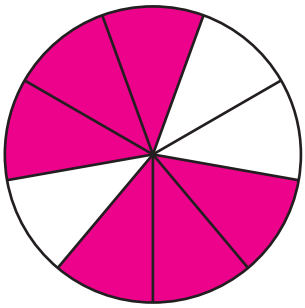 = ☐

2) 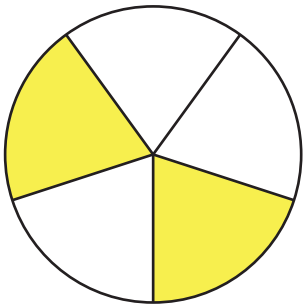 = ☐

3) 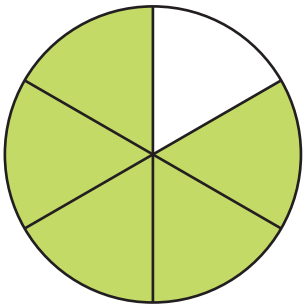 = ☐

4) 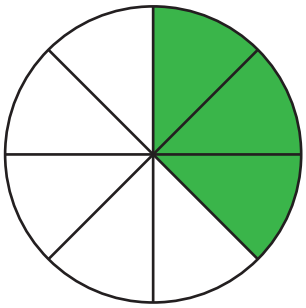 = ☐

Color the figures according to the fractions given.

1) $\frac{1}{2}$ = 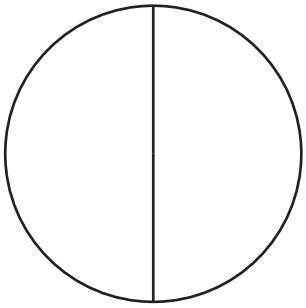

2) $\frac{4}{7}$ = 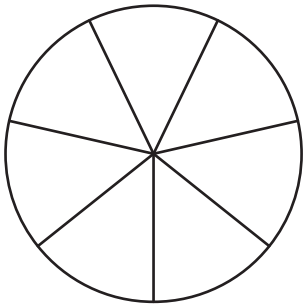

3) $\frac{3}{4}$ = 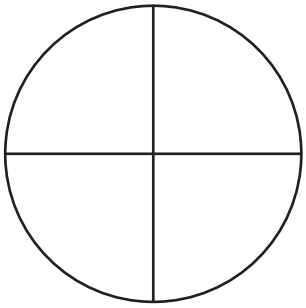

4) $\frac{2}{3}$ = 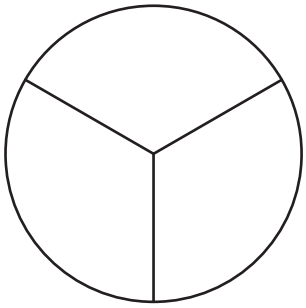

FRACTIONS

Name _____

Score _____

Answer key

What is the fraction of the shaded part?

1) 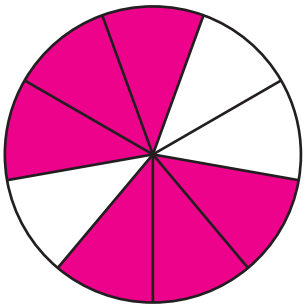 = $\frac{6}{9}$

2) 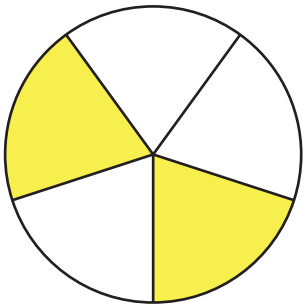 = $\frac{2}{5}$

3) 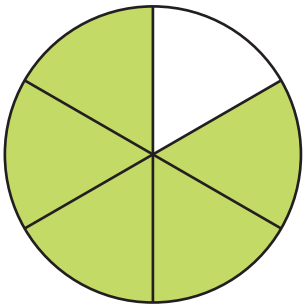 = $\frac{5}{6}$

4) 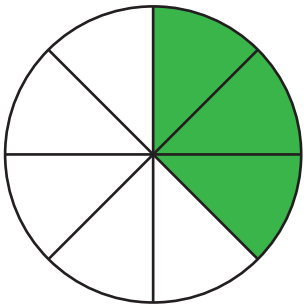 = $\frac{3}{8}$

Color the figures according to the fractions given.

1) $\frac{1}{2}$ = 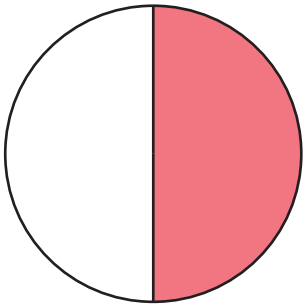

2) $\frac{4}{7}$ = 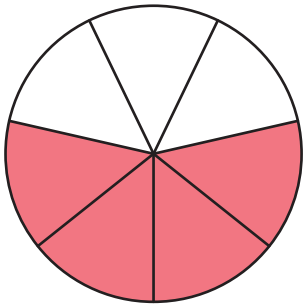

3) $\frac{3}{4}$ = 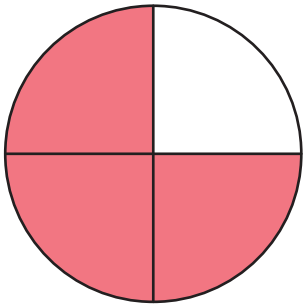

4) $\frac{2}{3}$ = 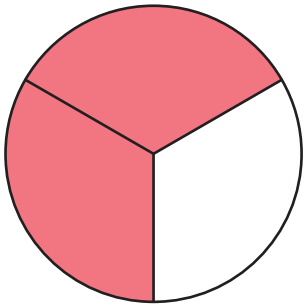