FRACTIONS

Name _____

Score _____

What is the fraction of the shaded part?

1)

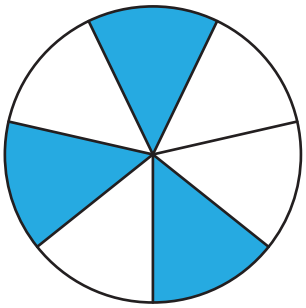

= ☐

2)

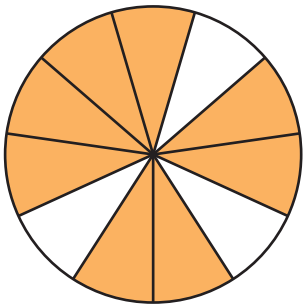

= ☐

3)

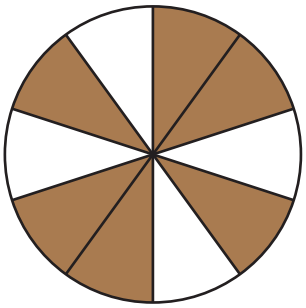

= ☐

4)

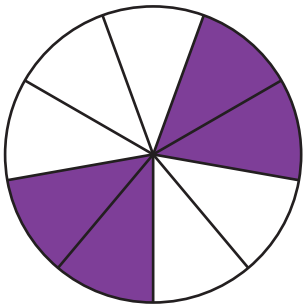

= ☐

Color the figures according to the fractions given.

1)

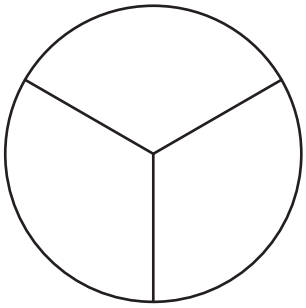

$\frac{1}{3}$ =

2)

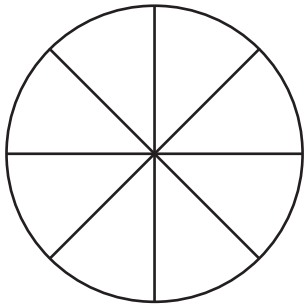

$\frac{2}{8}$ =

3)

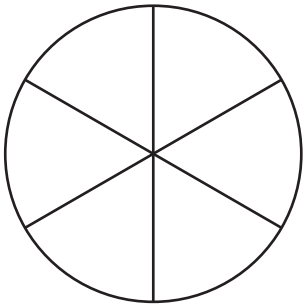

$\frac{4}{6}$ =

4)

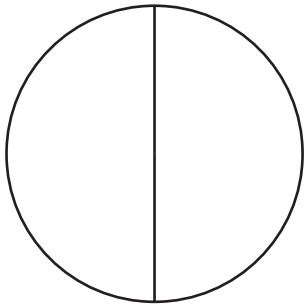

$\frac{1}{2}$ =

FRACTIONS

Name _____

Score _____

Answer key

What is the fraction of the shaded part?

1) 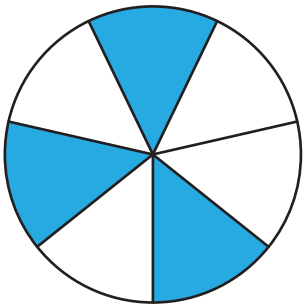 = $\frac{3}{7}$

2) 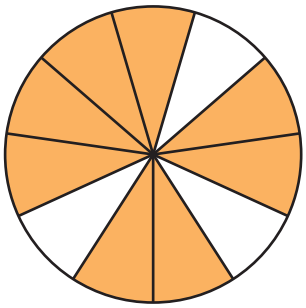 = $\frac{8}{11}$

3) 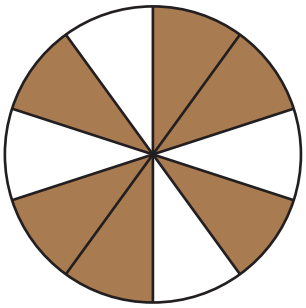 = $\frac{6}{10}$

4) 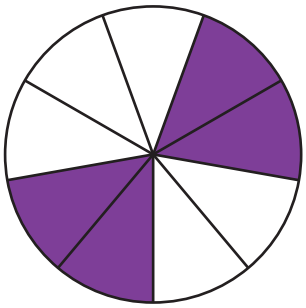 = $\frac{4}{9}$

Color the figures according to the fractions given.

1) $\frac{1}{3}$ = 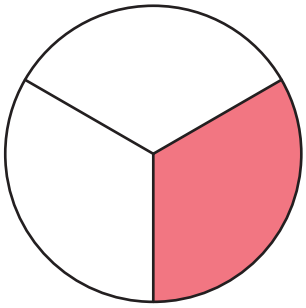

2) $\frac{2}{8}$ = 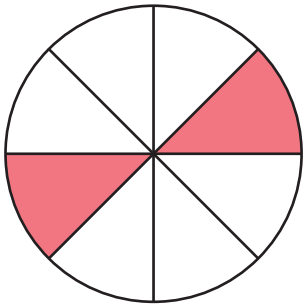

3) $\frac{4}{6}$ = 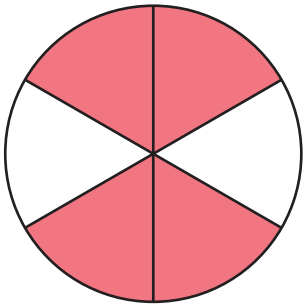

4) $\frac{1}{2}$ = 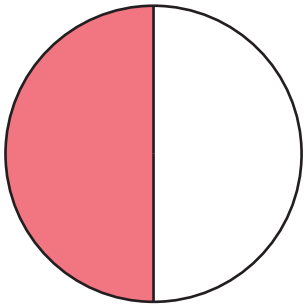