FRACTIONS

Name _____

Score _____

What is the fraction of the shaded part?

1)

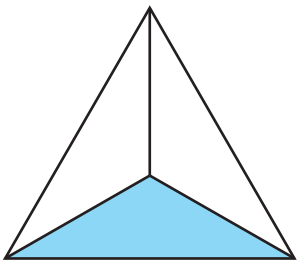

= ☐

2)

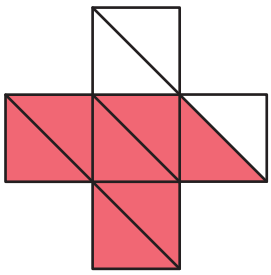

= ☐

3)

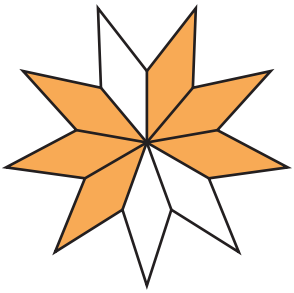

= ☐

4)

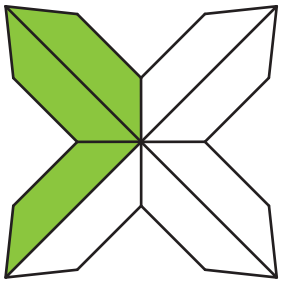

= ☐

5)

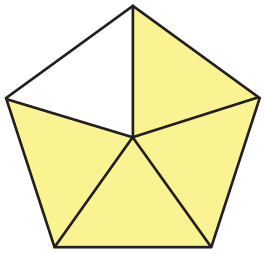

= ☐

6)

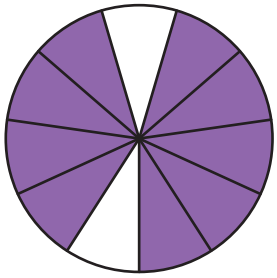

= ☐

7)

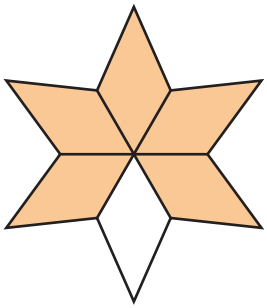

= ☐

8)

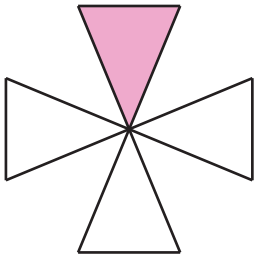

= ☐

FRACTIONS

Name _____

Score _____

Answer key

What is the fraction of the shaded part?

1)

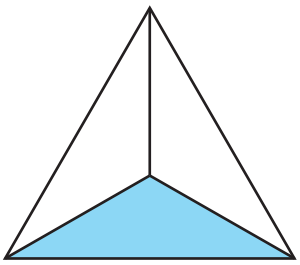

= $\frac{1}{3}$

2)

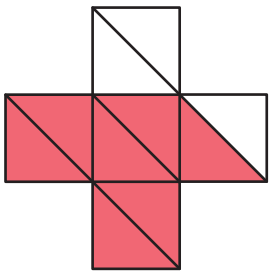

= $\frac{7}{10}$

3)

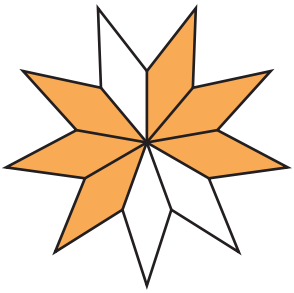

= $\frac{6}{9}$

4)

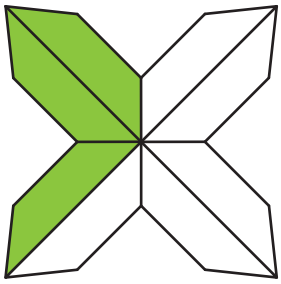

= $\frac{3}{8}$

5)

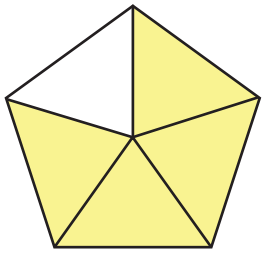

= $\frac{4}{5}$

6)

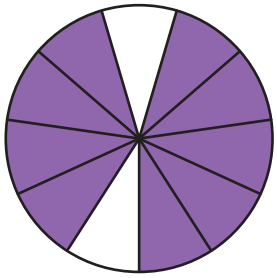

= $\frac{9}{11}$

7)

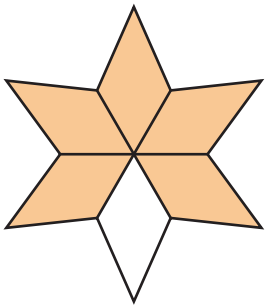

= $\frac{5}{6}$

8)

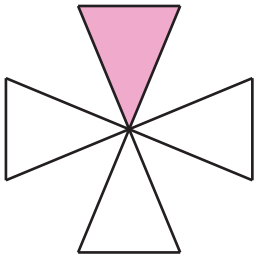

= $\frac{1}{4}$