FRACTIONS - CHARTS

Name _____

Score _____

Representing fractions for the uncolored part/parts.

Picture	Fraction	Picture	Fraction
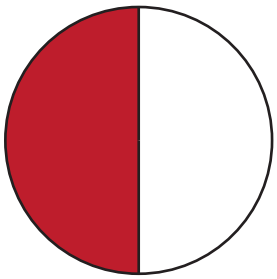	$\frac{1}{2}$	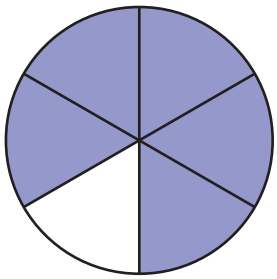	$\frac{1}{6}$
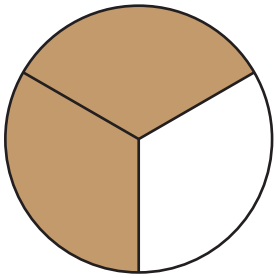	$\frac{1}{3}$	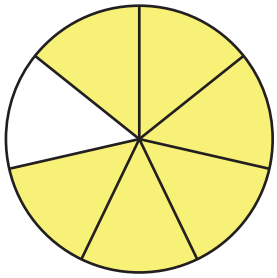	$\frac{1}{7}$
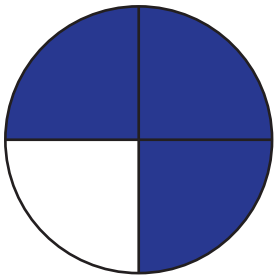	$\frac{1}{4}$	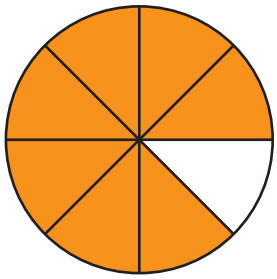	$\frac{1}{8}$
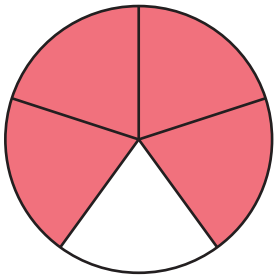	$\frac{1}{5}$	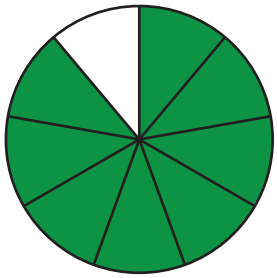	$\frac{1}{9}$