Reading Time: Quarter

Name _____

Score _____

Write the time in two ways. (In words and digital representation)

1)

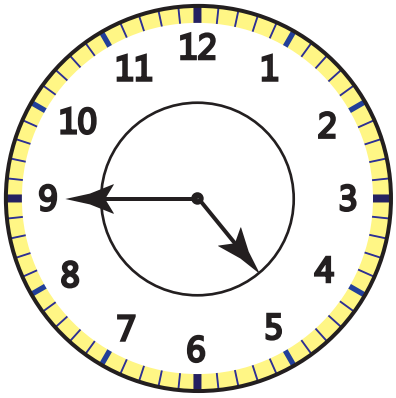

_____ _____

2)

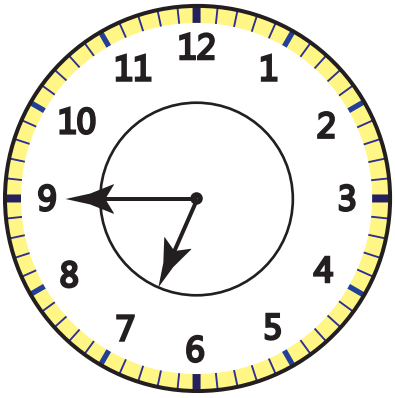

_____ _____

3)

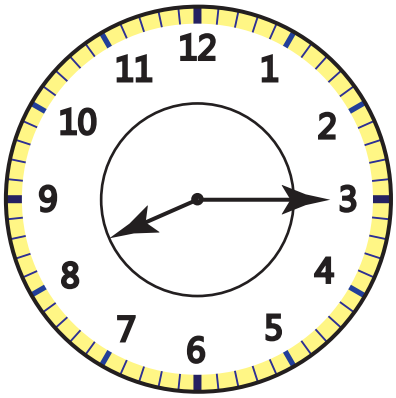

_____ _____

4)

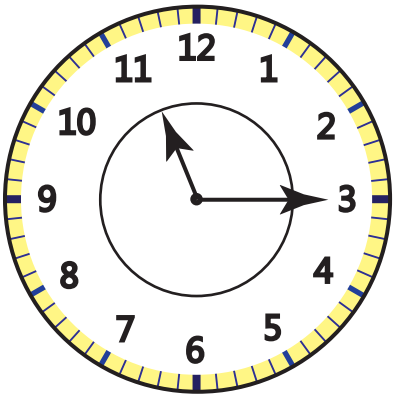

_____ _____

5)

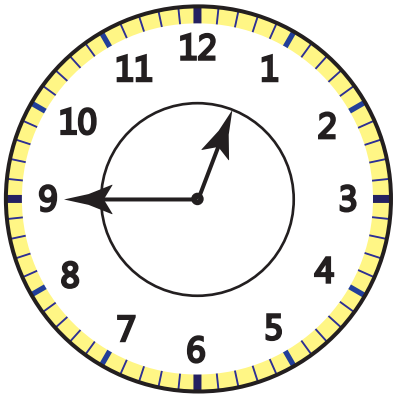

_____ _____

6)

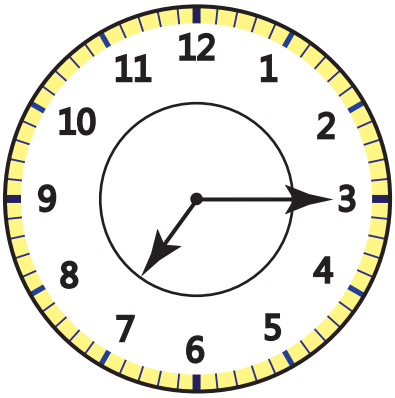

_____ _____

Reading Time: Quarter

Name _____

Score _____

Answer key

Write the time in two ways. (In words and digital representation)

1)

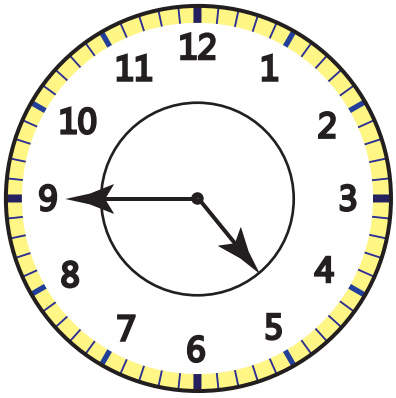

Quarter to five _____ 4:45 _____

2)

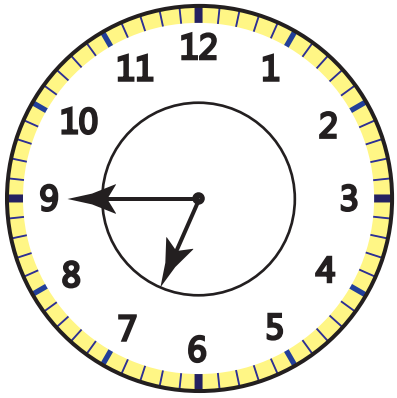

Quarter to seven _____ 6:45 _____

3)

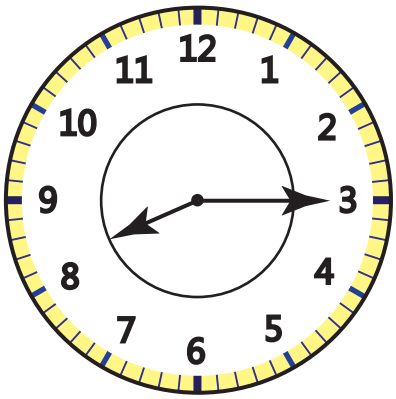

Quarter past eight _____ 8:15 _____

4)

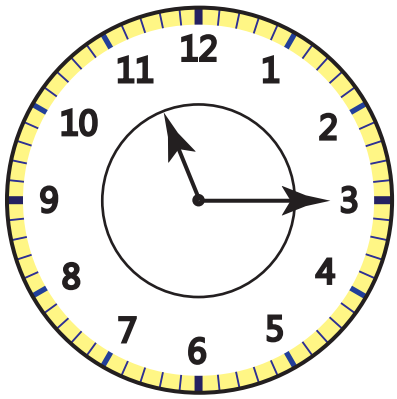

Quarter past eleven _____ 11:15 _____

5)

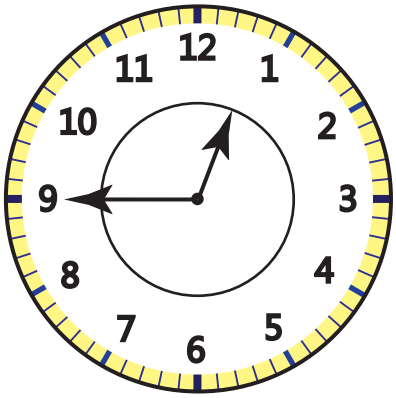

Quarter to one _____ 12:45 _____

6)

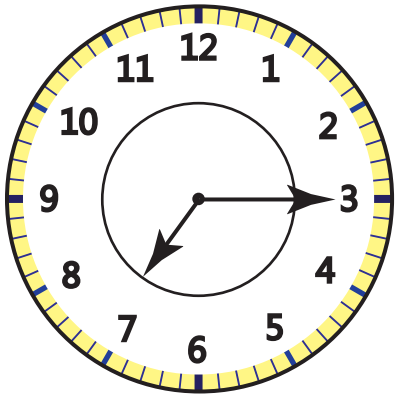

Quarter past seven _____ 7:15 _____