# Reading Time: Half Hour

Name _____

Score _____

Write the time in two ways. (In words and digital representation)

1)

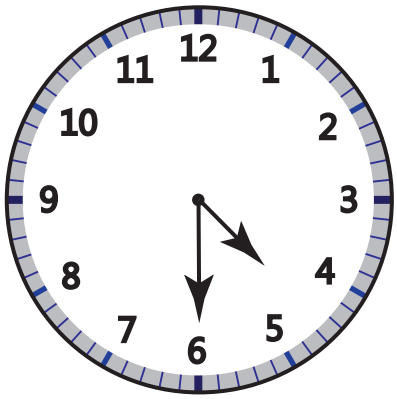

_____ _____

2)

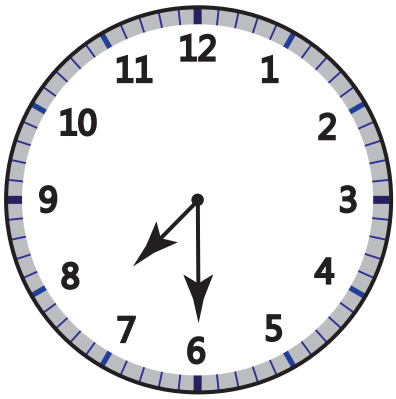

_____ _____

3)

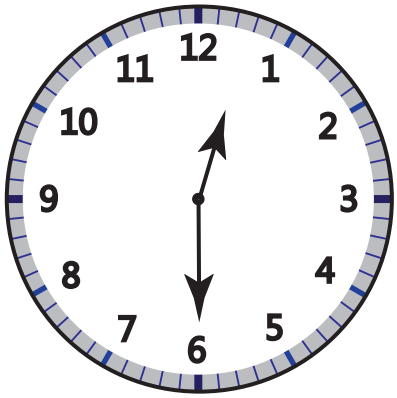

_____ _____

4)

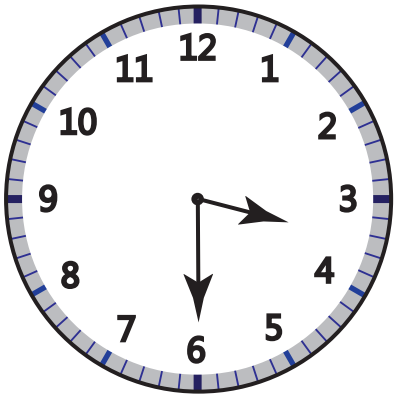

_____ _____

5)

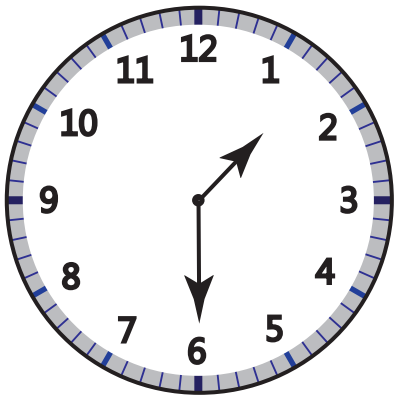

_____ _____

6)

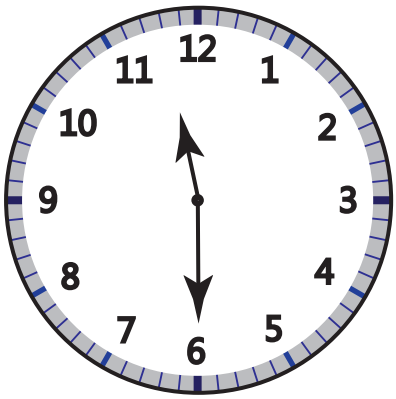

_____ _____

# Reading Time: Half Hour

Name _____

Score _____

Answer key

Write the time in two ways. (In words and digital representation)

1)

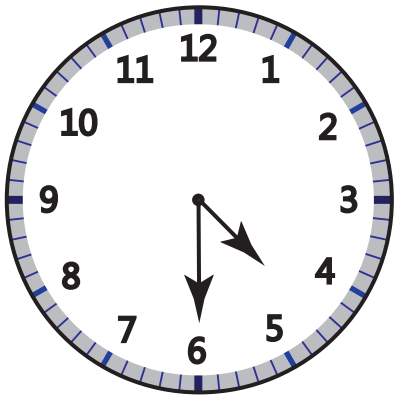

Half past four _____ 4:30 _____

2)

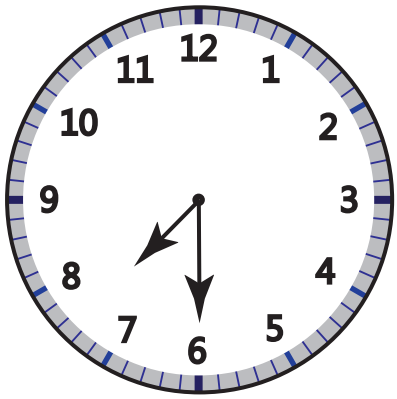

Half past seven _____ 7:30 _____

3)

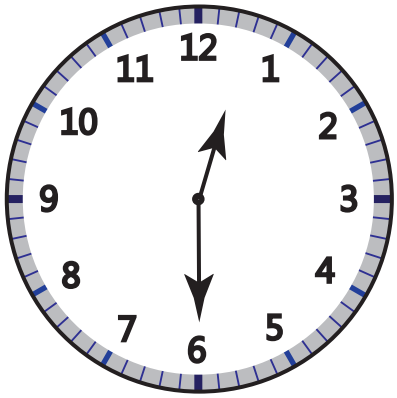

Half past twelve _____ 12:30 _____

4)

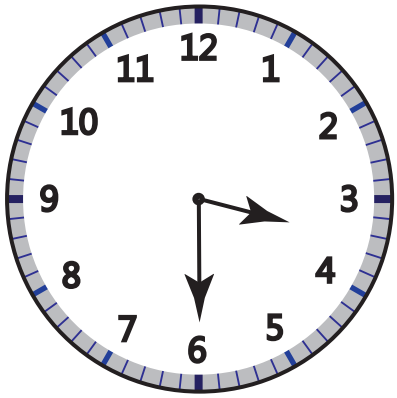

Half past three _____ 3:30 _____

5)

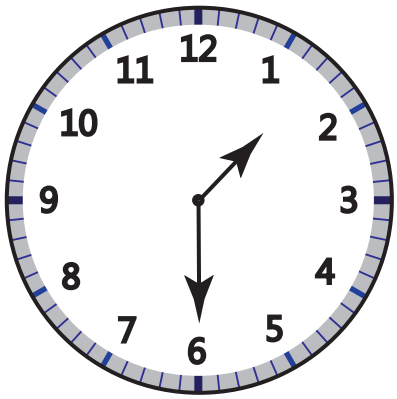

Half past one _____ 1:30 _____

6)

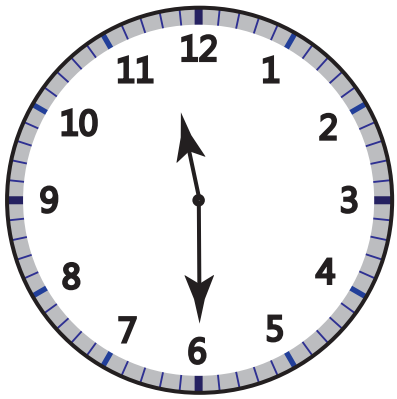

Half past eleven _____ 11:30 _____