Prime and Composite Numbers

Name _____

Score _____

PC:14

Apples shown below are numbered. If the number is prime, color the apple red and green for composite.

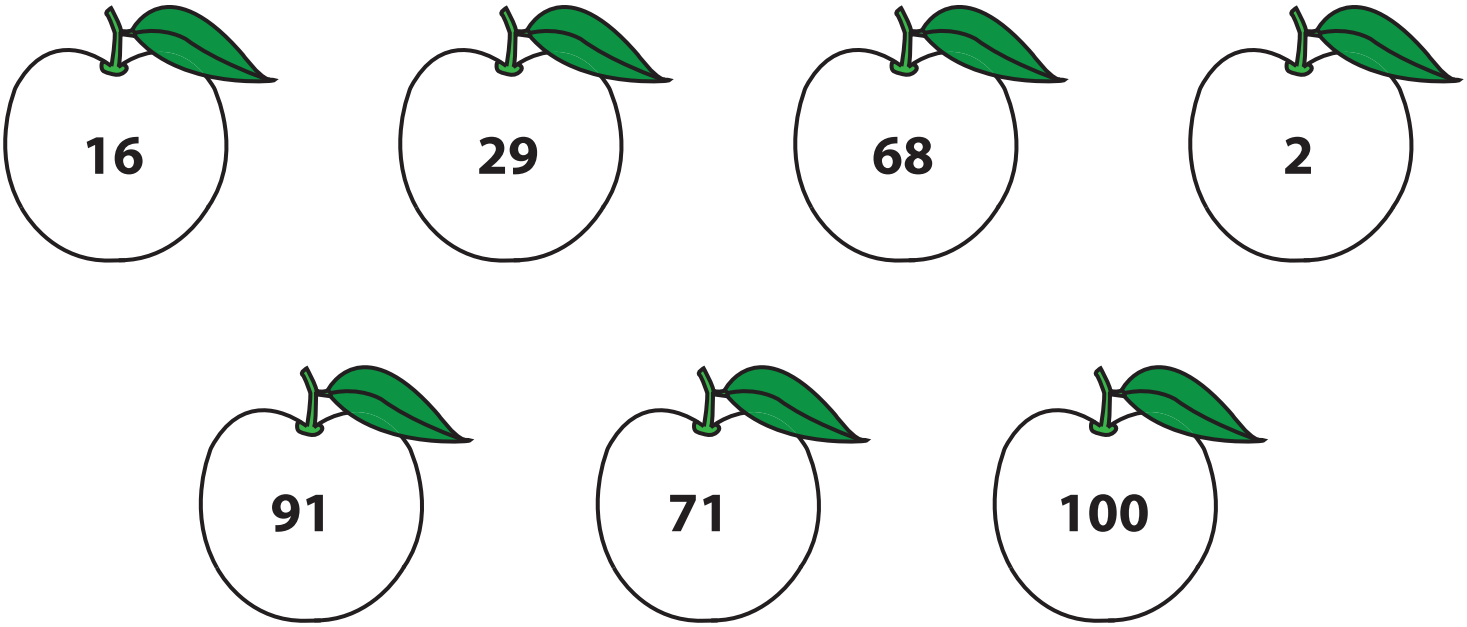

If the count is a prime number mention P, and if it is composite mention C.

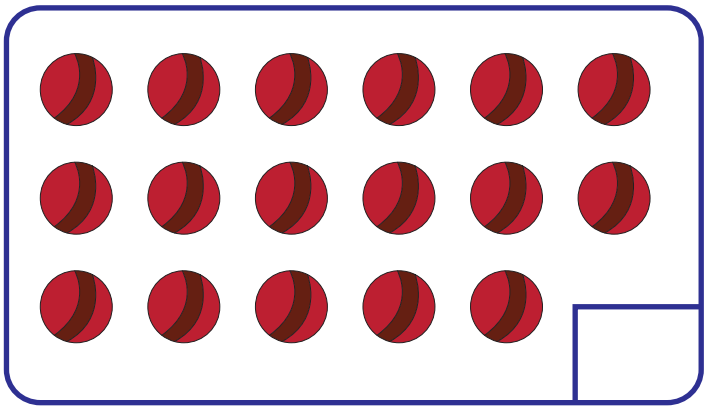

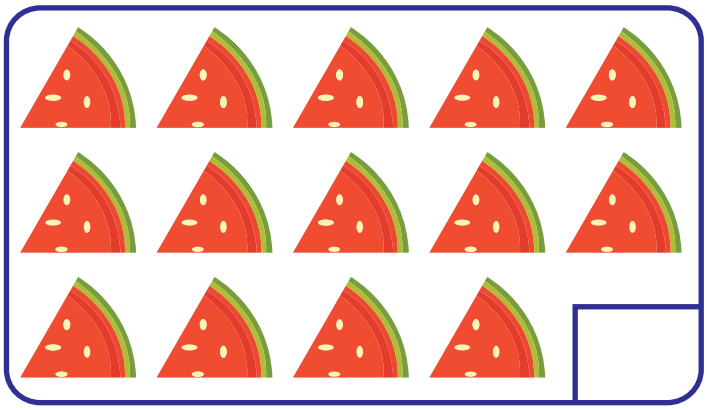

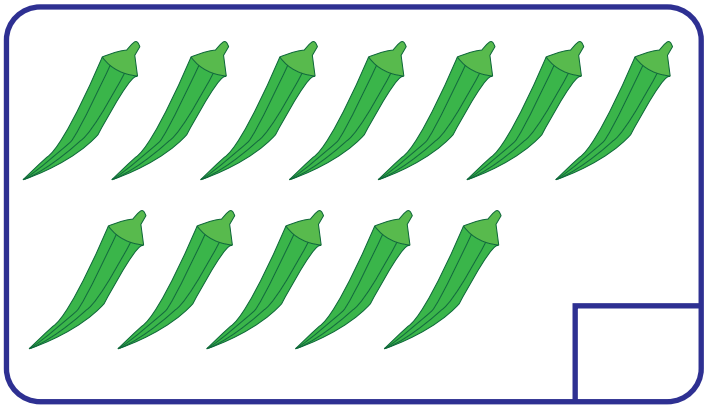

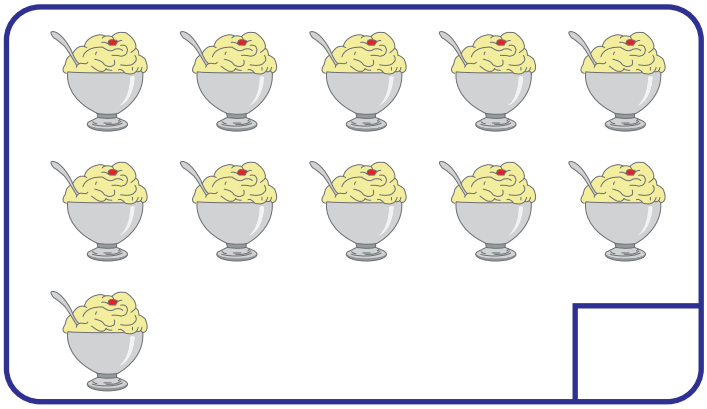

Prime and Composite Numbers

Name _____

Score _____

Answer key

PC:14

Apples shown below are numbered. If the number is prime, color the apple red and green for composite.

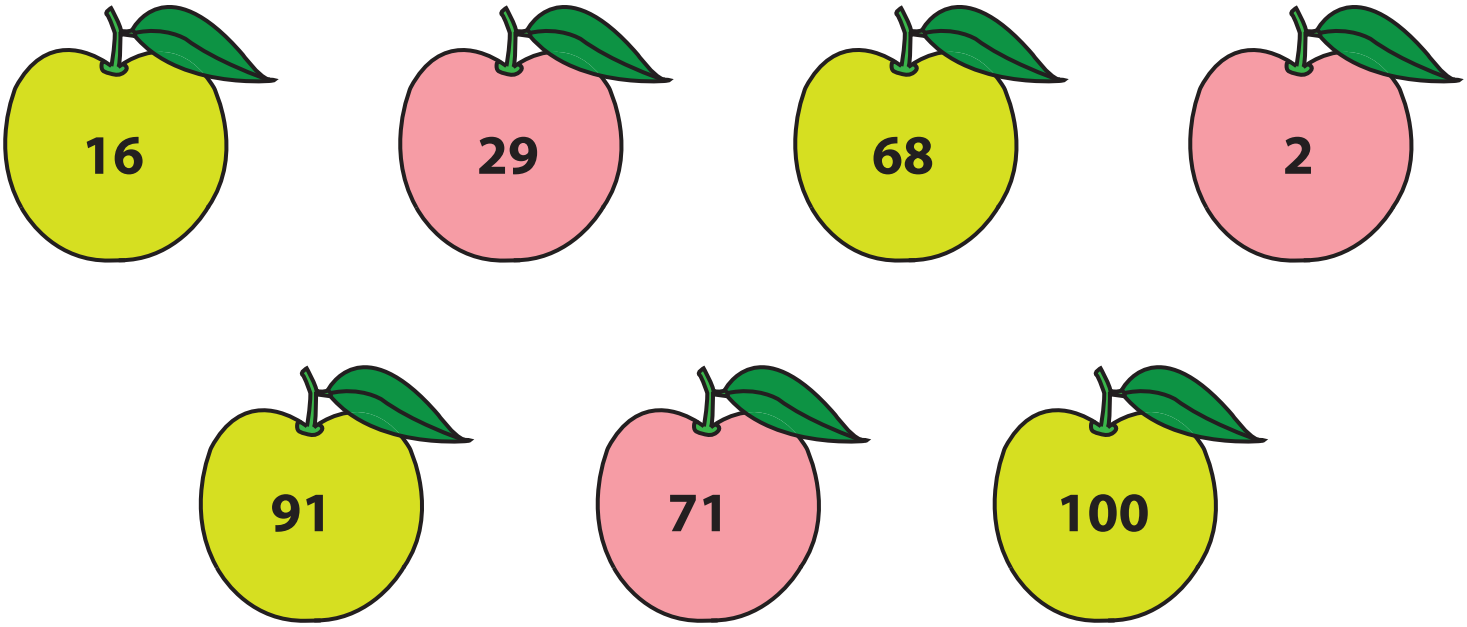

If the count is a prime number mention P, and if it is composite mention C.

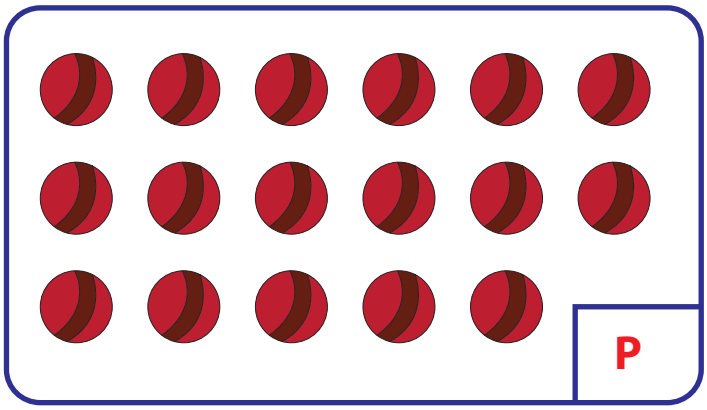

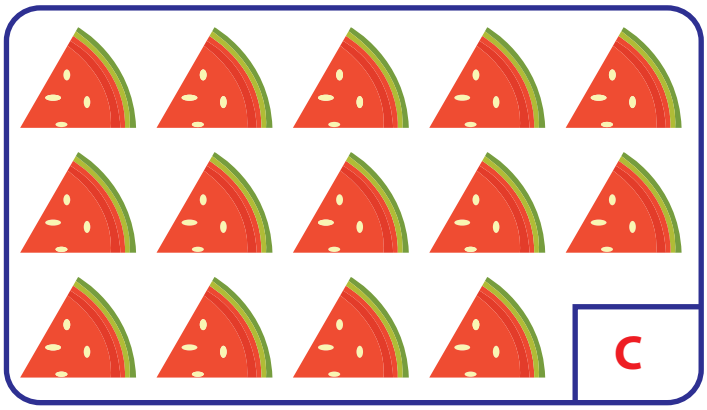

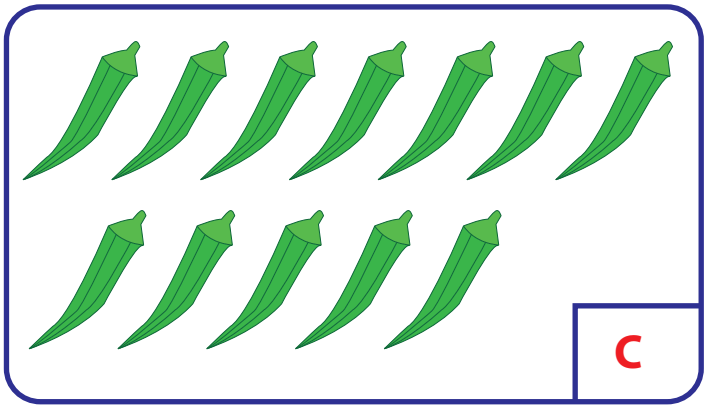

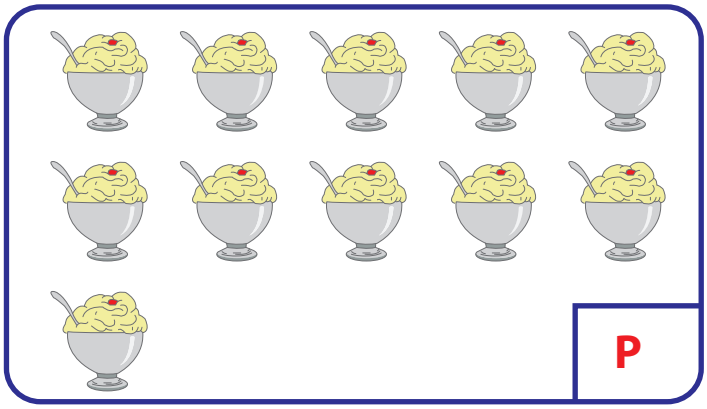