Counting Pennies

Name _____

Score _____

1)

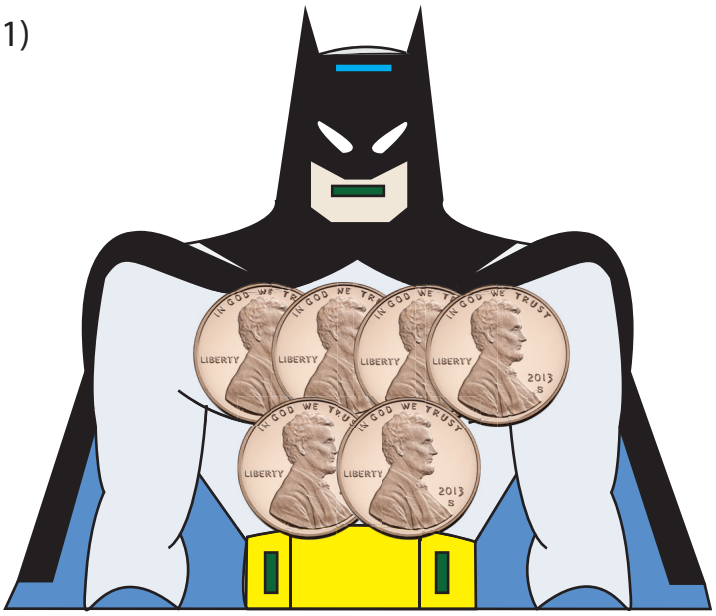

2)

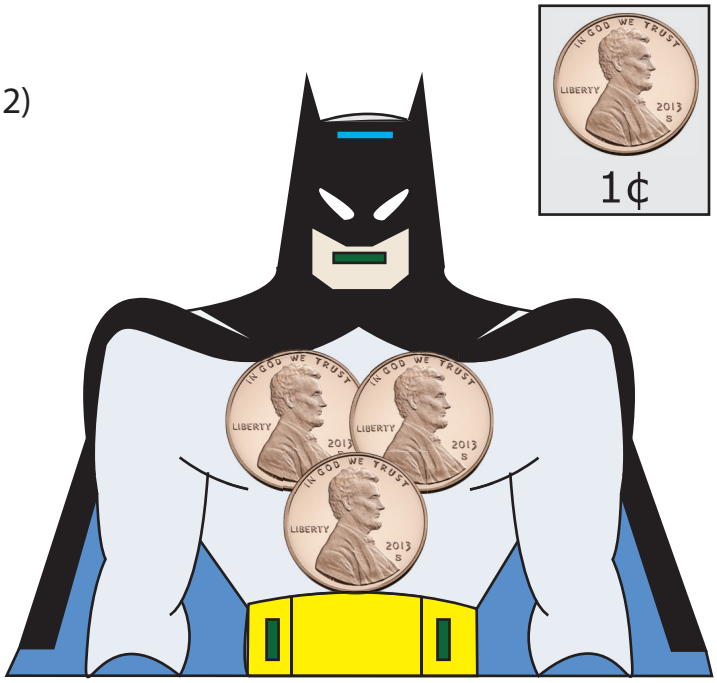

3)

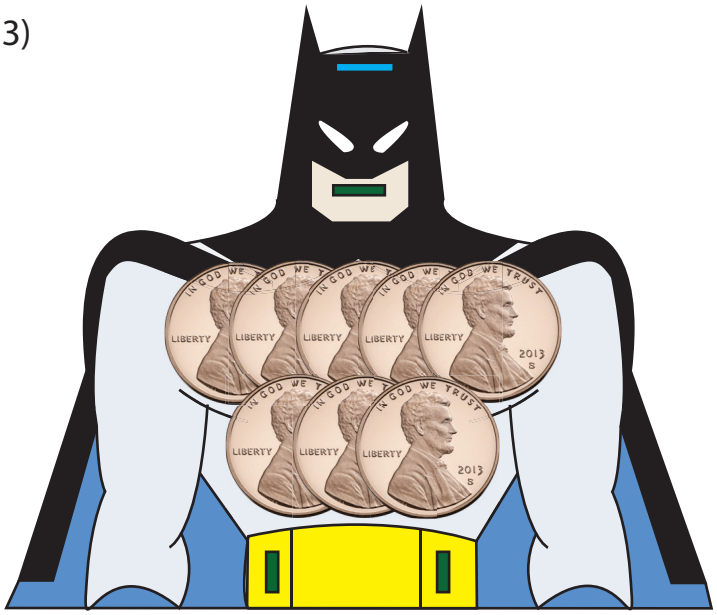

4)

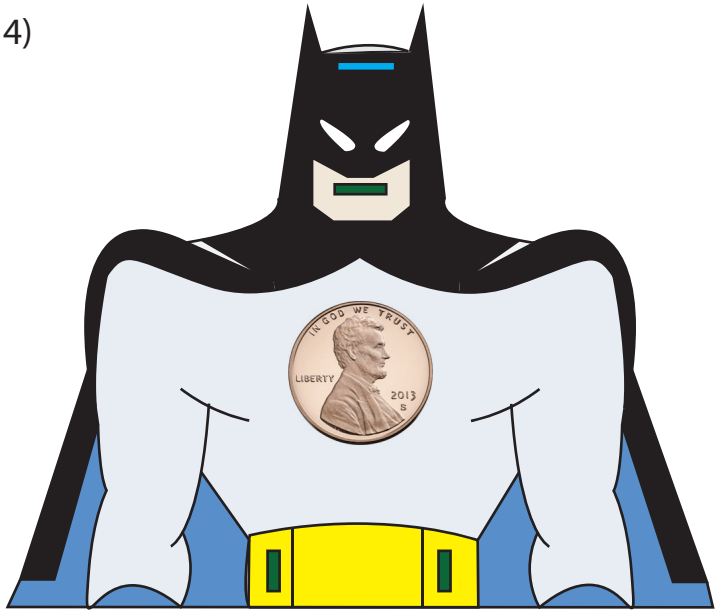

Counting Pennies

Name _____

Score _____

Answer key

1)

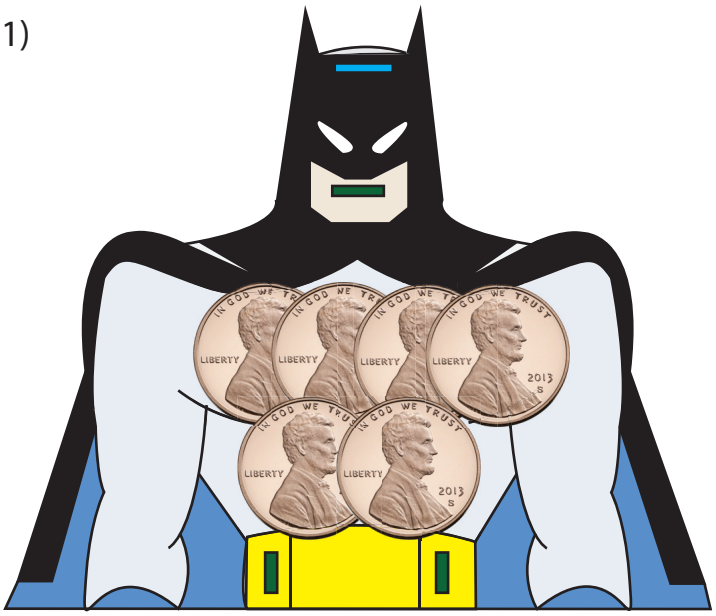

6¢

2)

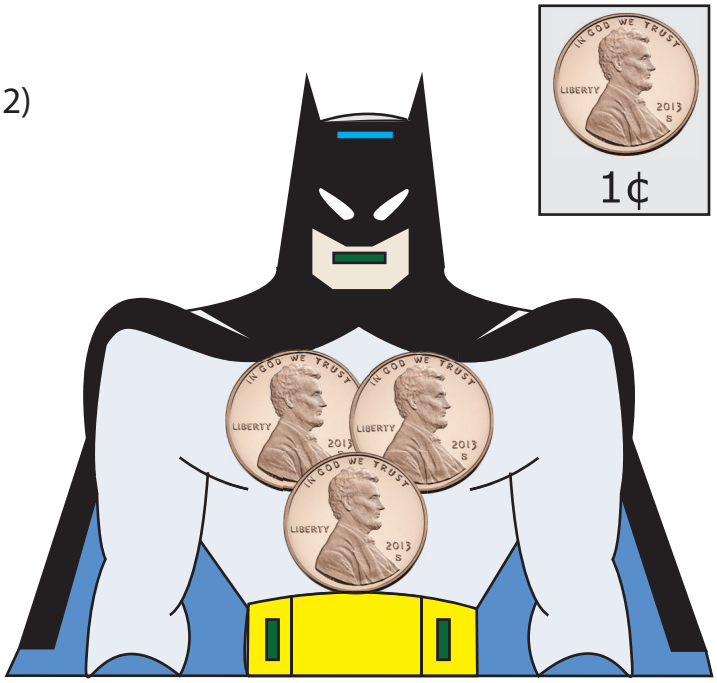

3¢

3)

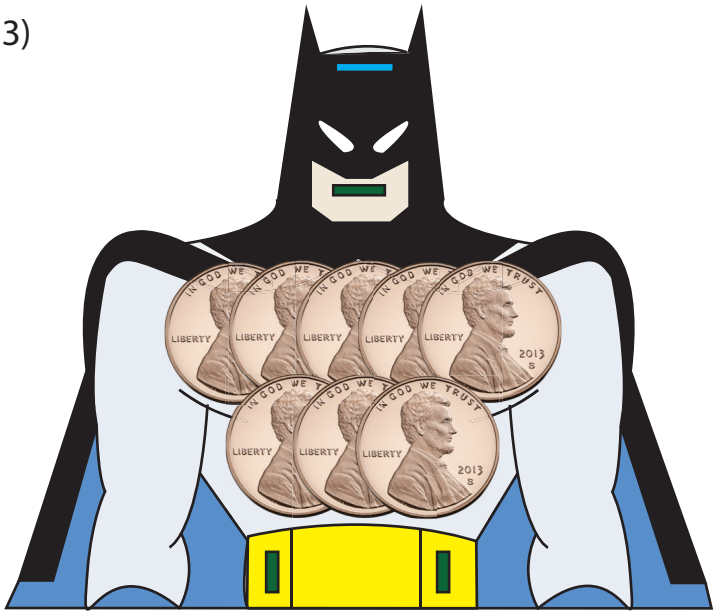

8¢

4)

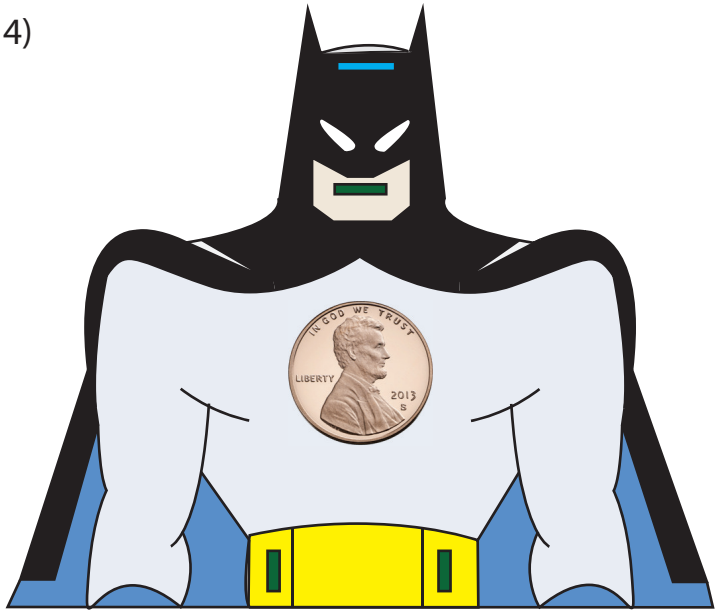

1¢