MEASURING LENGTH

Name _____

Score _____

Measure the length of the beads laid and write down their exact length.

1)

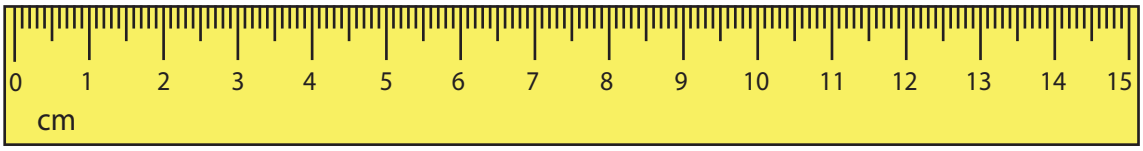

_____

2)

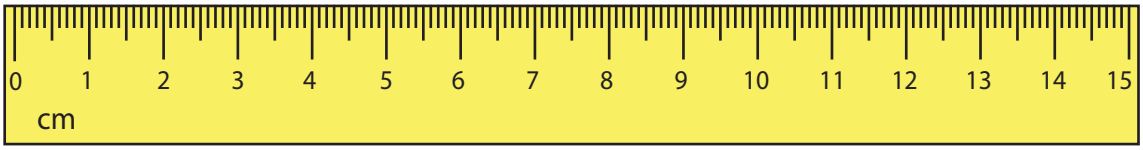

_____

3)

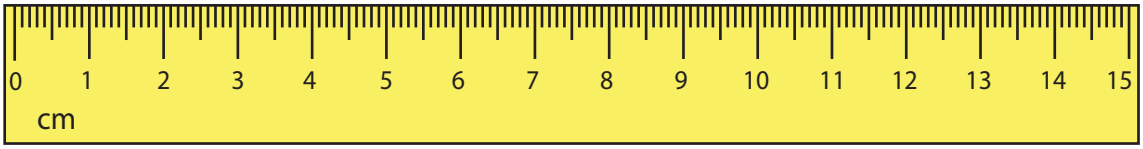

_____

4)

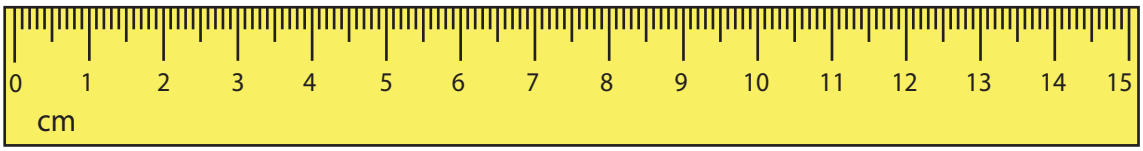

_____

MEASURING LENGTH

Name _____

Score _____

Answer key

Measure the length of the beads laid and write down their exact length.

1)

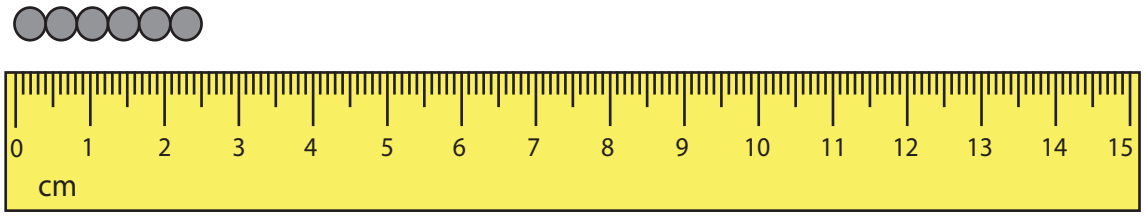

$2\frac{1}{2}$ or 2.5 cm

2)

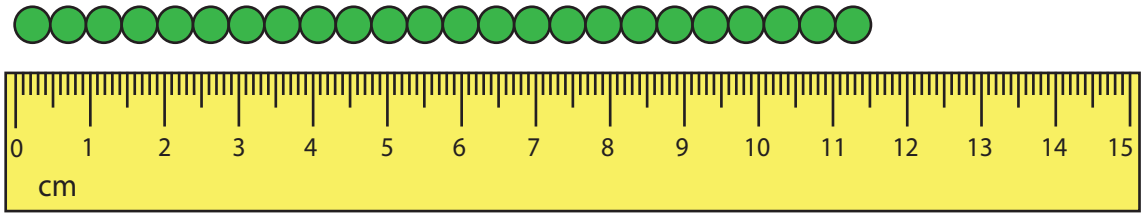

$11\frac{1}{2}$ or 11.5 cm

3)

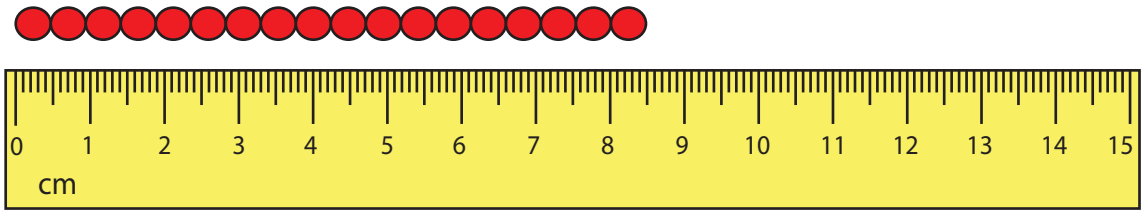

$8\frac{1}{2}$ or 8.5 cm

4)

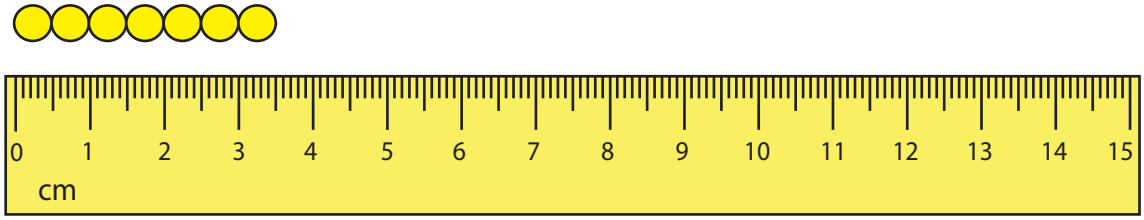

$3\frac{1}{2}$ or 3.5 cm