




MEASURING LENGTH

Name _____


Score _____

Measure the length of the beads laid and write down their exact length.


1)




2)



3)



4)





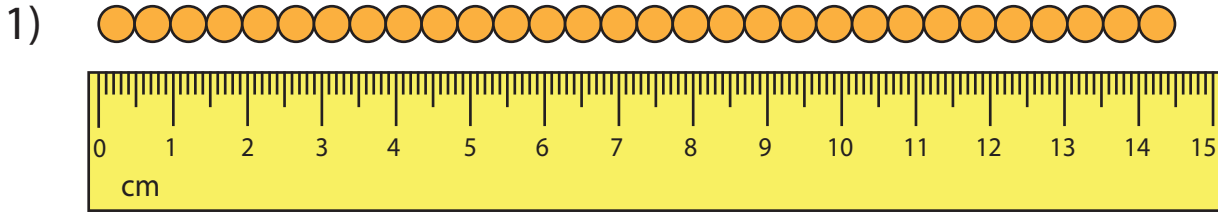
Name _____

Score _____


MEASURING LENGTH

Answer key

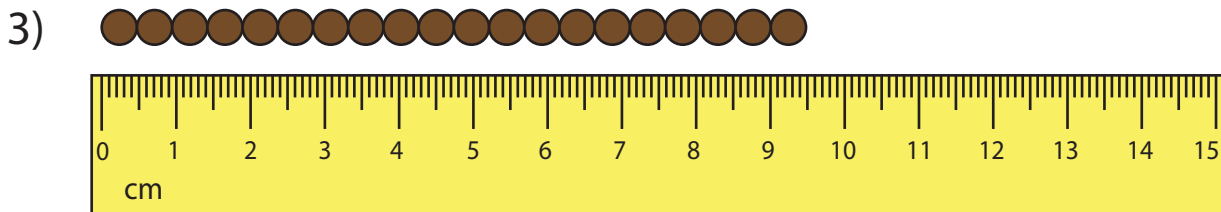
Measure the length of the beads laid and write down their exact length.



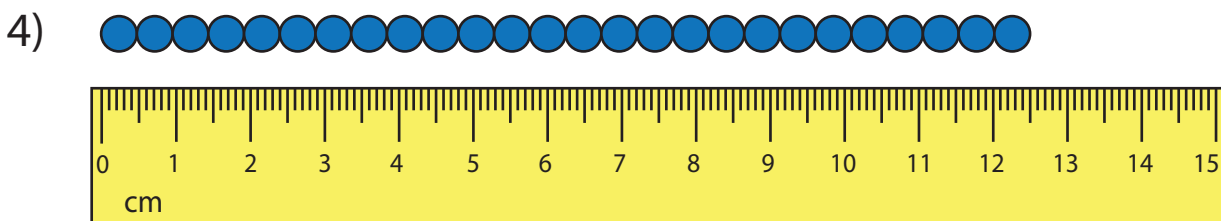
$14\frac{1}{2}$ or 14.5 cm



$5\frac{1}{2}$ or 5.5cm



$9\frac{1}{2}$ or 9.5cm



$12\frac{1}{2}$ or 12.5 cm
