More vs Less

Name _____

Score _____

Order them according to the number of objects in each tray.

1)

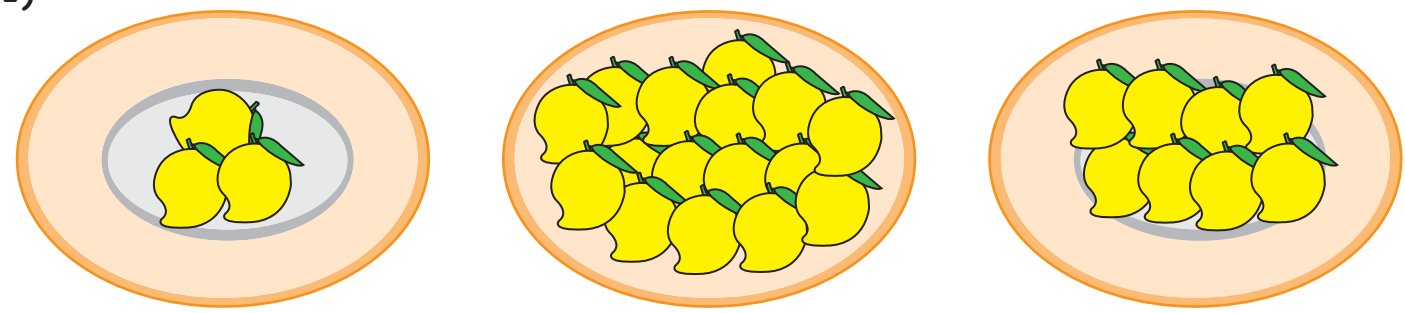

2)

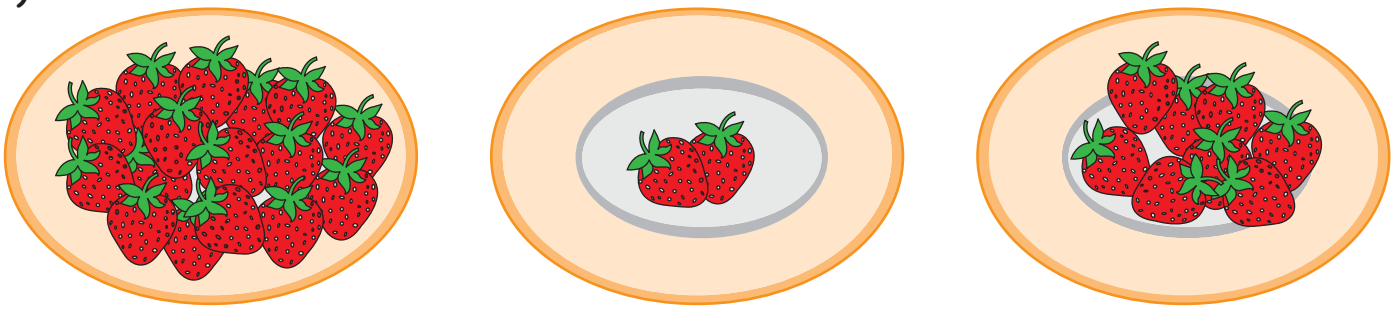

3)

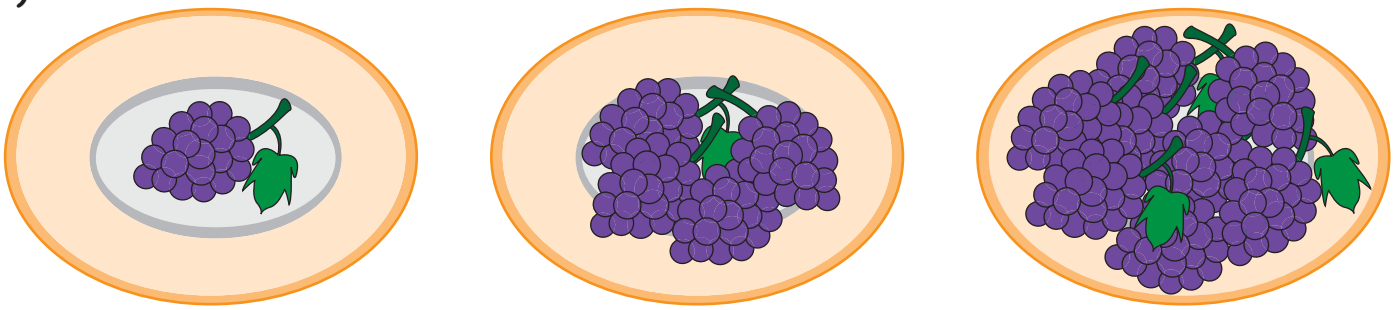

More vs Less

Answer key

Name _____

Score _____

Order them according to the number of objects in each tray.

1)

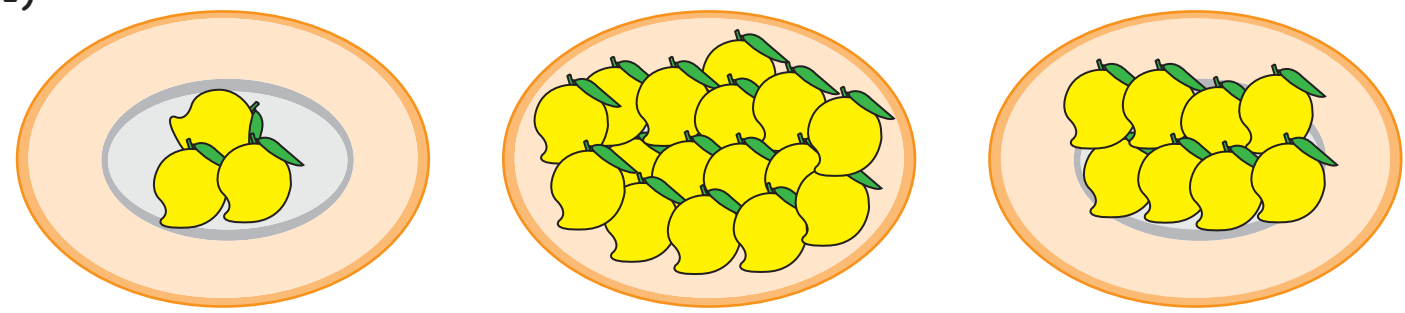

3 1 2

2)

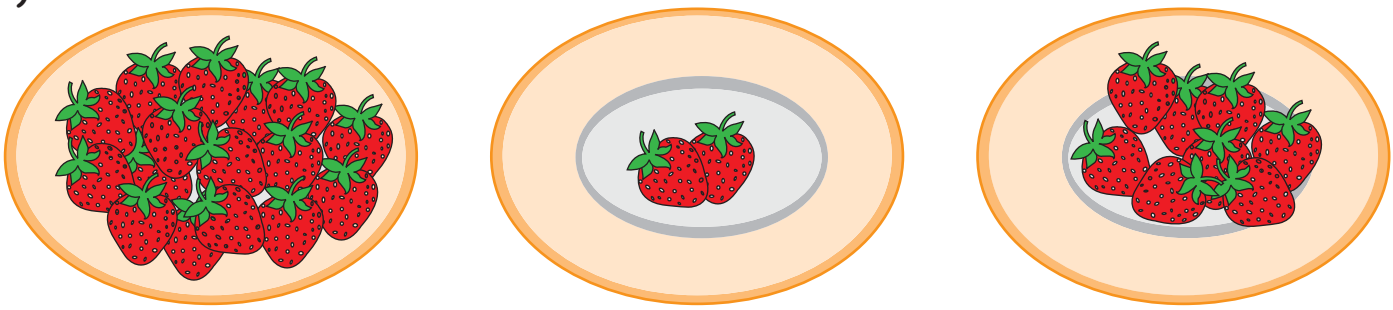

1 3 2

3)

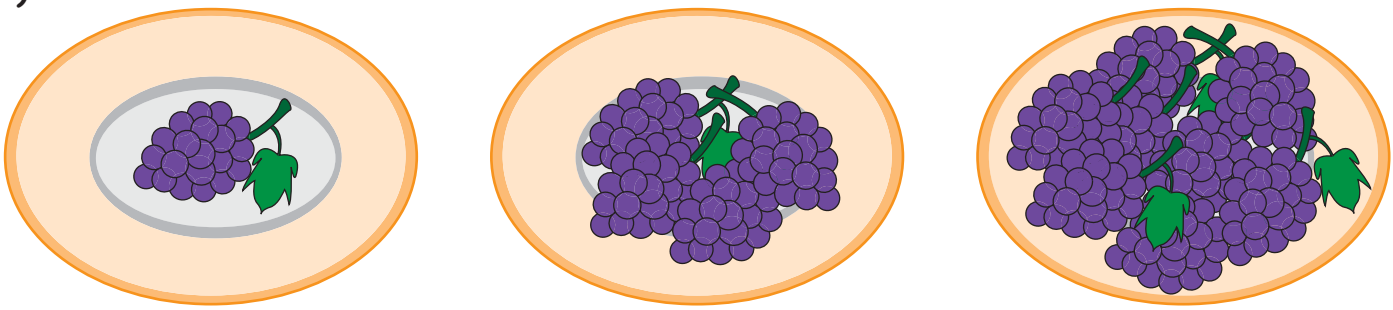

3 2 1