Heavy vs Light

Name _____

Score _____

Number the objects from heaviest to lightest.

1)

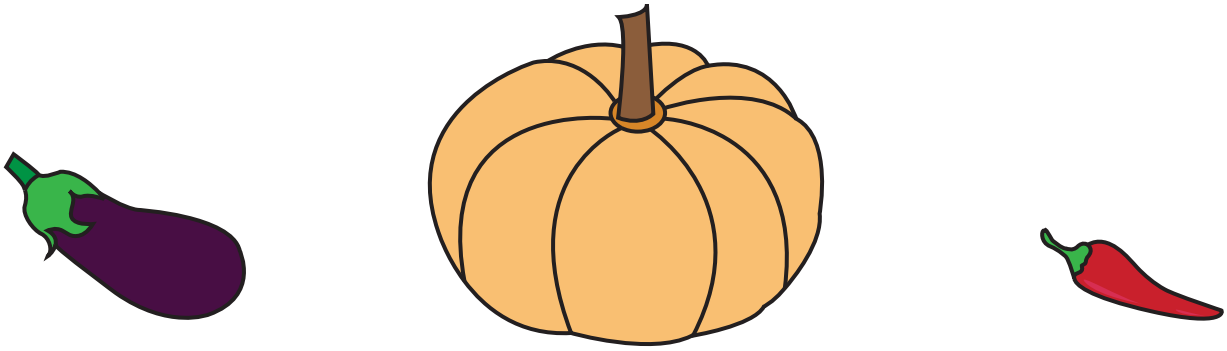

2)

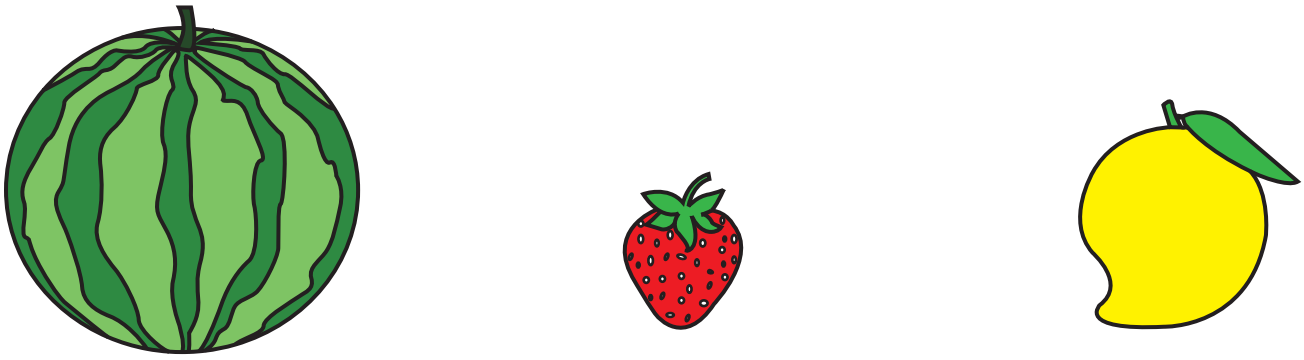

3)

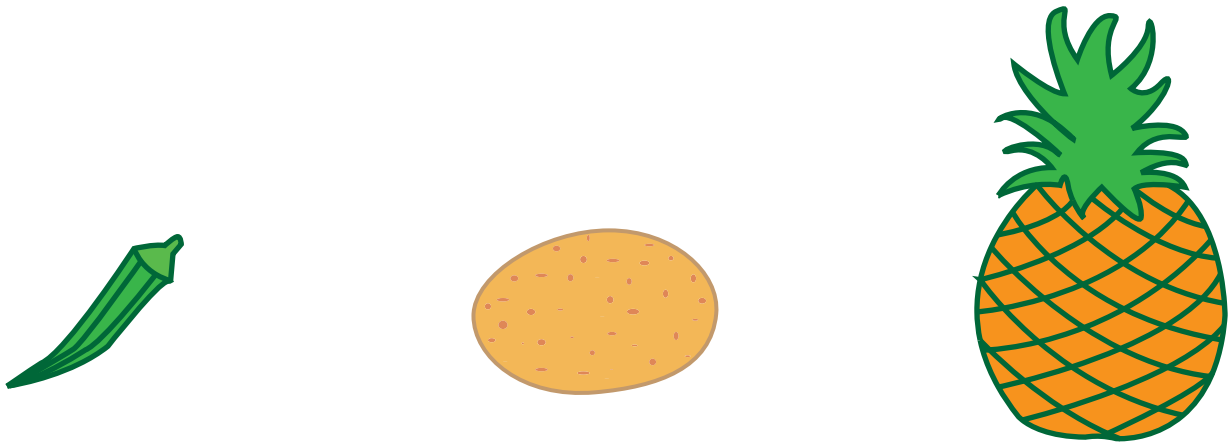

Heavy vs Light

Answer key

Name _____

Score _____

Number the objects from heaviest to lightest.

1)

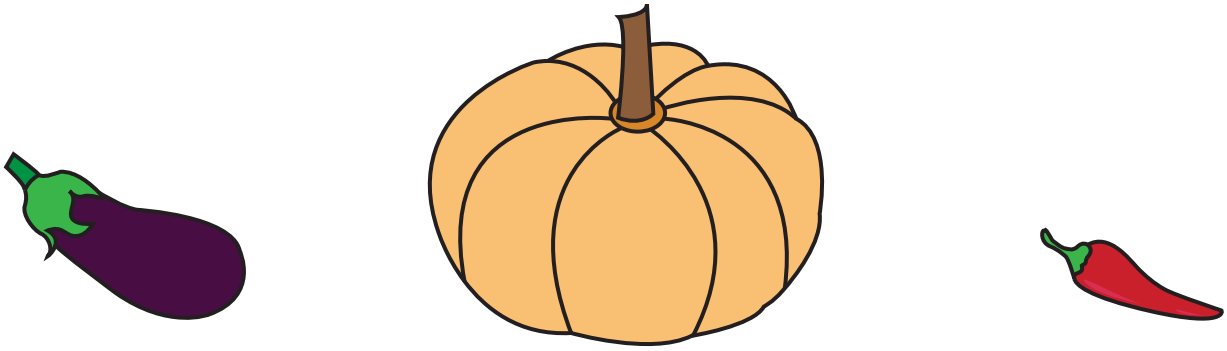

2 | 1 | 3

2)

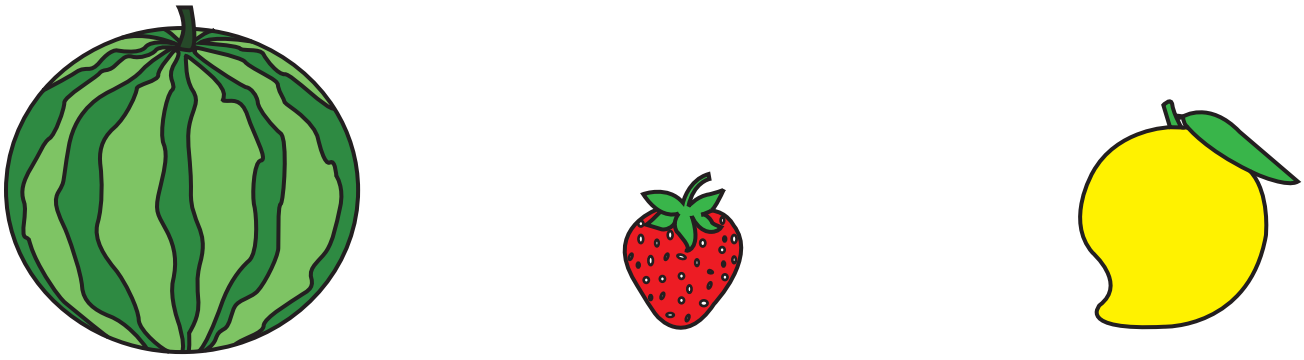

1 | 3 | 2

3)

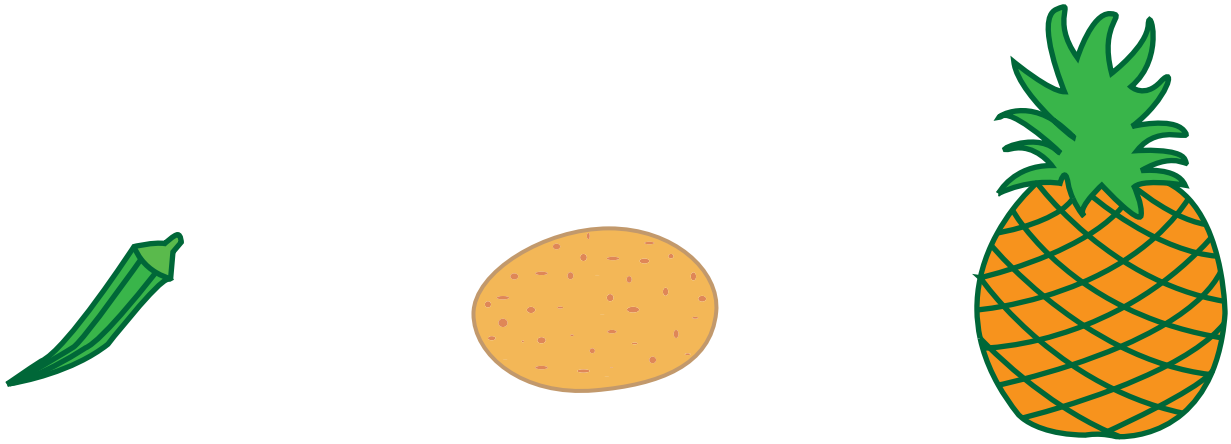

3 | 2 | 1