Heavy vs Light

Name _____

Score _____

A) Which is heavier? Circle it.

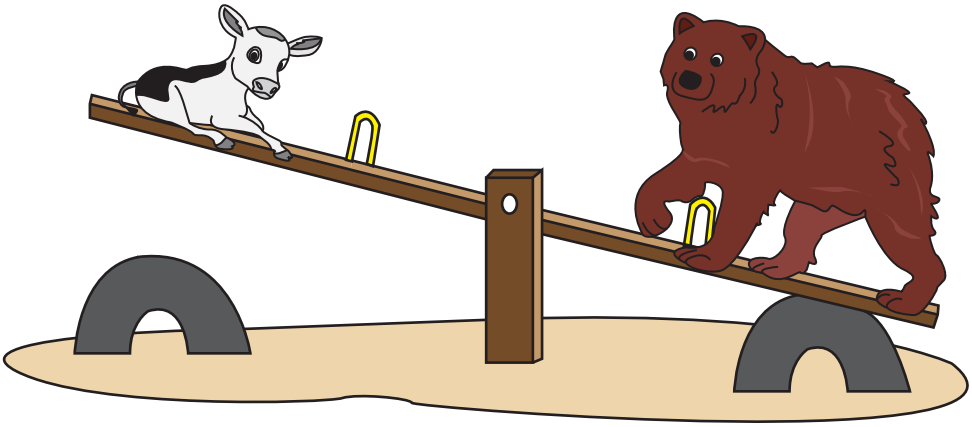

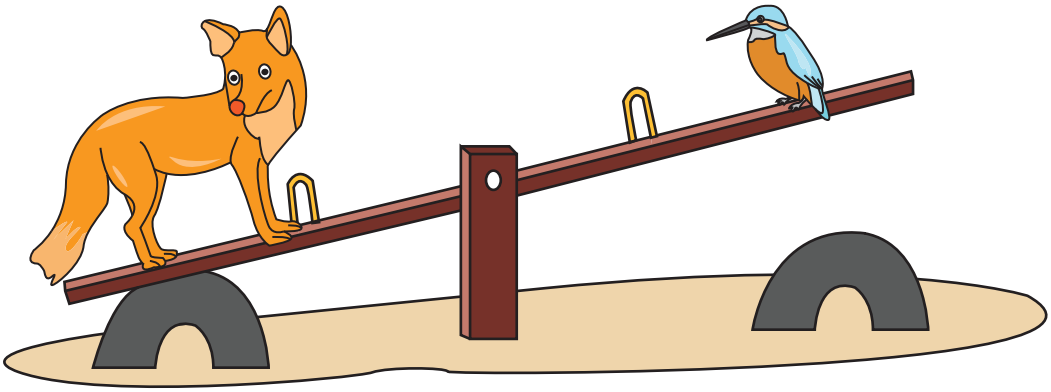

B) Which is lighter? Circle it.

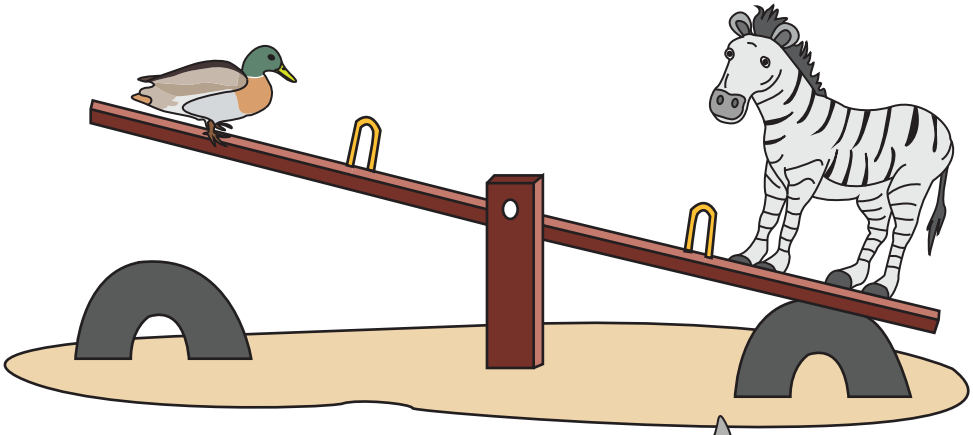

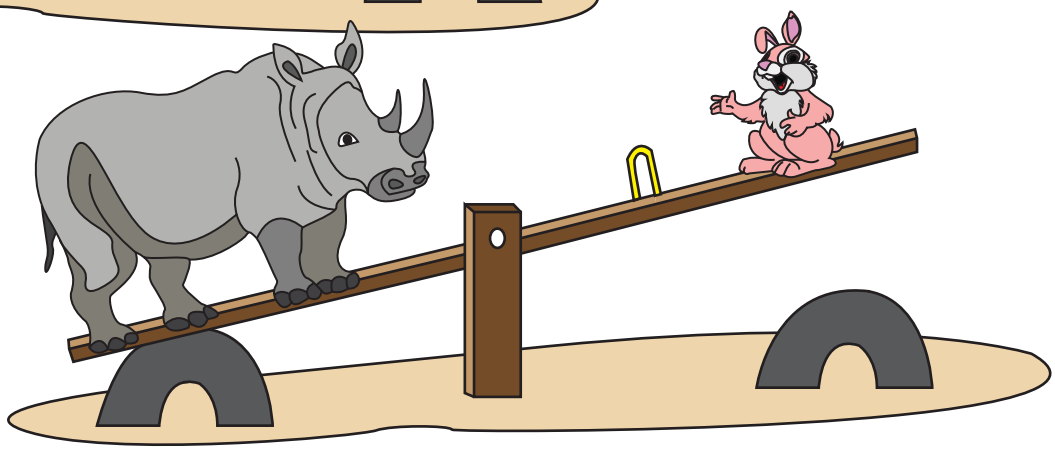

Heavy vs Light

Answer key

Name _____

Score _____

A) Which is heavier? Circle it.

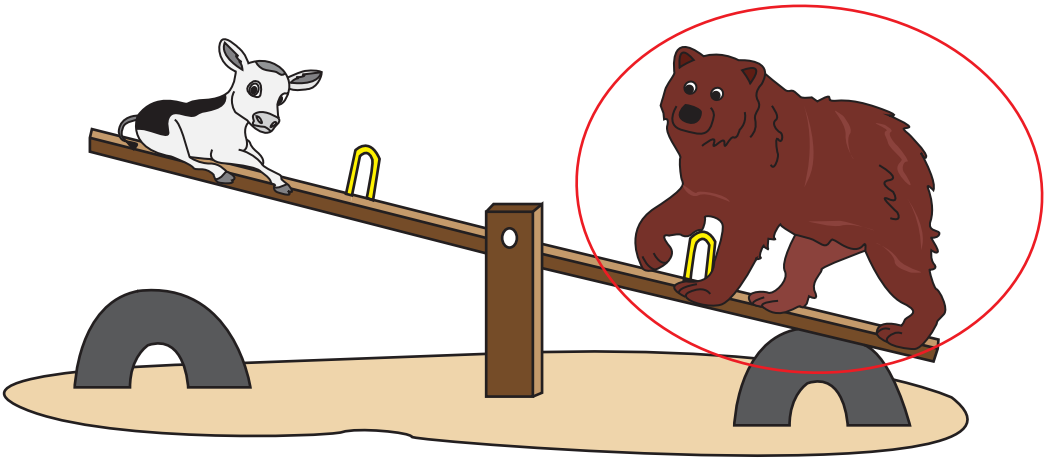

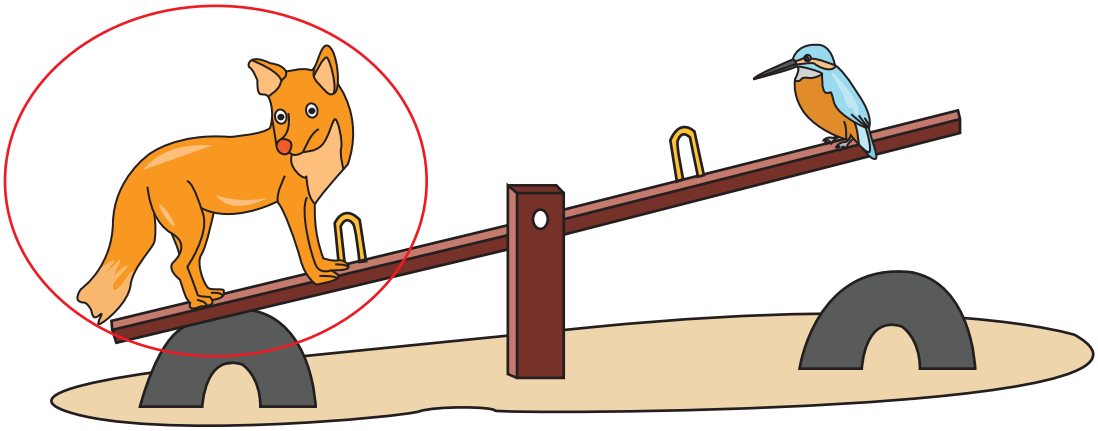

B) Which is lighter? Circle it.

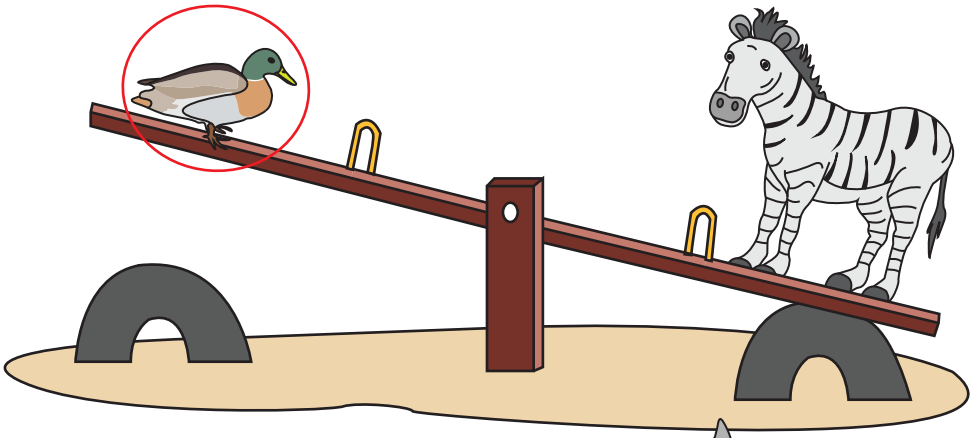

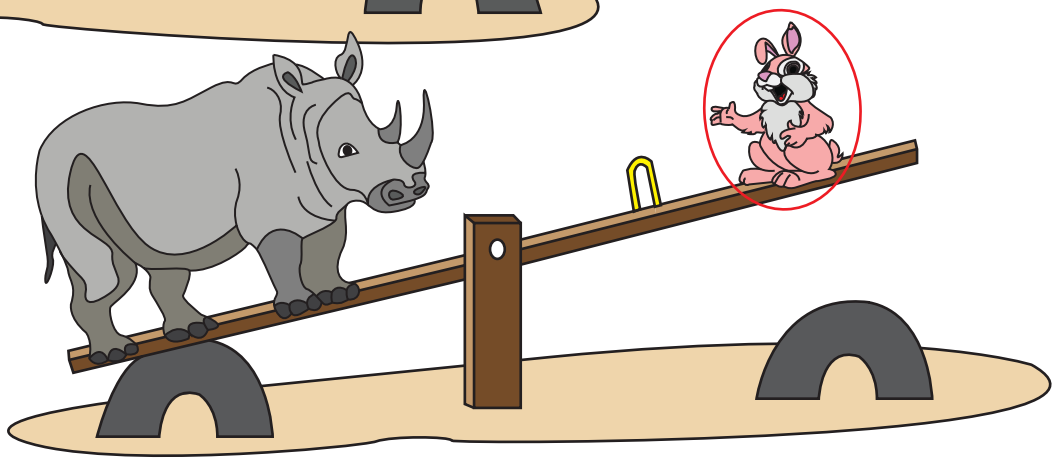