Long vs Short

Name _____

Score _____

Check mark the longest object and cross out the shortest one.

1)

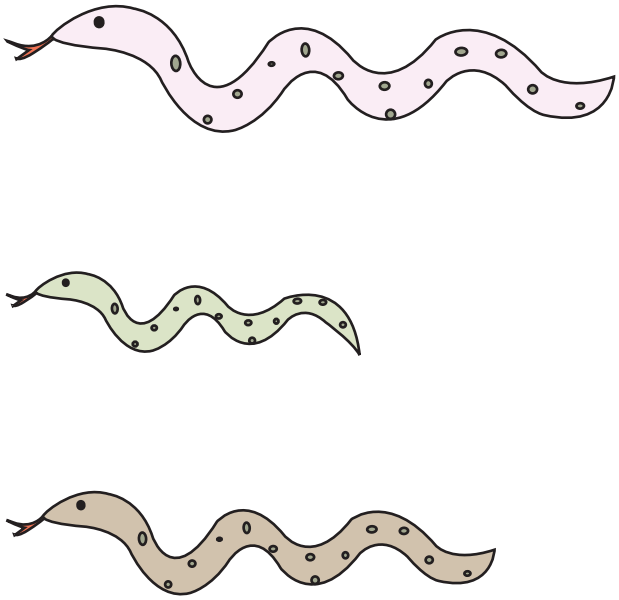

2)

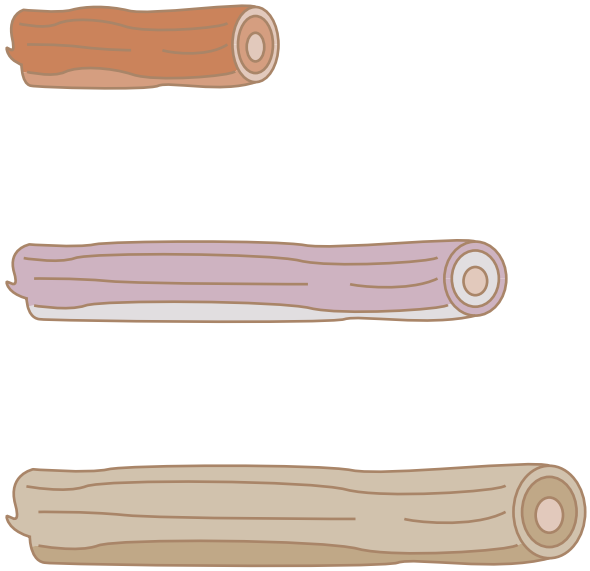

3)

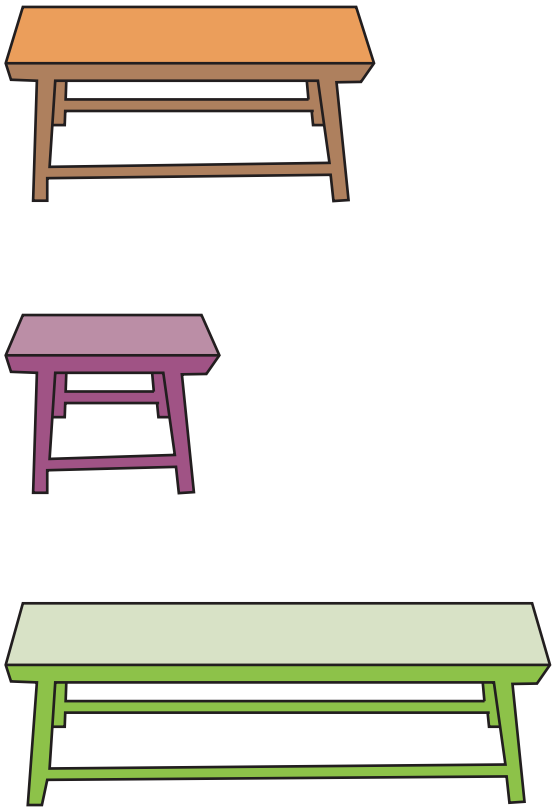

4)

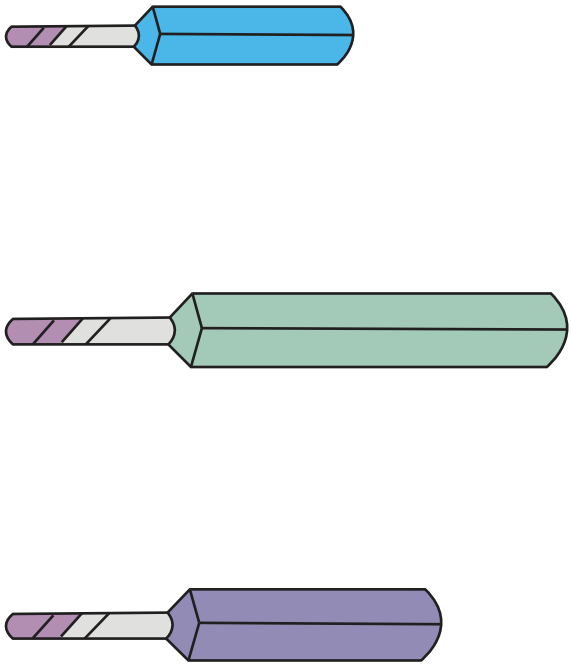

Long vs Short

Answer key

Name _____

Score _____

Check mark the longest object and cross out the shortest one.

1)

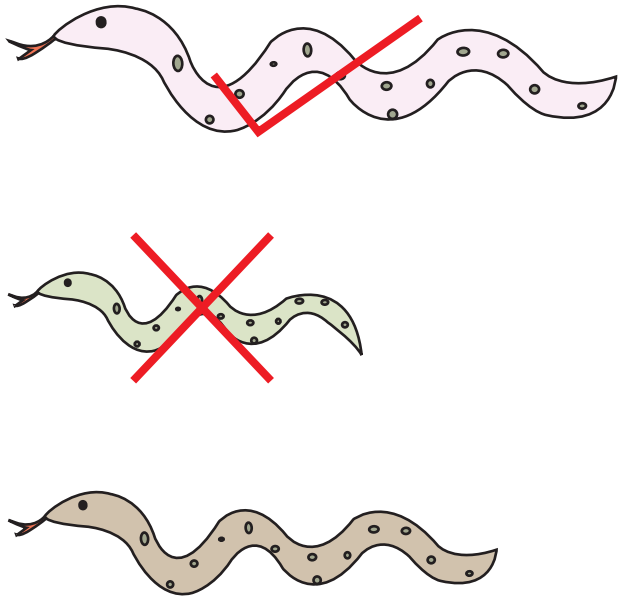

2)

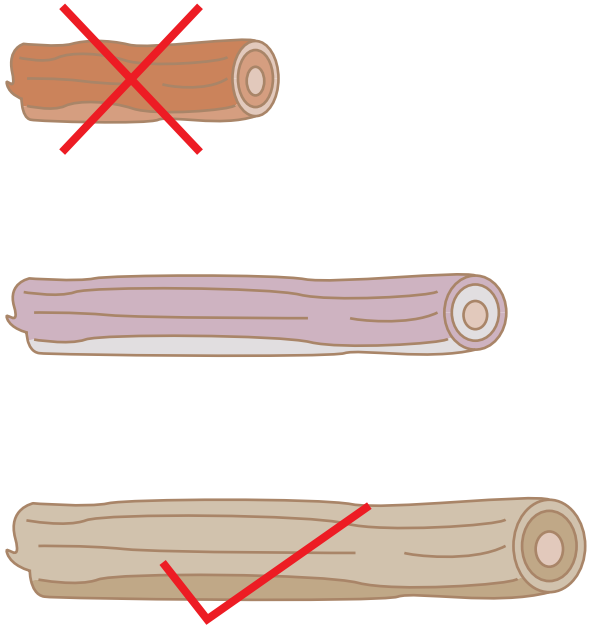

3)

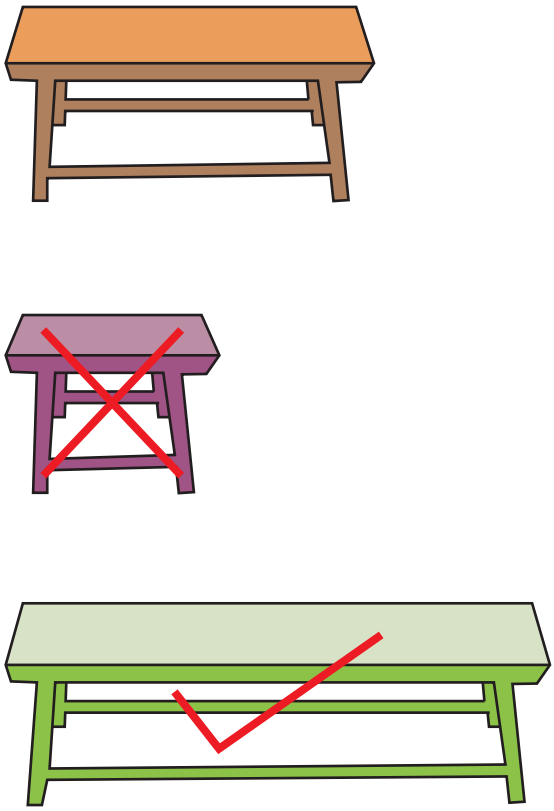

4)

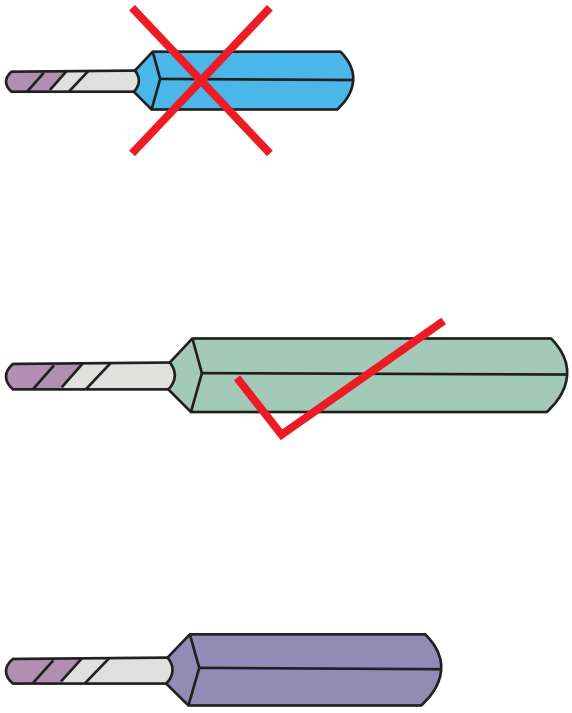