Tall vs Short

Name _____

Score _____

Check mark the tallest object and cross out the shortest one.

1)

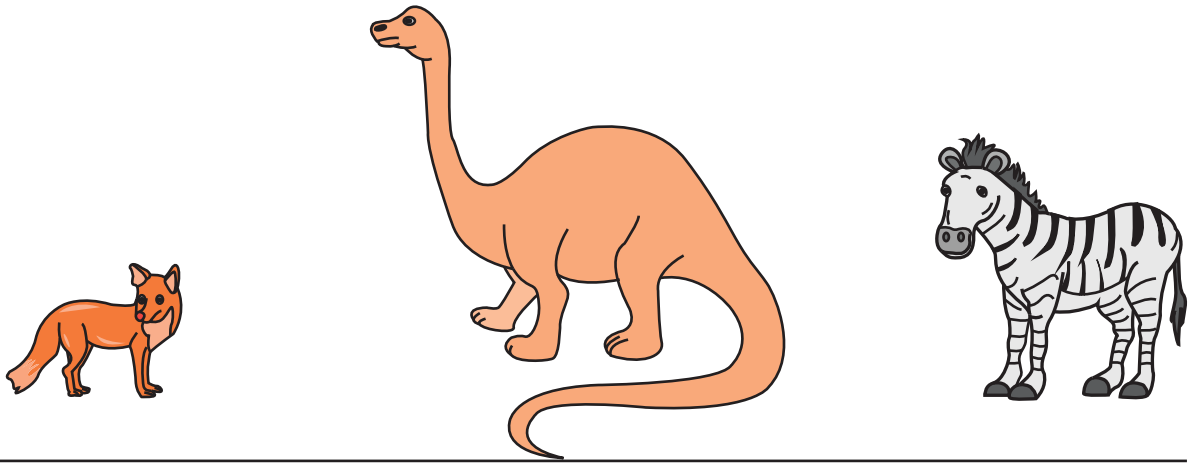

2)

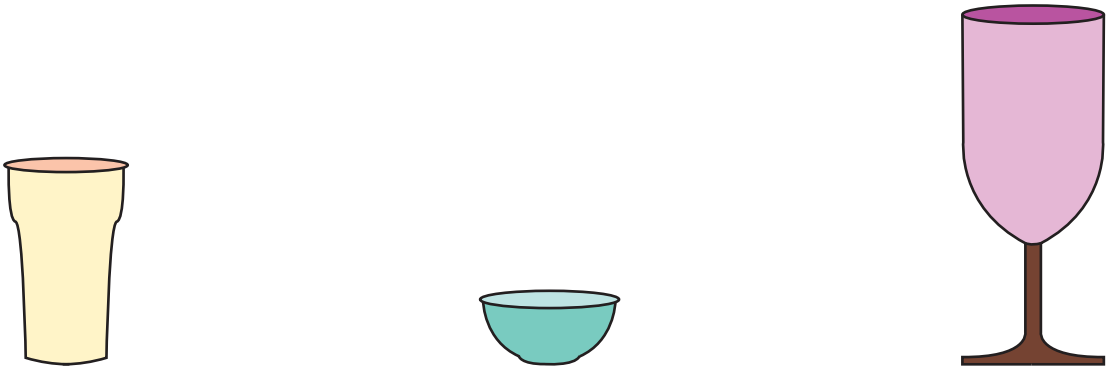

3)

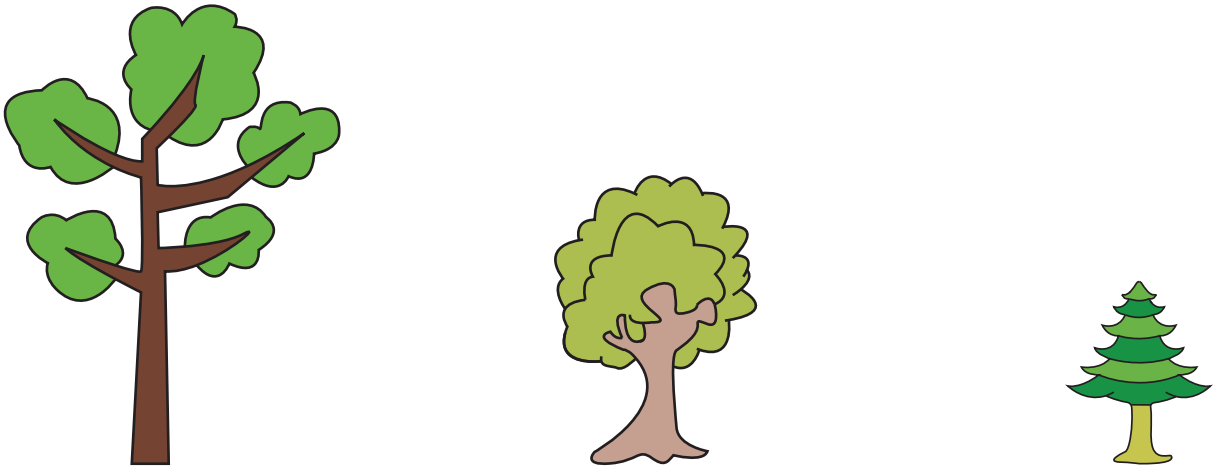

Tall vs Short

Name _____

Score _____

Answer key

Check mark the tallest object and cross out the shortest one.

1)

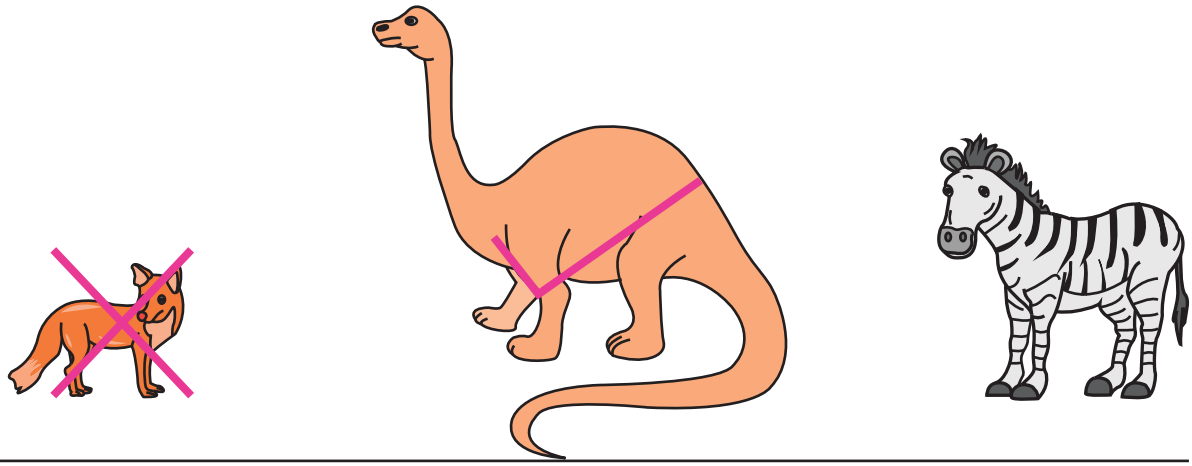

2)

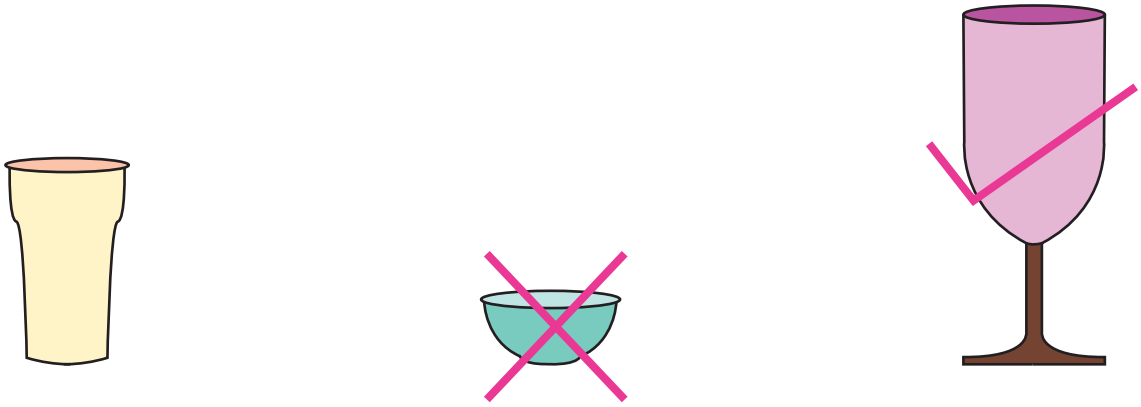

3)

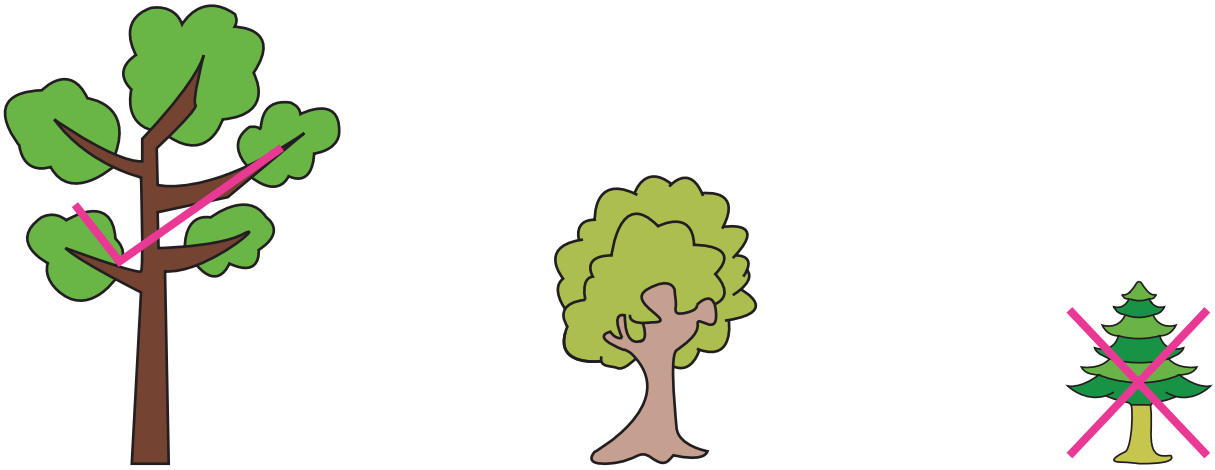