Tall vs Short

Name _____

Score _____

Number the objects from tallest to shortest.

1)

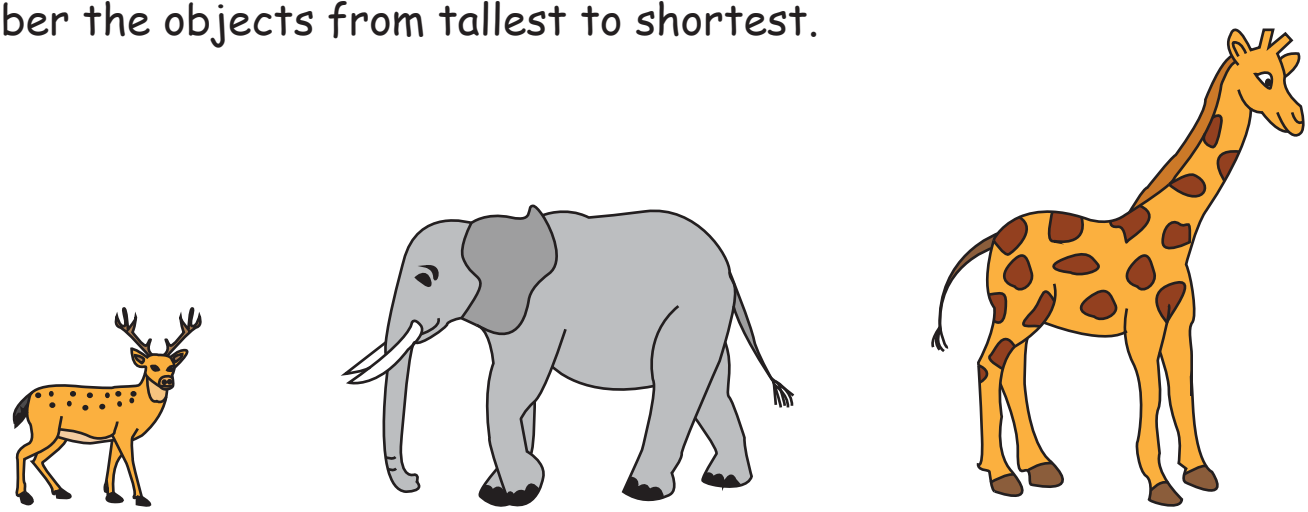

2)

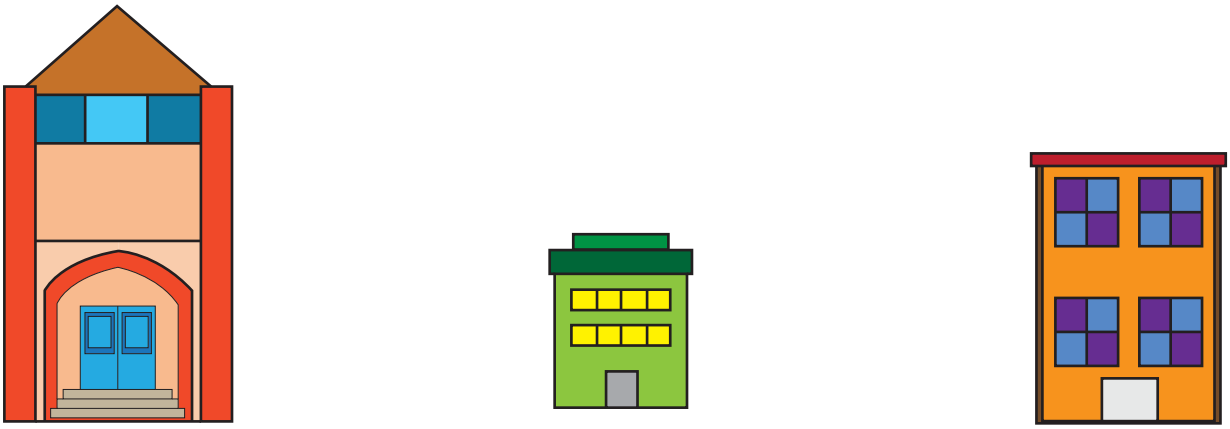

3)

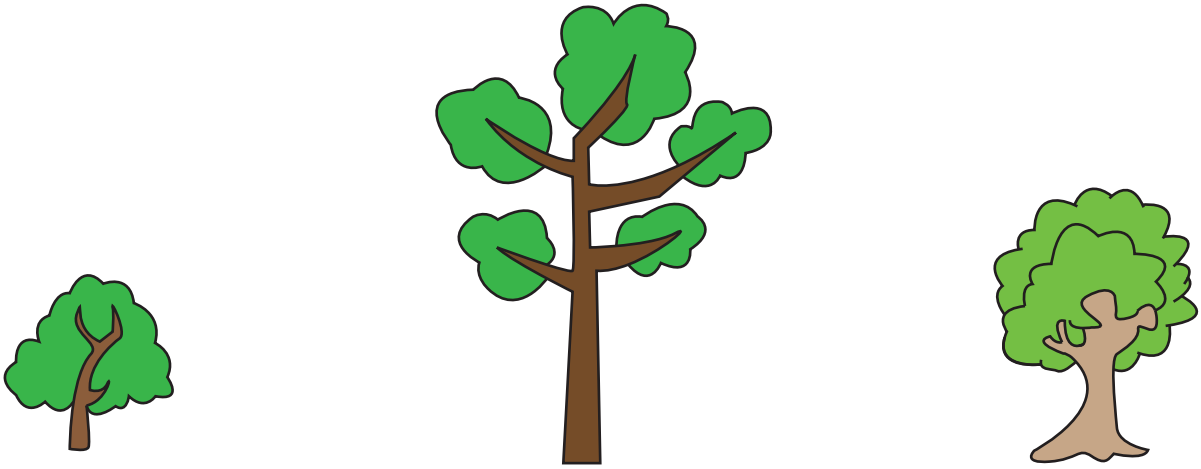

Tall vs Short

Answer key

Name _____

Score _____

Number the objects from tallest to shortest.

1)

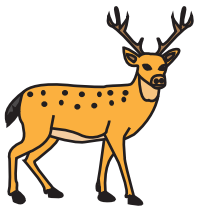

3

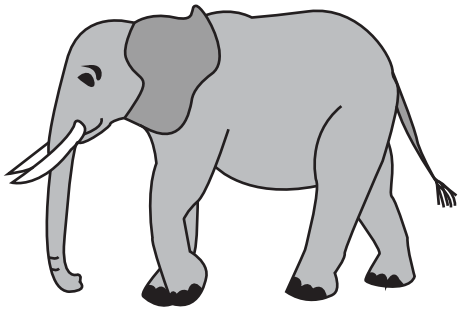

2

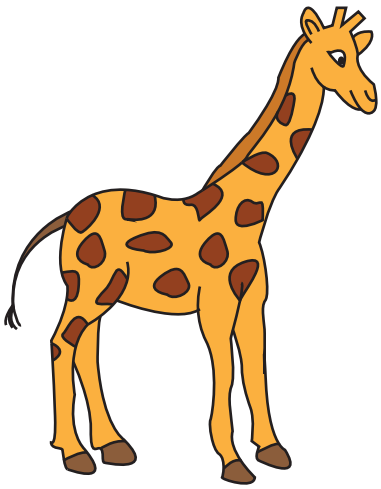

1

2)

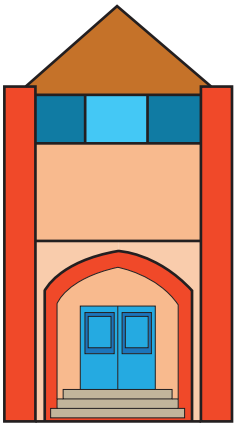

1

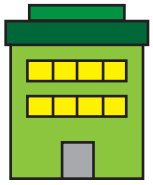

3

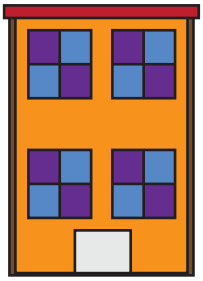

2

3)

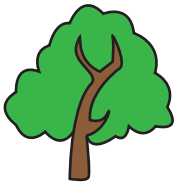

3

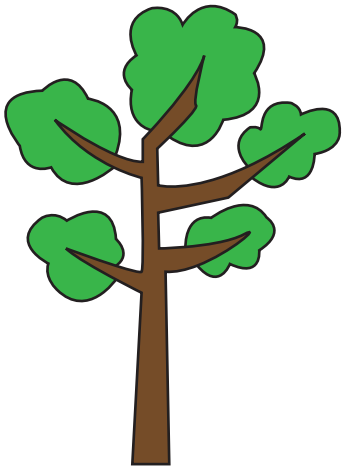

1

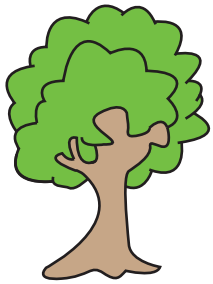

2