





Big vs Small



Name _____

Score _____

A) Which is bigger? Circle it.



B) Which is smaller? Circle it.







Big vs Small

Answer key

Name _____

Score _____

A) Which is bigger? Circle it.



B) Which is smaller? Circle it.

