Subtraction using Shapes

Name _____

Score _____

SS:III:13

Count the shapes, write the count on the boxes given below and subtract .

1)

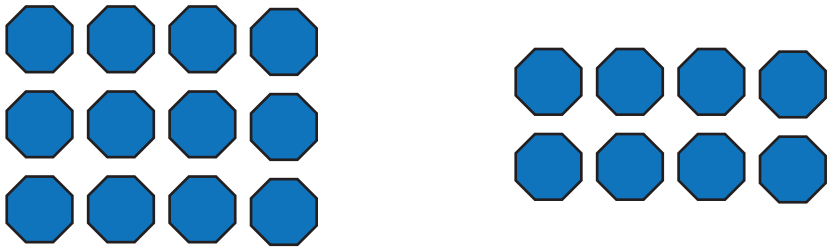

[ ] – [ ] = [ ]

2)

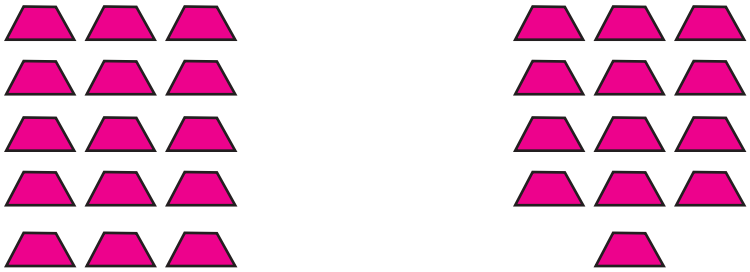

[ ] – [ ] = [ ]

3)

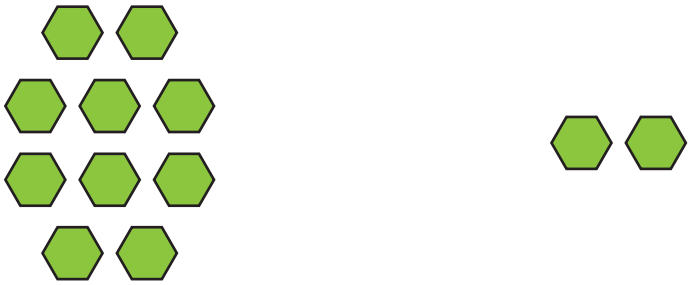

[ ] – [ ] = [ ]

4)

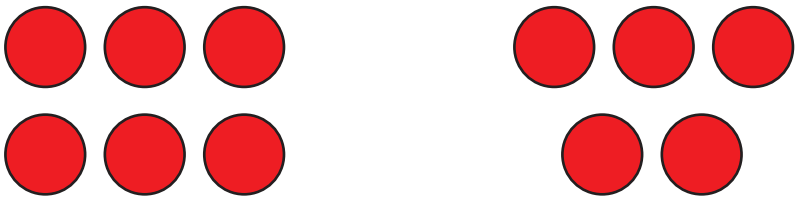

[ ] – [ ] = [ ]

Subtraction using Shapes

Name _____

Score _____

Answer key

SS:III:13

Count the shapes, write the count on the boxes given below and subtract .

1)

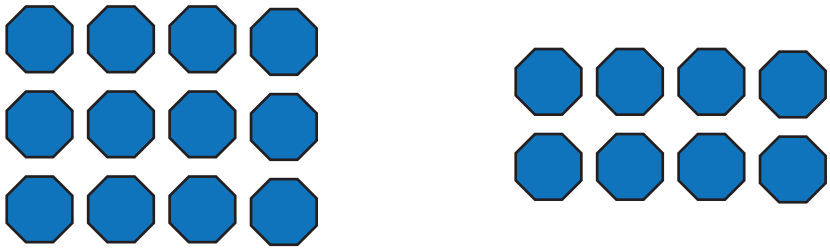

12 – 8 = 4

2)

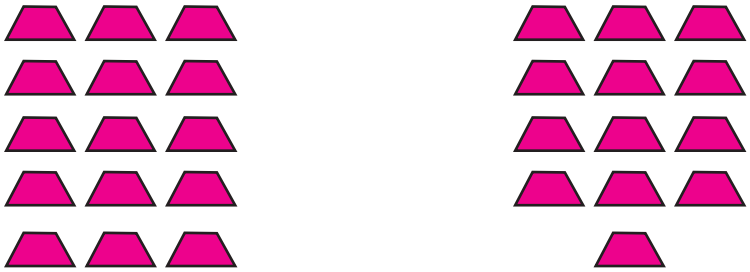

15 – 13 = 2

3)

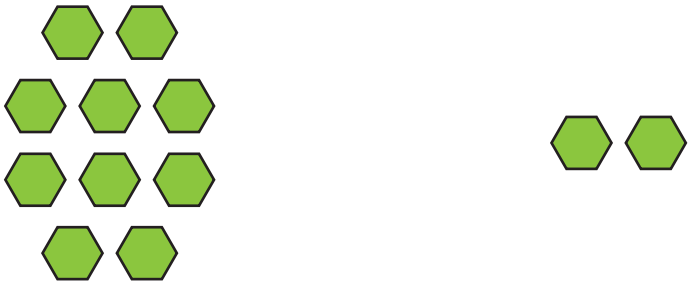

10 – 2 = 8

4)

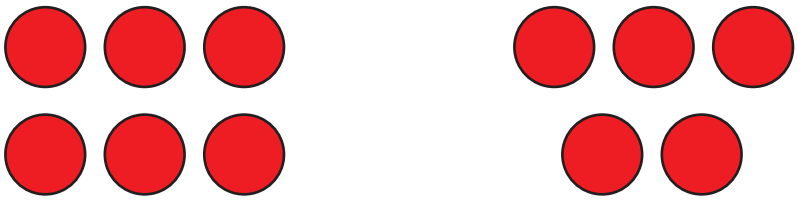

6 – 5 = 1