Subtraction using Shapes

Name _____

Score _____

SS:III:11

Count the shapes and find the difference.

1) 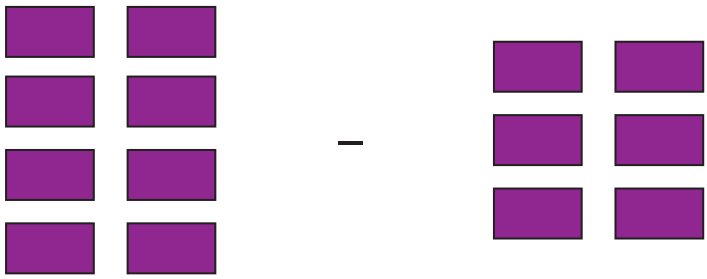 = ☐

2) 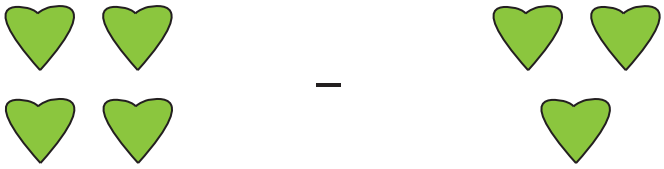 = ☐

3) 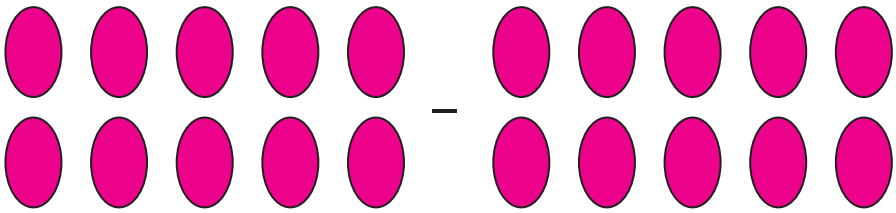 = ☐

4) 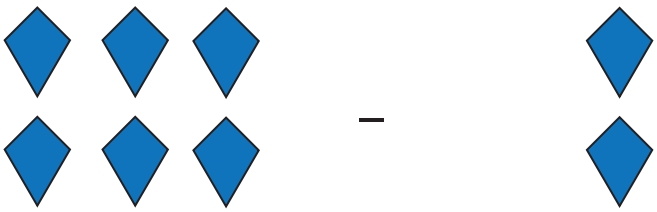 = ☐

5) 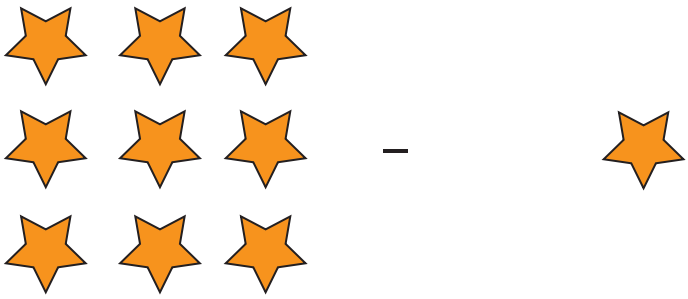 = ☐

Subtraction using Shapes

Name _____

Score _____

Answer key

SS:III:11

1)

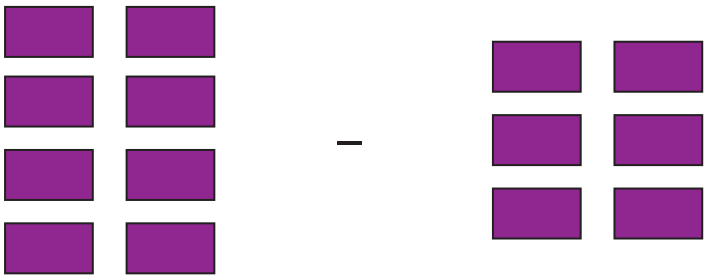

= **2**

2)

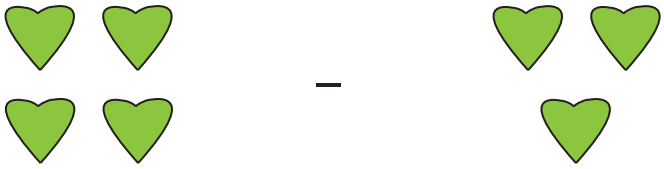

= **1**

3)

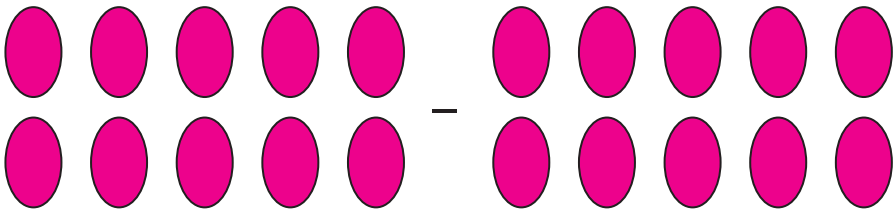

= **0**

4)

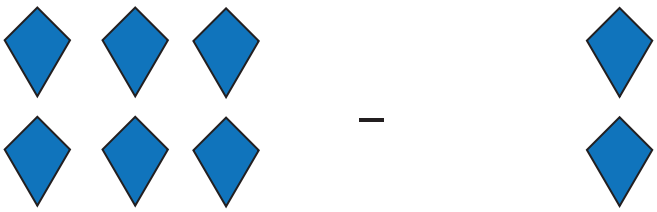

= **4**

5)

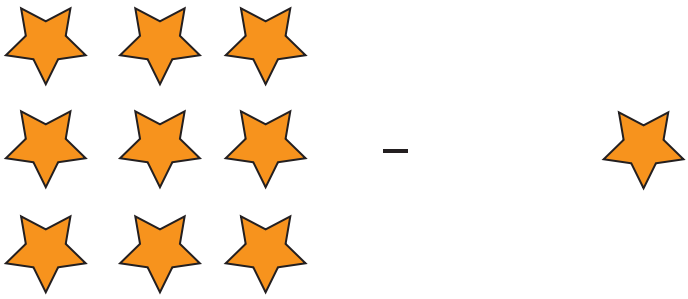

= **8**