Picture Subtraction

Name _____

Score _____

SS:III:06

Count the pictures to find the difference.

1)

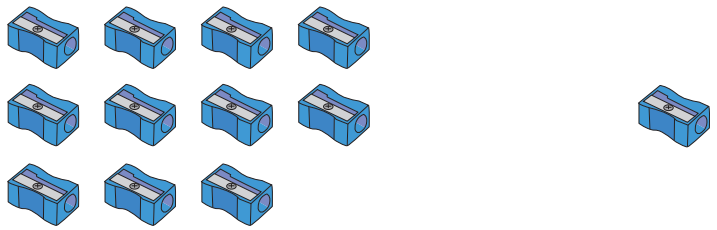

[ ] – [ ] = [ ]

2)

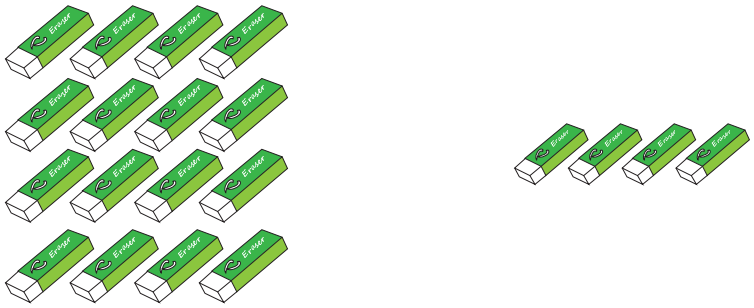

[ ] – [ ] = [ ]

3)

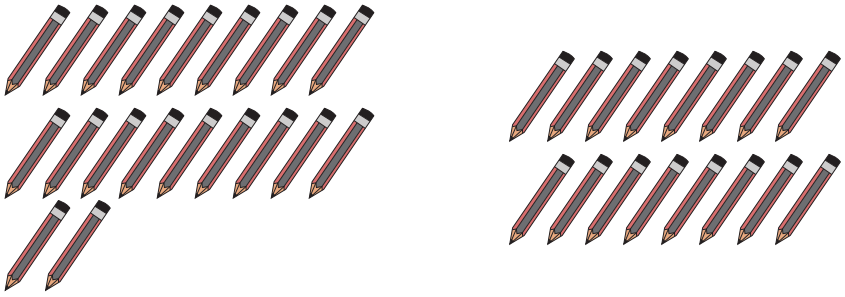

[ ] – [ ] = [ ]

4)

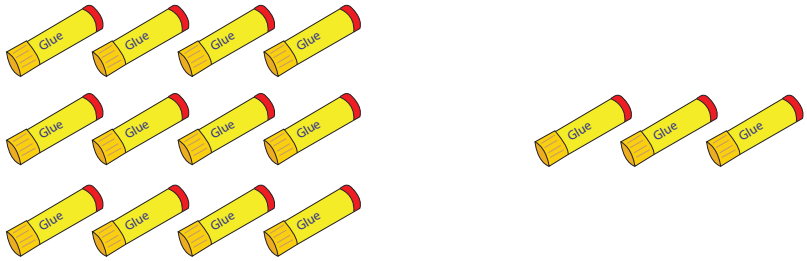

[ ] – [ ] = [ ]

Picture Subtraction

Name _____

Score _____

Answer key

SS:III:06

Count the pictures to find the difference.

1)

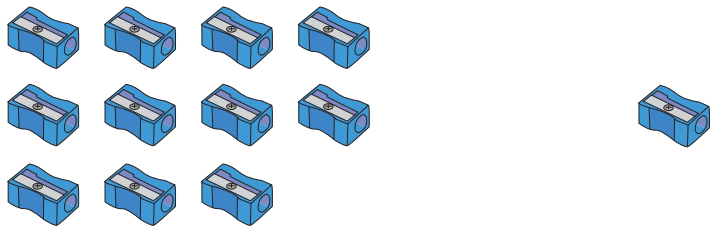

11 – 1 = 10

2)

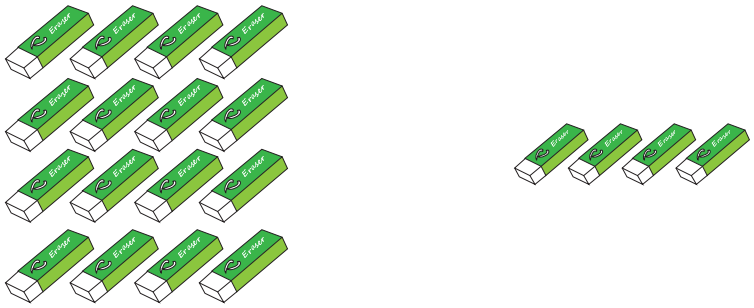

16 – 4 = 12

3)

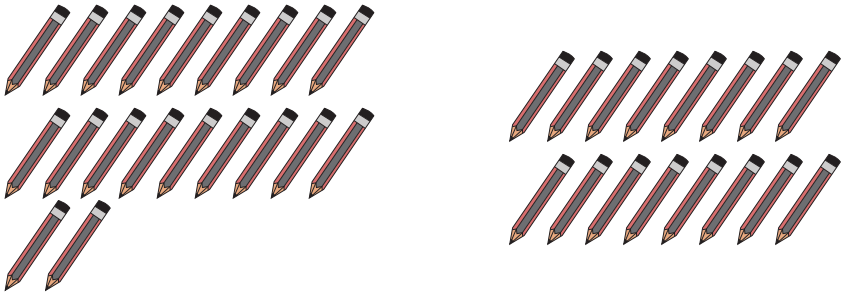

20 – 16 = 4

4)

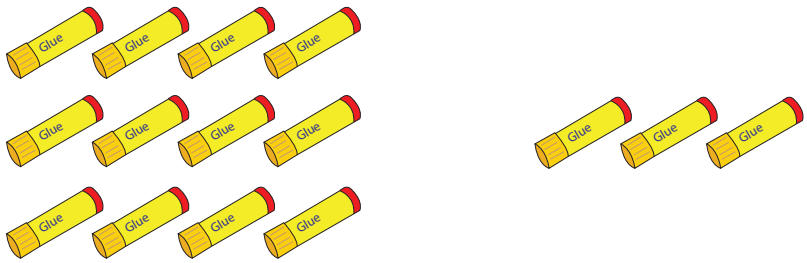

12 – 3 = 9