Picture Subtraction

Name _____

Score _____

SS:III:04

Count and subtract.

1) 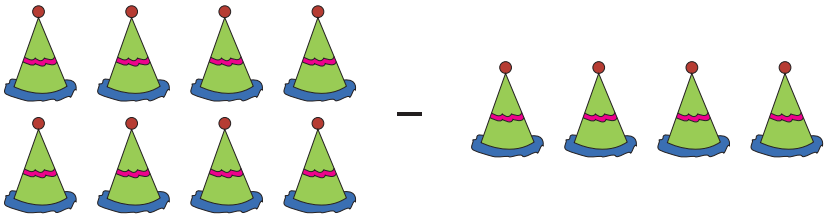

2) 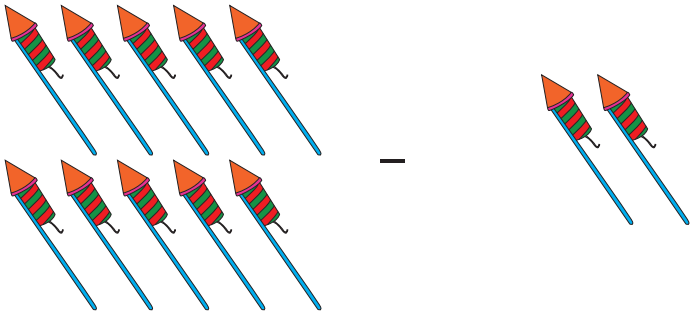

3) 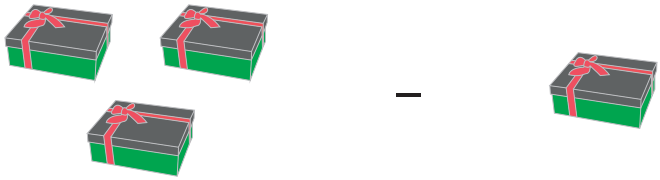

4) 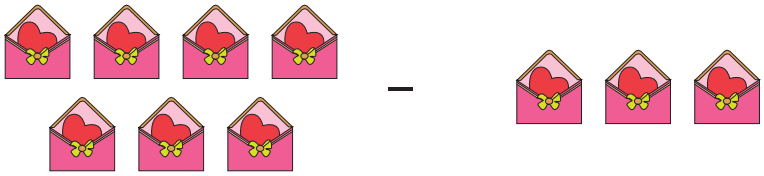

5) 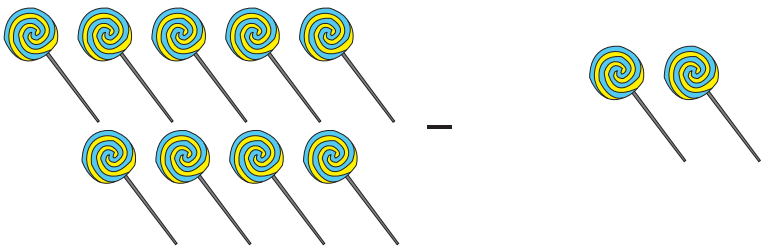

Picture Subtraction

Name _____

Score _____

Answer key

SS:III:04

Count and subtract.

1) 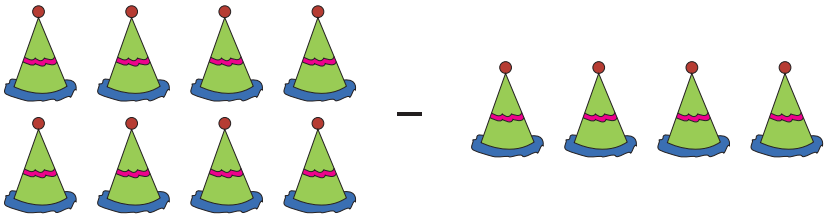 = **4**

2) 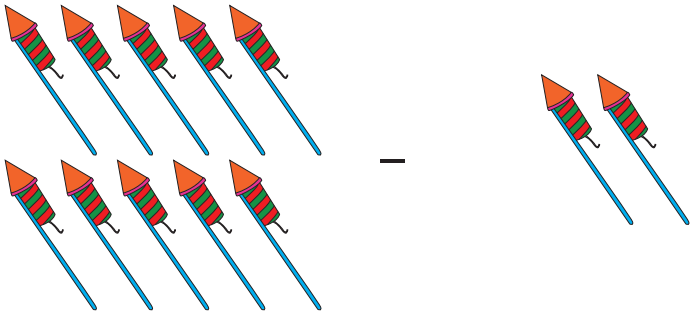 = **8**

3) 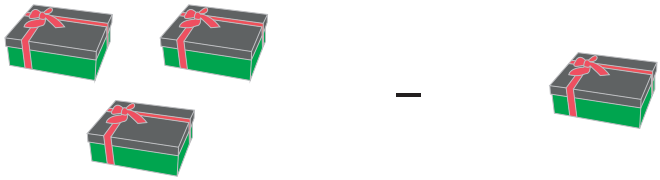 = **2**

4) 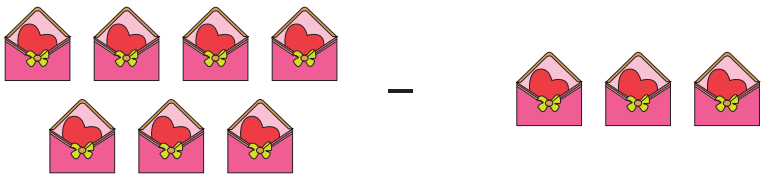 = **4**

5) 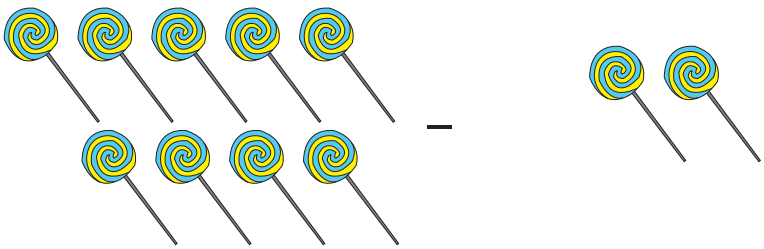 = **7**