




Picture Subtraction


Name _____

Score _____


SS:III:03

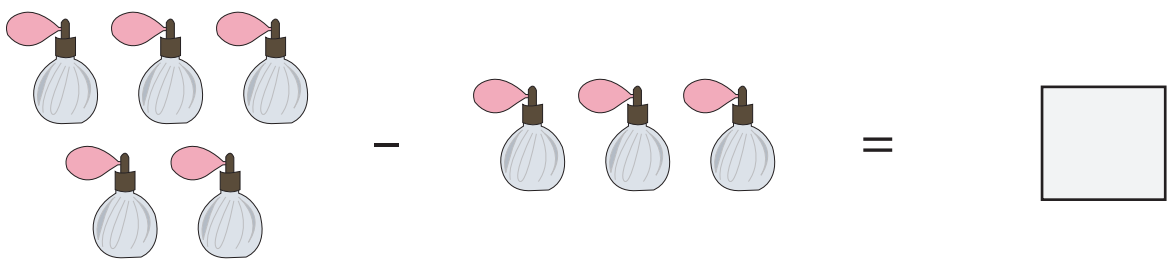
Count and subtract.

1)  6 mirrors minus 3 mirrors equals a box.

2)  2 hair dryers minus 2 hair dryers equals a box.

3)  10 paintbrushes minus 5 paintbrushes equals a box.

4)  8 crowns minus 1 crown equals a box.

5)  5 perfume bottles minus 3 perfume bottles equals a box.



Picture Subtraction


Name _____


Score _____

Answer key


SS:III:03

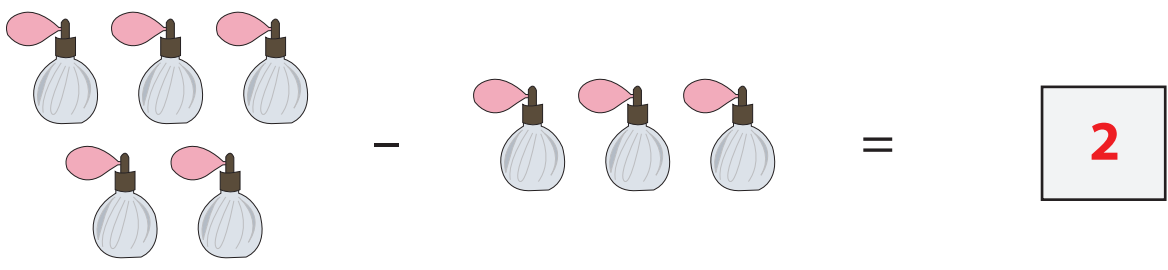
Count and subtract.

1)  6 mirrors minus 3 mirrors equals 3 mirrors.

2)  2 hair dryers minus 2 hair dryers equals 0 hair dryers.

3)  10 paintbrushes minus 5 paintbrushes equals 5 paintbrushes.

4)  8 crowns minus 1 crown equals 7 crowns.

5)  5 perfume bottles minus 3 perfume bottles equals 2 perfume bottles.