Picture Subtraction

Name _____

Score _____

SS:III:02

Count and subtract.

1)

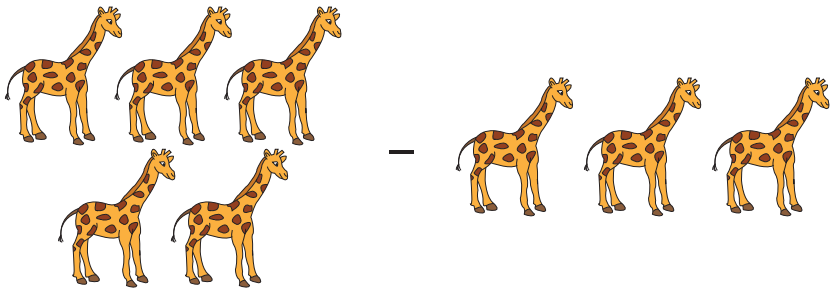

_ = ☐

2)

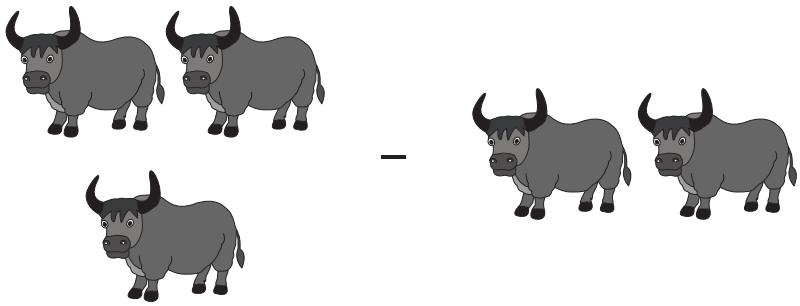

_ = ☐

3)

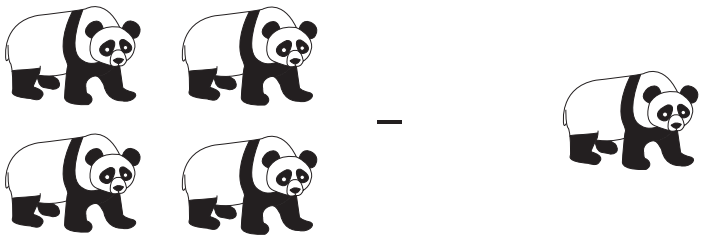

_ = ☐

4)

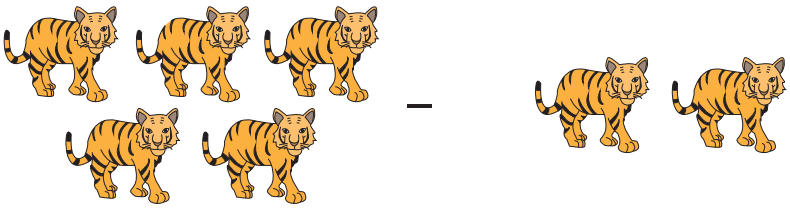

_ = ☐

5)

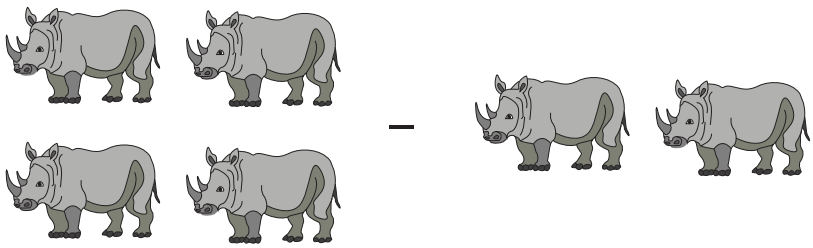

_ = ☐

Picture Subtraction

Name _____

Score _____

Answer key

SS:III:02

Count and subtract.

1) 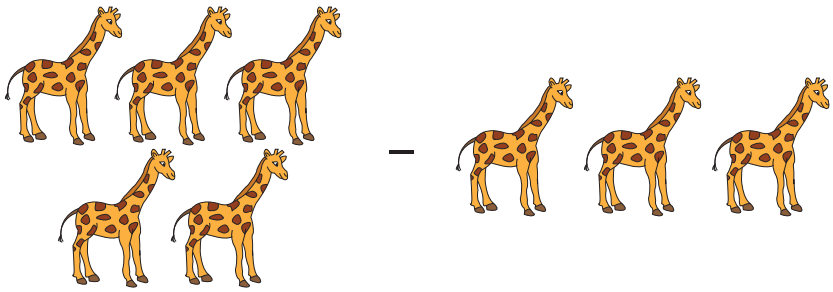 = **2**

2) 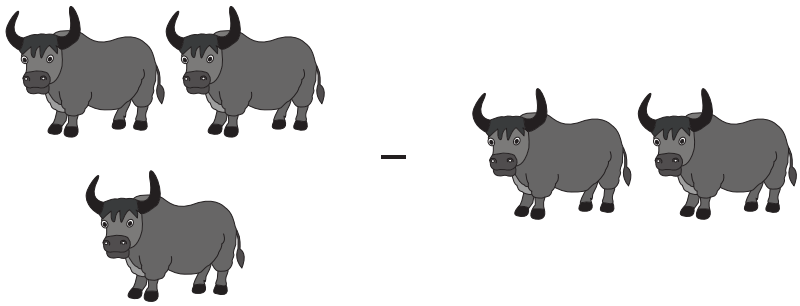 = **1**

3) 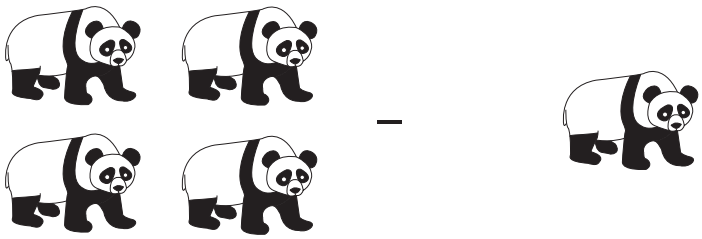 = **3**

4) 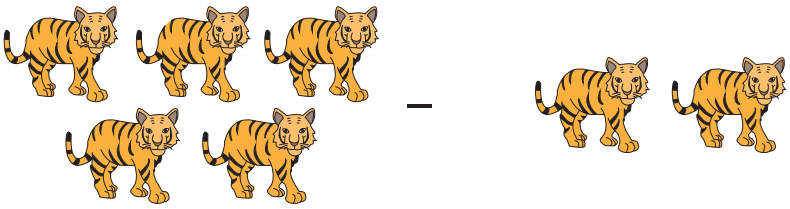 = **3**

5) 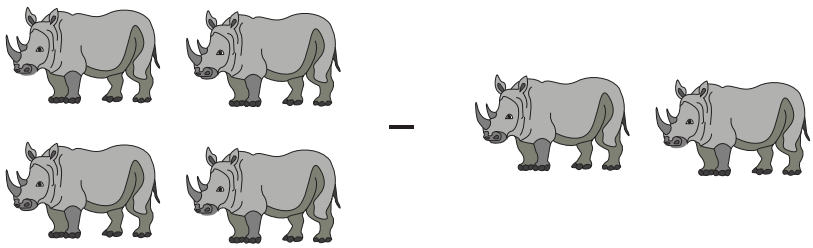 = **2**