Picture Subtraction

Name _____

Score _____

SS:III:01

Count and subtract.

1)

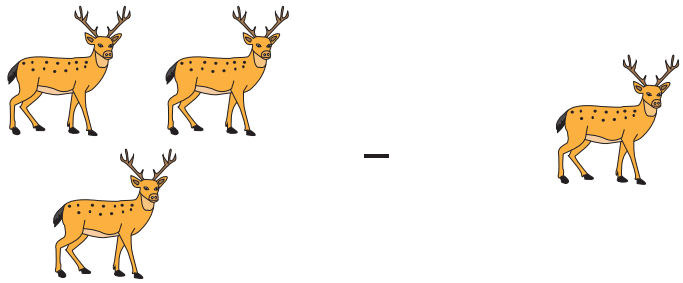

_ _ =

2)

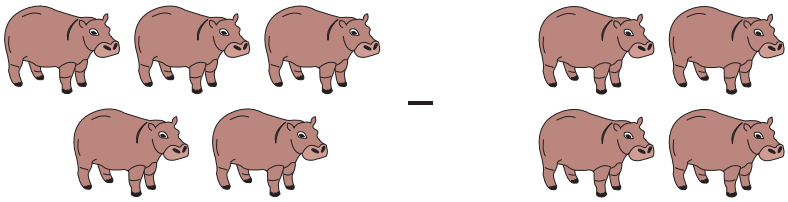

_ _ =

3)

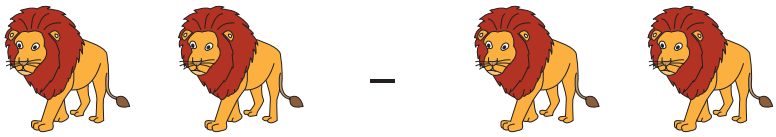

_ _ =

4)

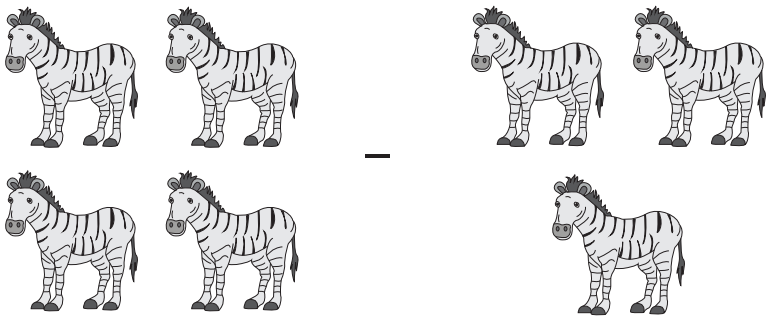

_ _ =

5)

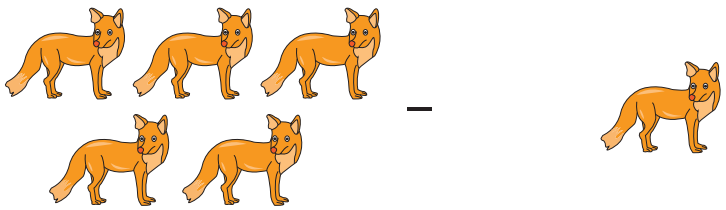

_ _ =

Picture Subtraction

Name _____

Score _____

Answer key

SS:III:01

Count and subtract.

1) 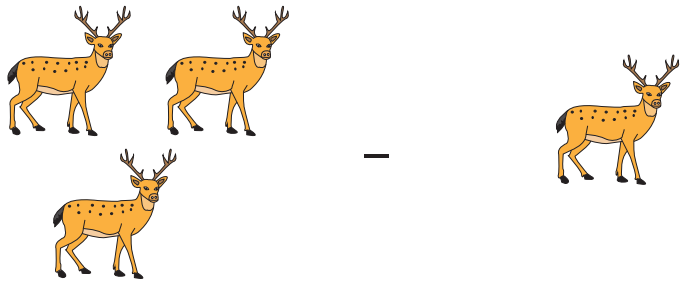 = **2**

2) 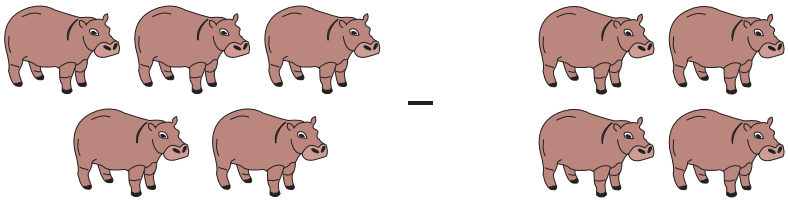 = **1**

3) 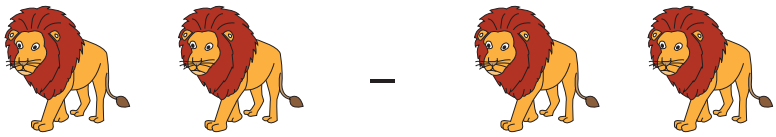 = **0**

4) 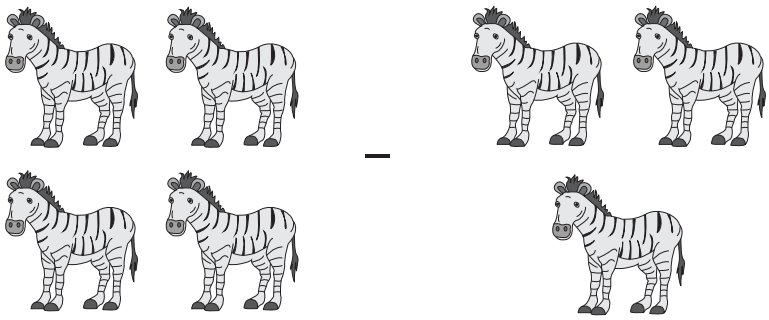 = **1**

5) 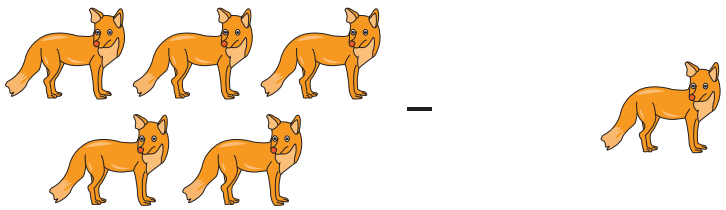 = **4**