DECOMPOSING 3-D SHAPES

Name _____

Score _____

CD:27

Decompose the given 3-D objects into standard 3-D shapes. Draw and name them.

1)

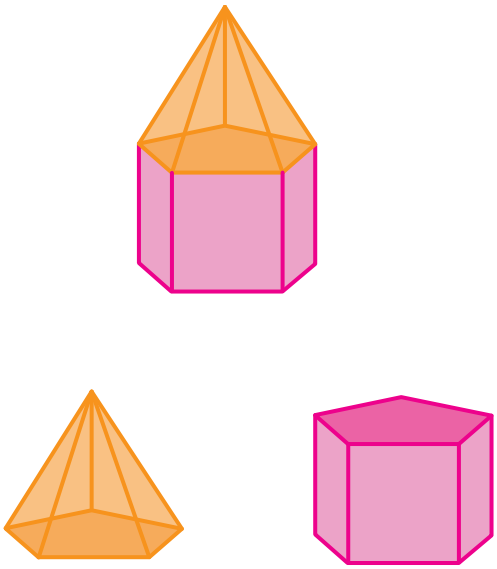

_____

2)

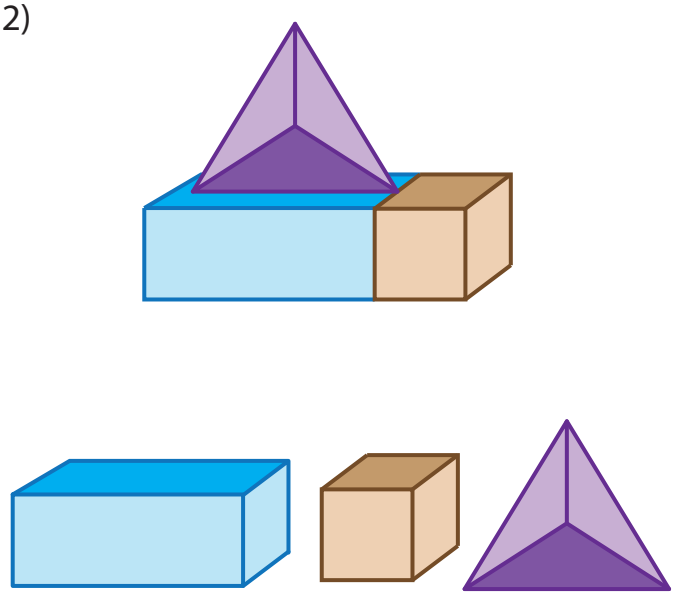

_____

3)

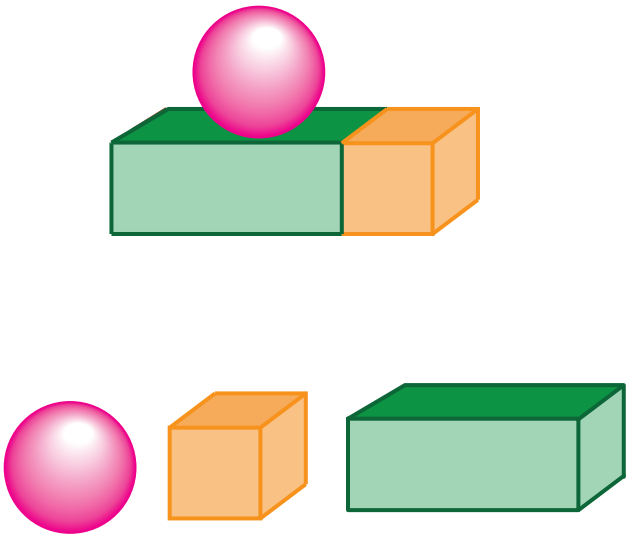

_____

4)

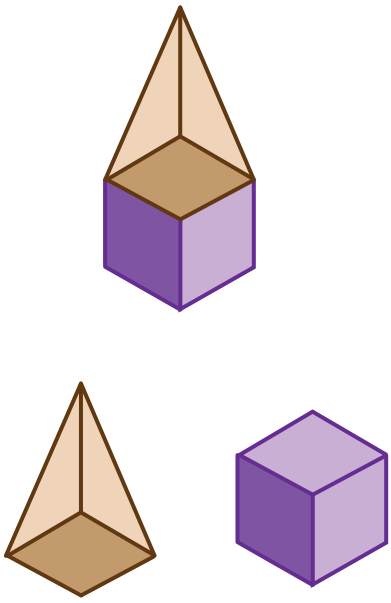

_____

DECOMPOSING 3-D SHAPES

Name _____

Score _____

Answer key

CD:27

Decompose the given 3-D objects into standard 3-D shapes. Draw and name them.

1)

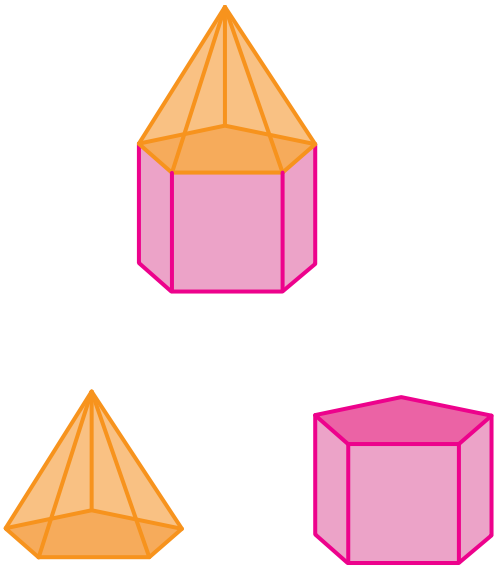

Pentagonal pyramid, Pentagonal prism

2)

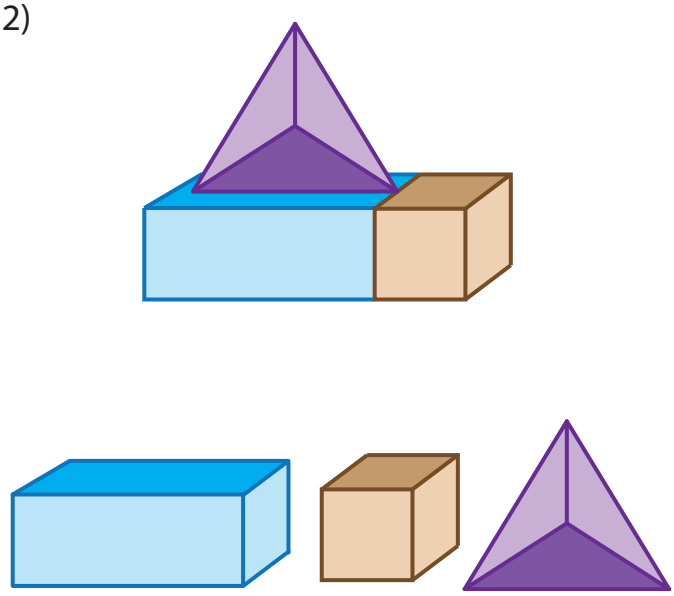

Rectangular prism, Cube, Triangular pyramid

3)

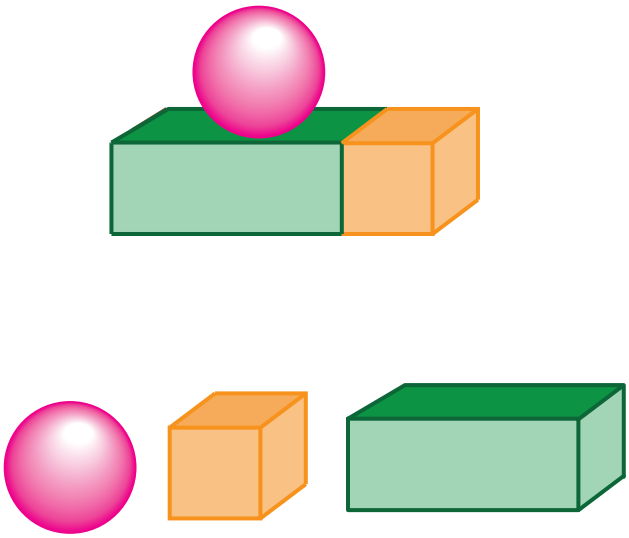

Sphere, Cube, Rectangular prism

4)

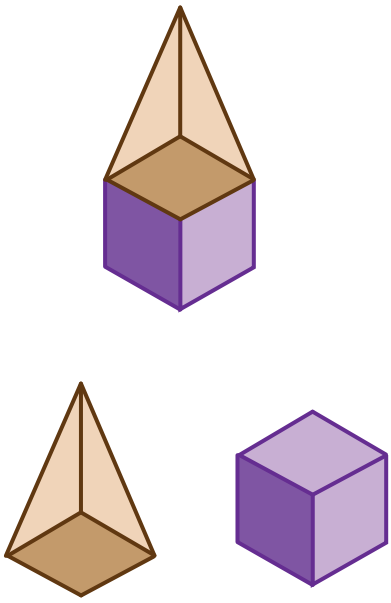

Square pyramid, Cube