DECOMPOSING 3-D SHAPES

Name _____

Score _____

CD:26

Decompose the given 3-D objects into standard 3-D shapes. Draw and name them.

1)

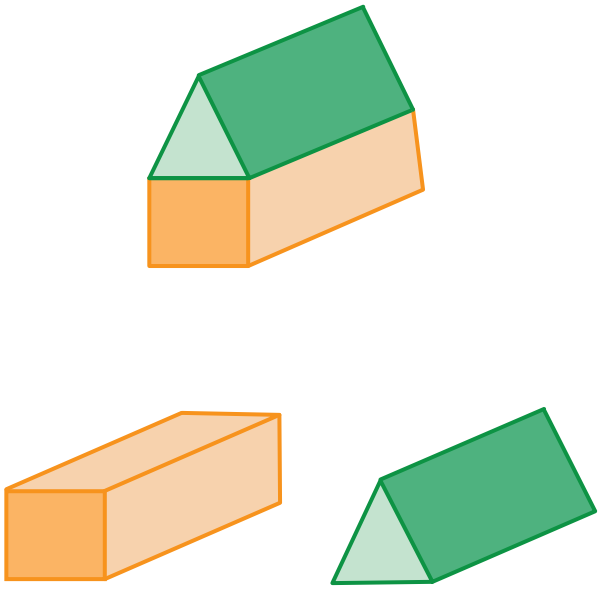

_____

2)

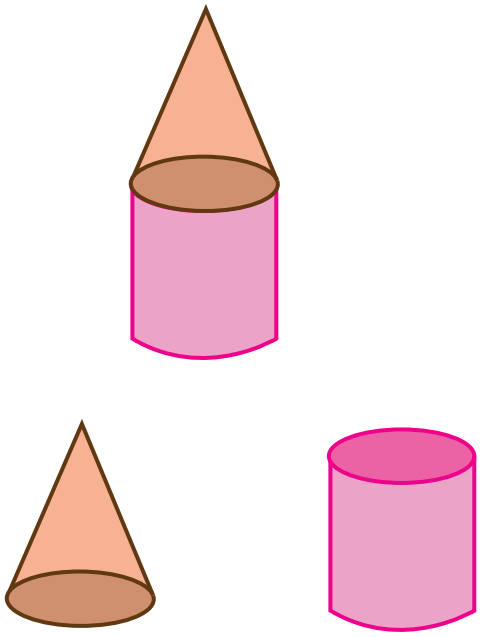

_____

3)

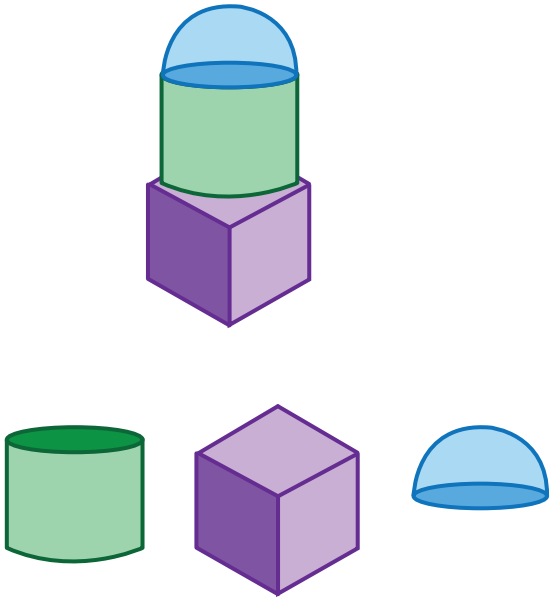

_____

4)

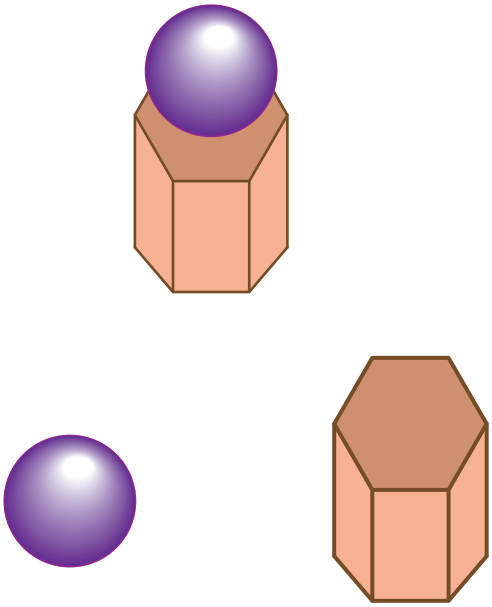

_____

DECOMPOSING 3-D SHAPES

Name _____

Score _____

Answer key

CD:26

Decompose the given 3-D objects into standard 3-D shapes. Draw and name them.

1)

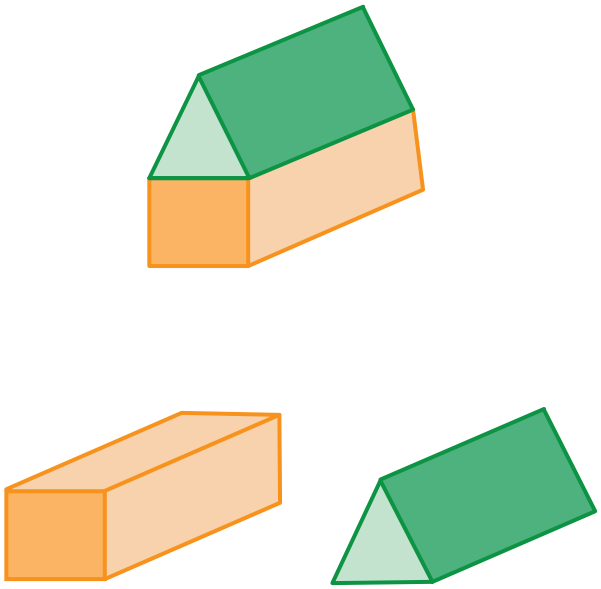

Rectangular prism, Triangular prism

2)

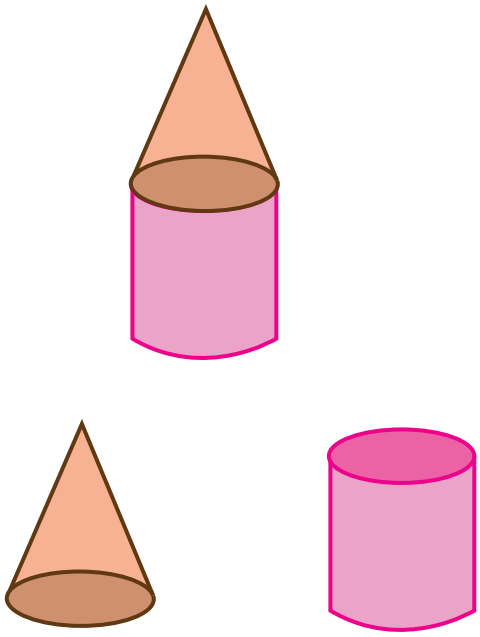

Cone, Cylinder

3)

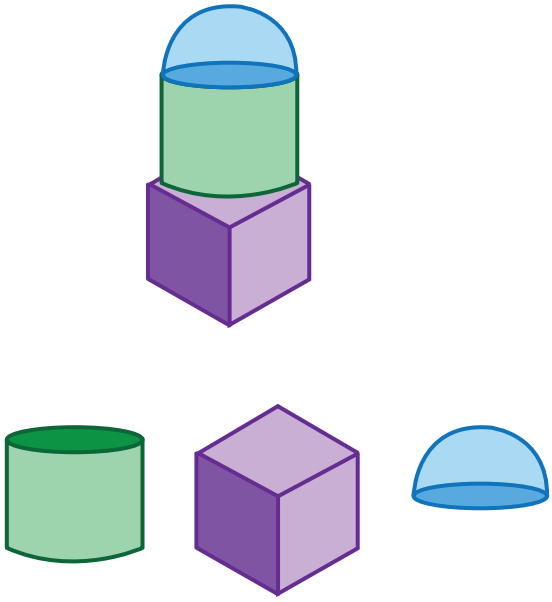

Cylinder, Cube, Hemisphere

4)

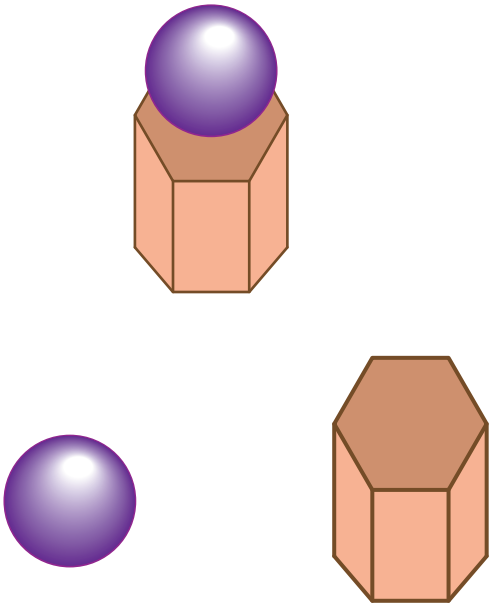

Sphere, Hexagonal prism