DECOMPOSING 3-D SHAPES

Name _____

Score _____

CD:25

Decompose the given 3-D objects into standard 3-D shapes. Draw and name them.

1)

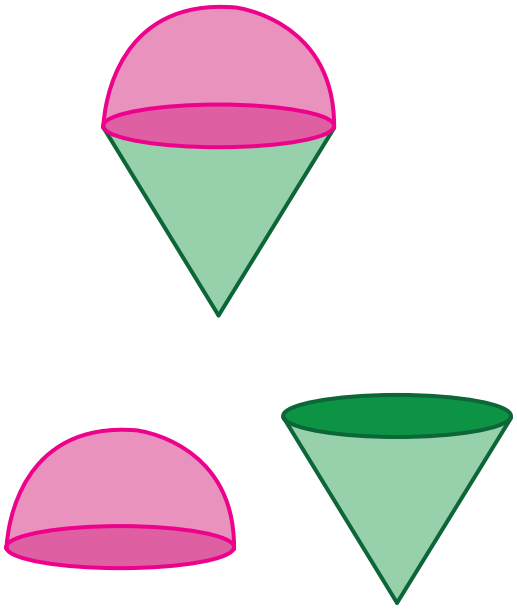

_____

2)

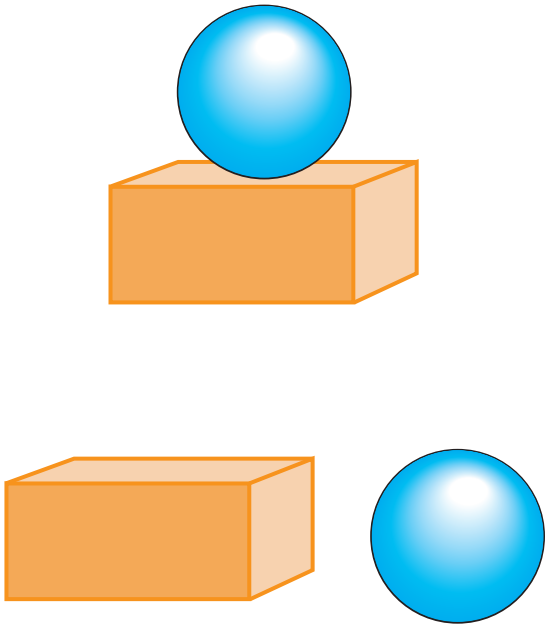

_____

3)

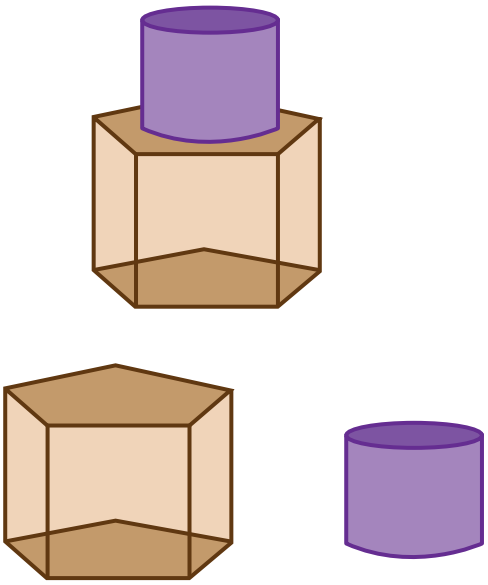

_____

4)

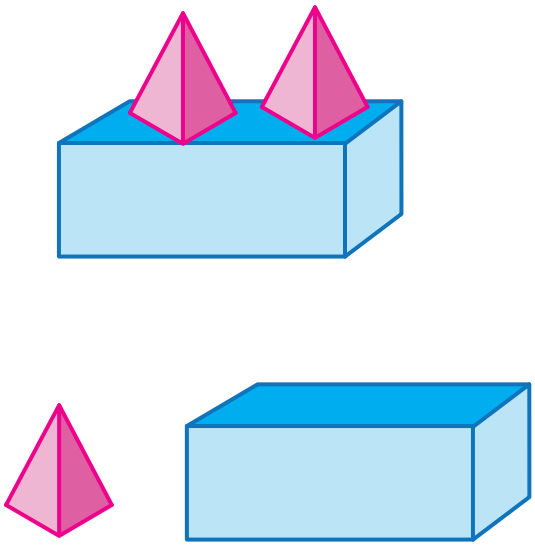

_____

DECOMPOSING 3-D SHAPES

Name _____

Score _____

Answer key

CD:25

Decompose the given 3-D objects into standard 3-D shapes. Draw and name them.

1)

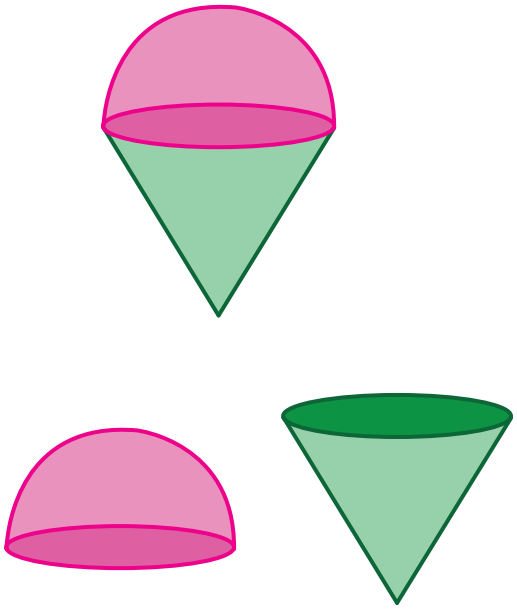

Hemisphere, Cone

2)

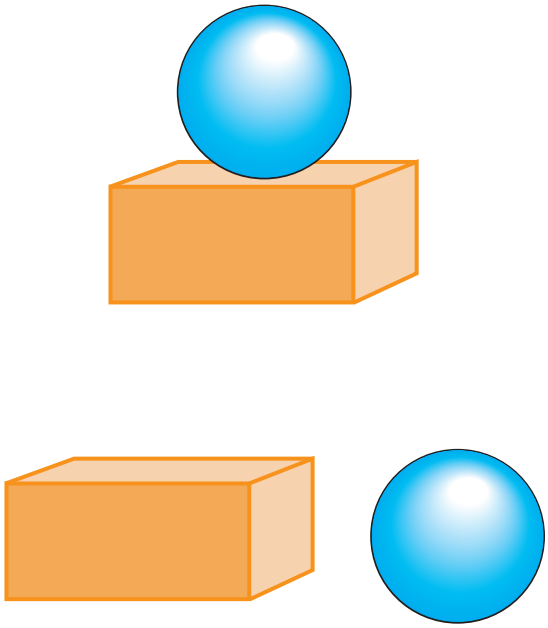

Rectangular prism , Sphere

3)

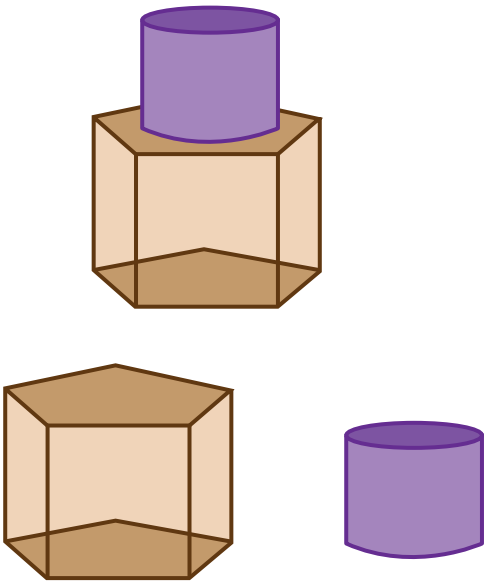

Pentagonal prism, Cylinder

4)

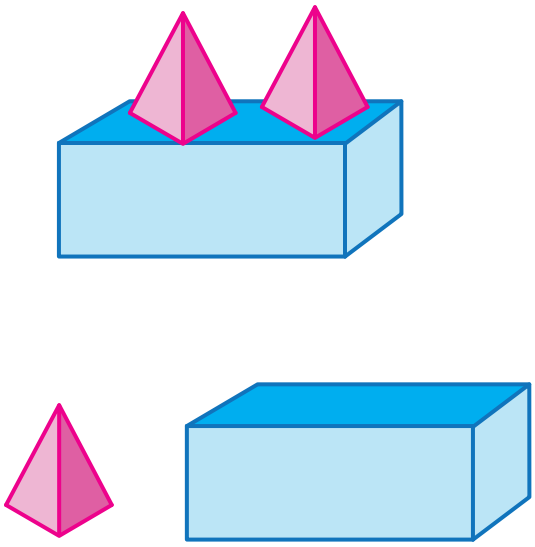

Triangular pyramid, Rectangular prism