Composing 3-D shapes

Name _____

Score _____

Answer key

CD:24

How have these shapes been used? Match the following.

1) 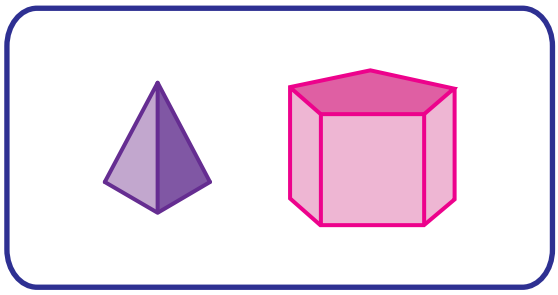

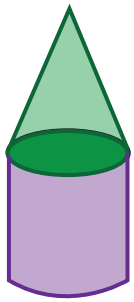

2) 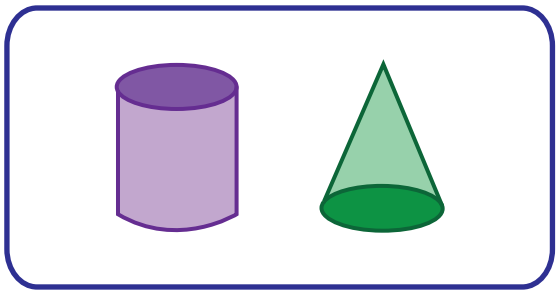

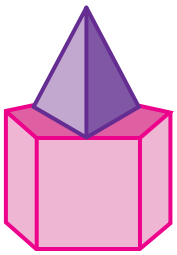

3) 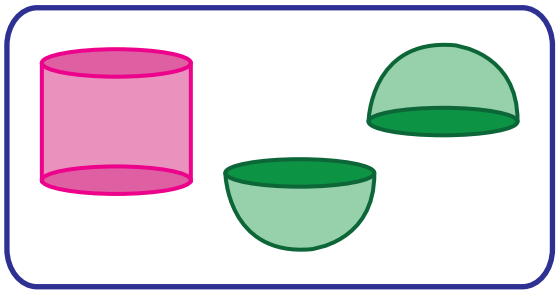

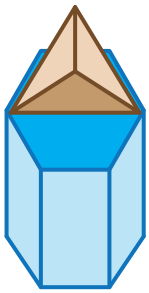

4) 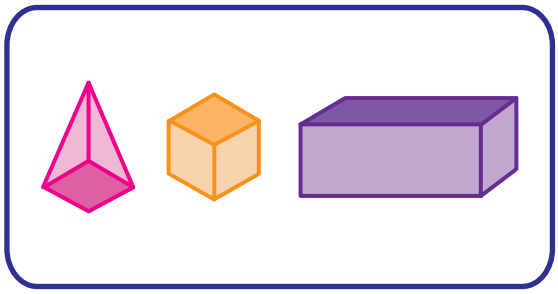

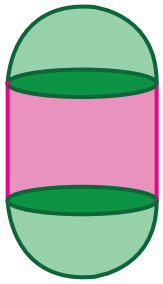

5) 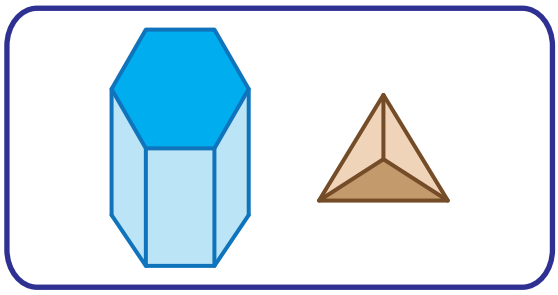

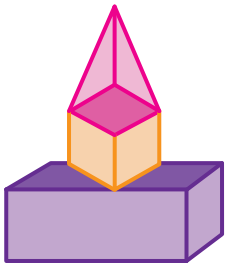

Composing 3-D shapes

Name _____

Score _____

Answer key

CD:24

How have these shapes been used? Match the following.

1)

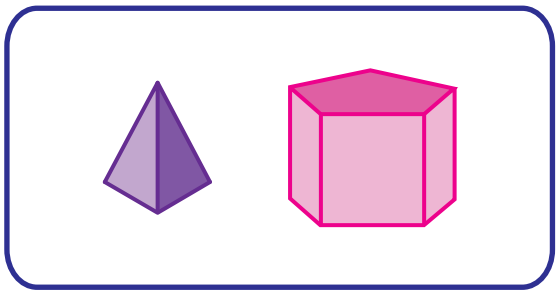

2)

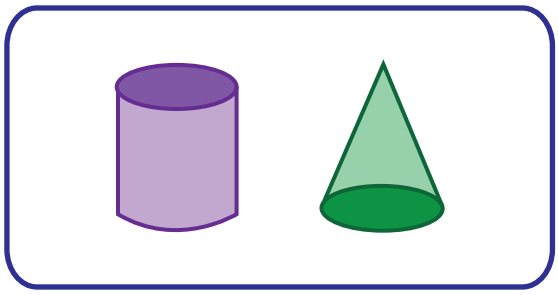

3)

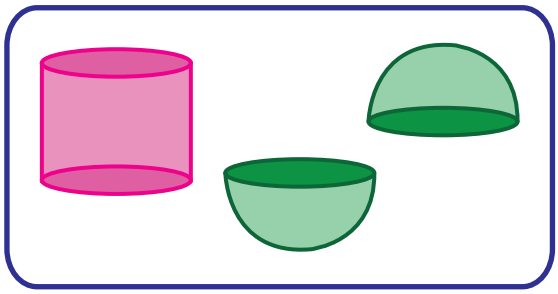

4)

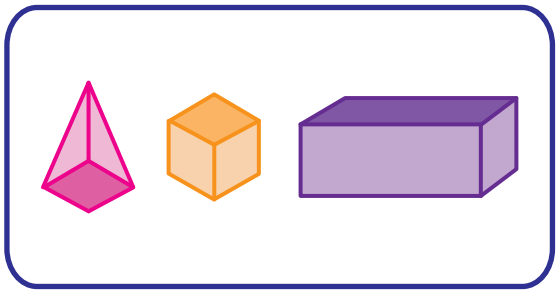

5)

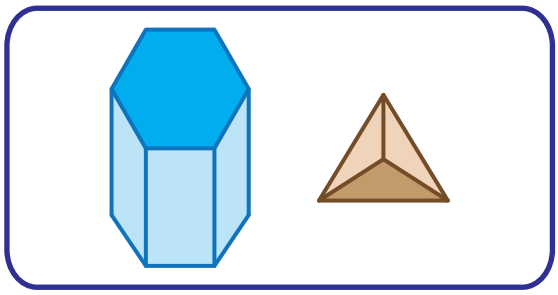

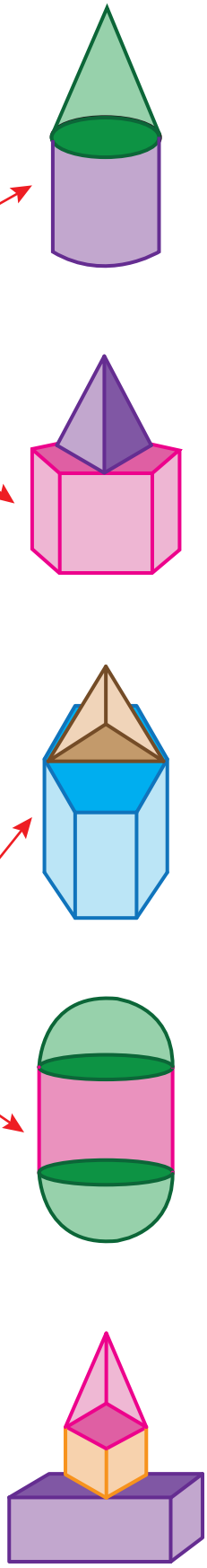