DECOMPOSING 2-D SHAPES

Name _____

Score _____

CD:13

(Answers may vary)

1)

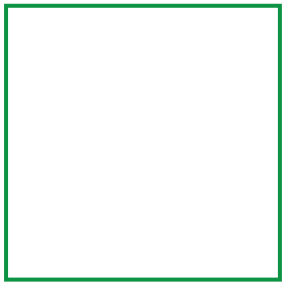

Decompose the square into 4 triangles.

2)

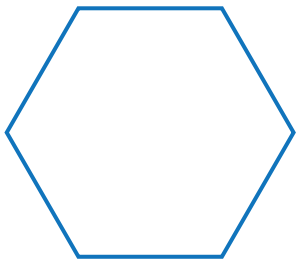

Decompose the hexagon into 3 rhombuses.

3)

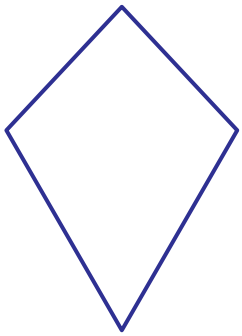

Decompose the kite into 4 triangles.

4)

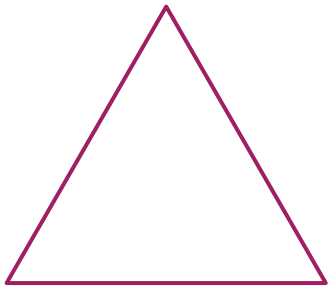

Decompose the triangle into a hexagon and 3 triangles.

5)

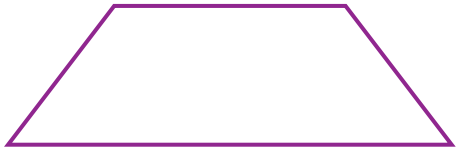

Decompose the trapezoid into 2 triangles and a rectangle.

6)

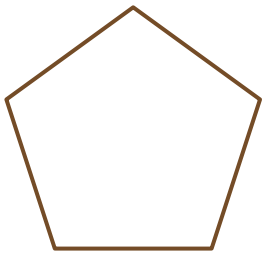

Decompose the pentagon into a trapezoid and a triangle.

DECOMPOSING 2-D SHAPES

Name _____

Score _____

CD:13

Answer key

(Answers may vary)

1)

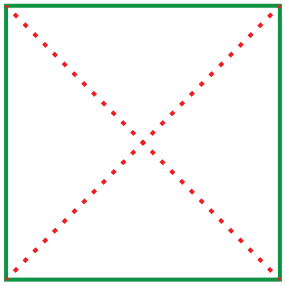

Decompose the square into 4 triangles.

2)

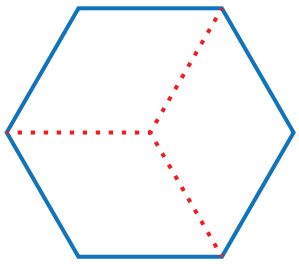

Decompose the hexagon into 3 rhombuses.

3)

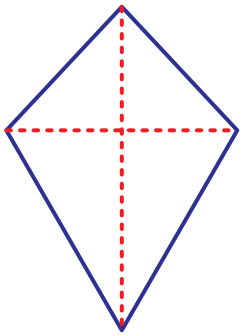

Decompose the kite into 4 triangles.

4)

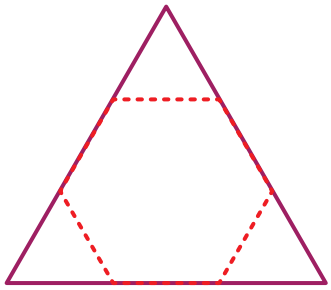

Decompose the triangle into a hexagon and 3 triangles.

5)

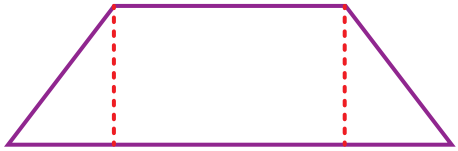

Decompose the trapezoid into 2 triangles and a rectangle.

6)

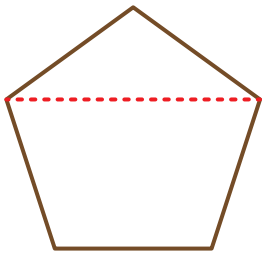

Decompose the pentagon into a trapezoid and a triangle.