DECOMPOSING 2-D SHAPES

Name _____

Score _____

CD:10

Decompose each shape into two standard or regular shapes. (Answers may vary)

1)

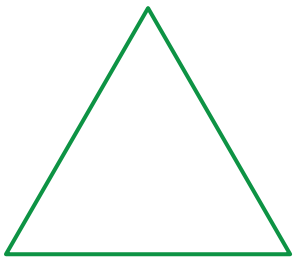

2)

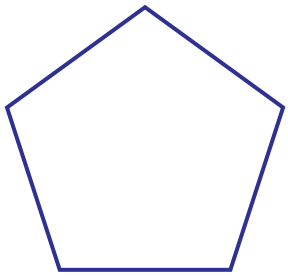

3)

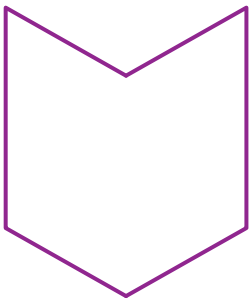

4)

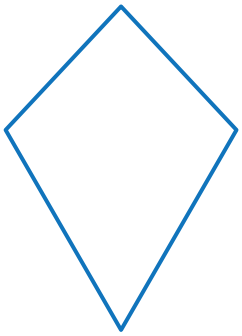

5)

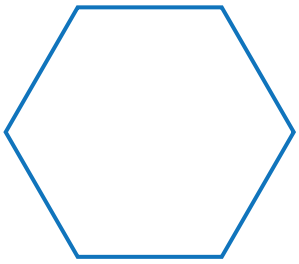

6)

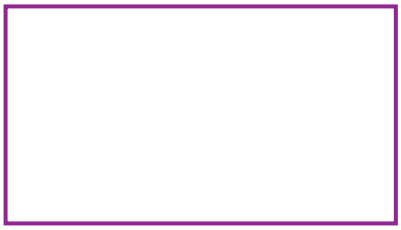

7)

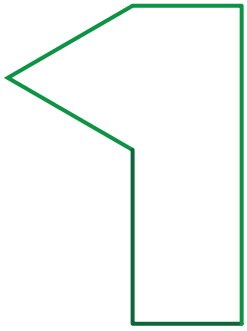

8)

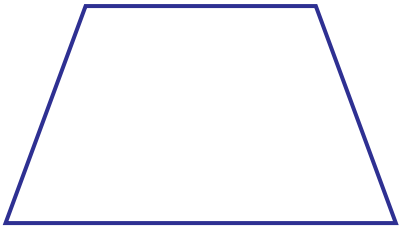

DECOMPOSING 2-D SHAPES

Name _____

Score _____

Answer key

CD:10

Decompose each shape into two standard or regular shapes. (Answers may vary)

1)

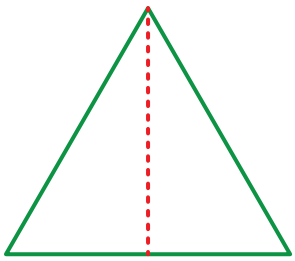

2)

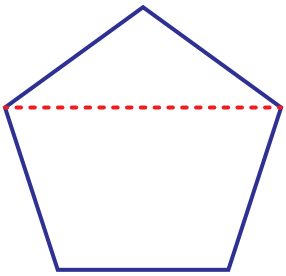

3)

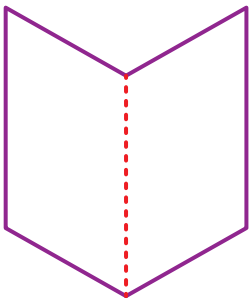

4)

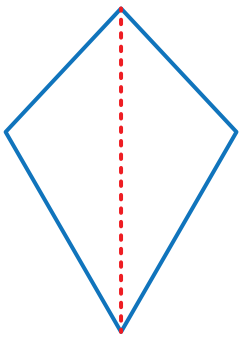

5)

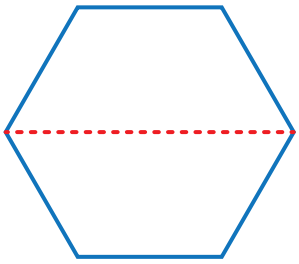

6)

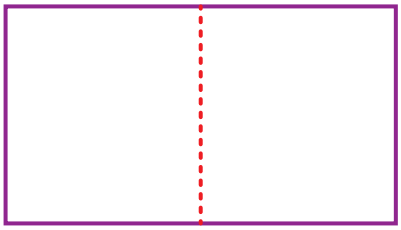

7)

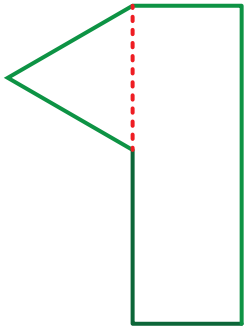

8)

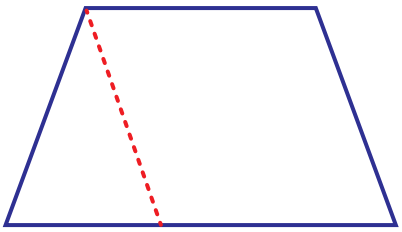