Composing 2-D shapes

Name _____

Score _____

CD:07

1)

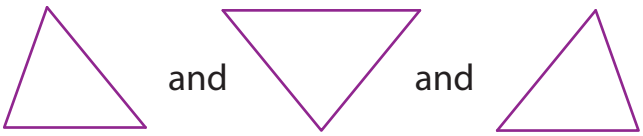

Join the given shapes to form a trapezoid.

2)

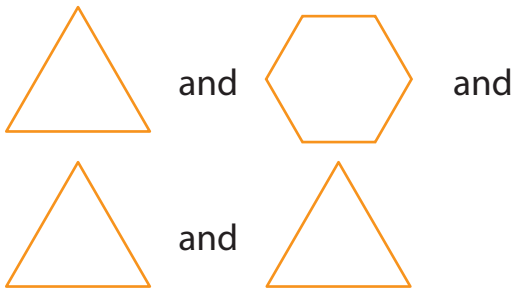

Join the given shapes to form a triangle.

3)

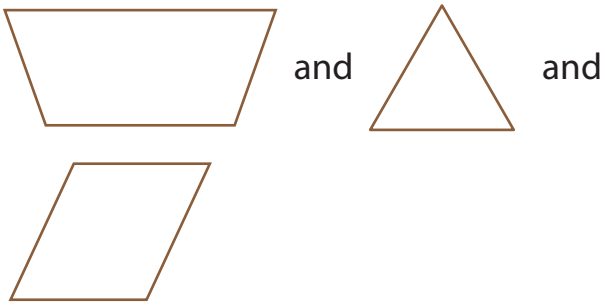

Join the given shapes to form a hexagon.

4)

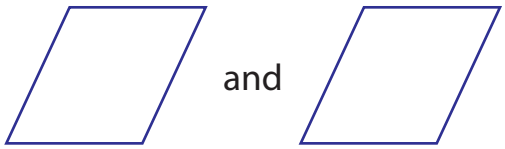

Join the given shapes to form a quadrilateral.

Composing 2-D shapes

Name _____

Score _____

Answer key

CD:07

1)

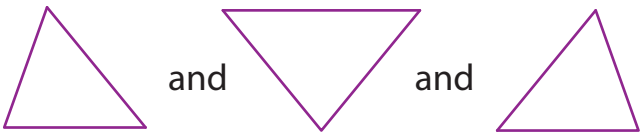

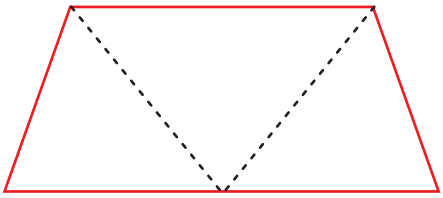

Join the given shapes to form a trapezoid.

2)

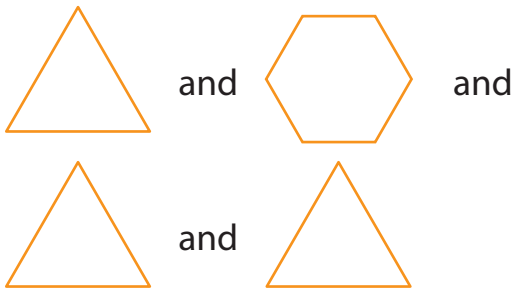

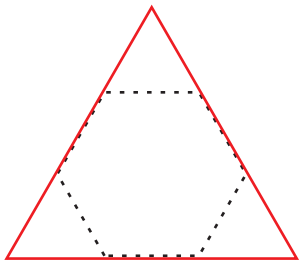

Join the given shapes to form a triangle.

3)

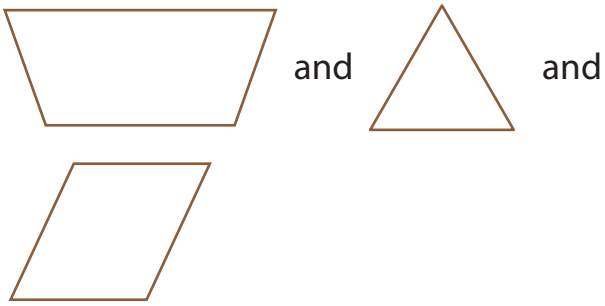

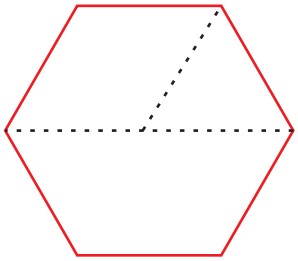

Join the given shapes to form a hexagon.

4)

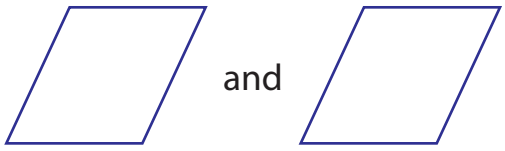

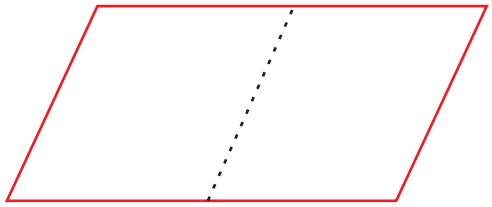

Join the given shapes to form a quadrilateral.