Composing 2-D shapes

Name _____

Score _____

CD:03

Choose from the below options, the new figures you get after decomposing each shape shown below.

1)

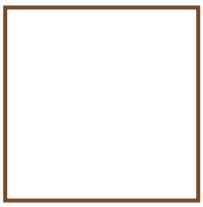

a)

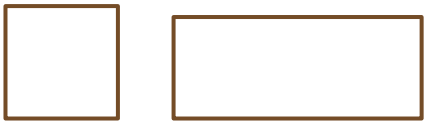

b)

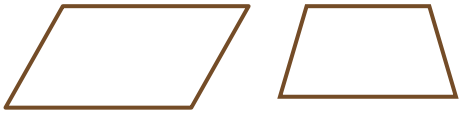

c)

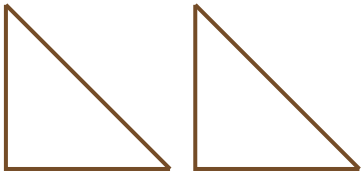

2)

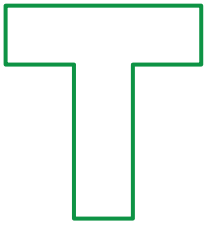

a)

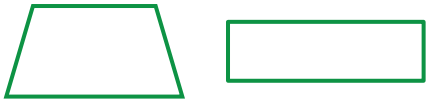

b)

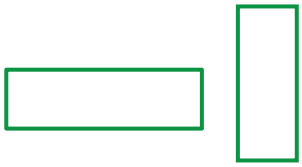

c)

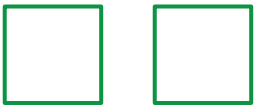

3)

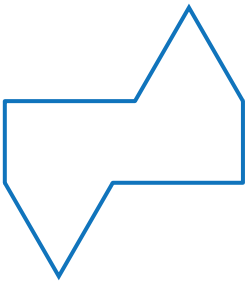

a)

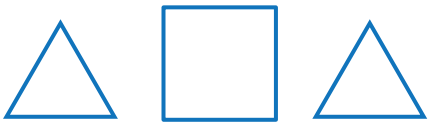

b)

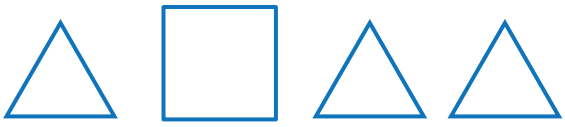

c)

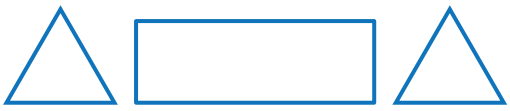

4)

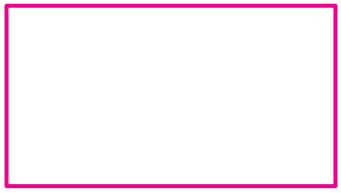

a)

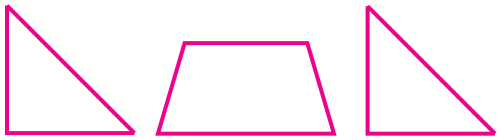

b)

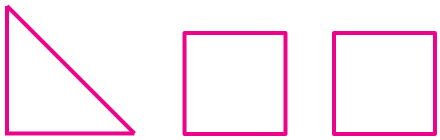

c)

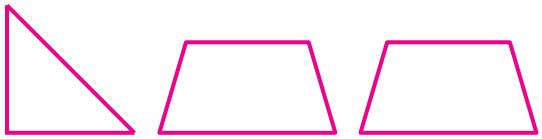

Composing 2-D shapes

Name _____

Score _____

Answer key

CD:03

Choose from the below options, the new figures you get after decomposing each shape shown below.

1)

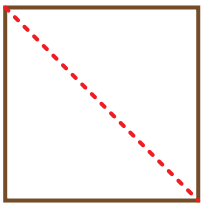

a)

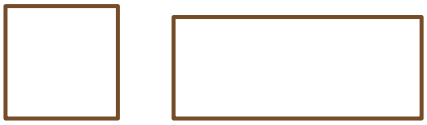

b)

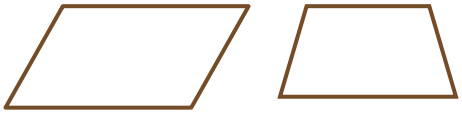

c) ✓

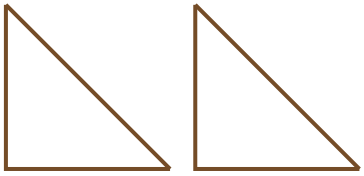

2)

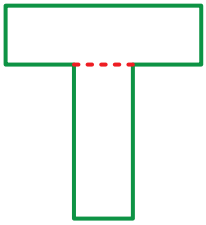

a)

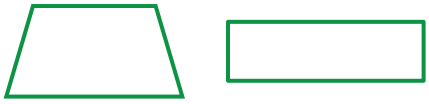

b) ✓

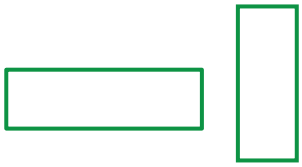

c)

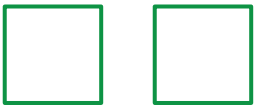

3)

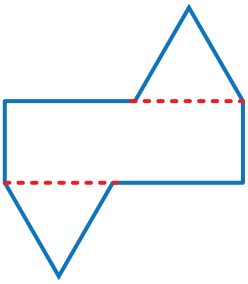

a)

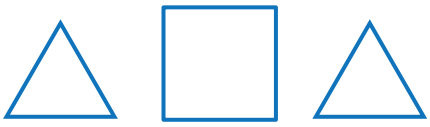

b)

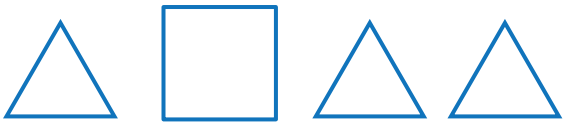

c) ✓

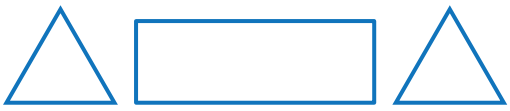

4)

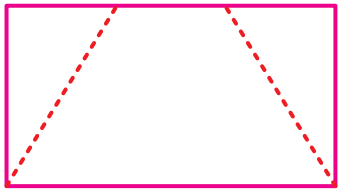

a) ✓

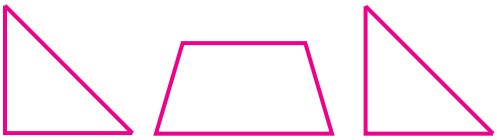

b)

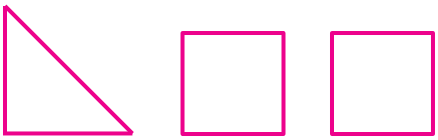

c)

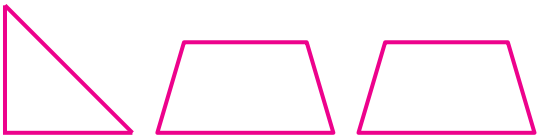