Circle the Sum

Name _____

Score _____

AS:V:05

Circle the two numbers which gives the sum shown on the penquine's hat.

1)

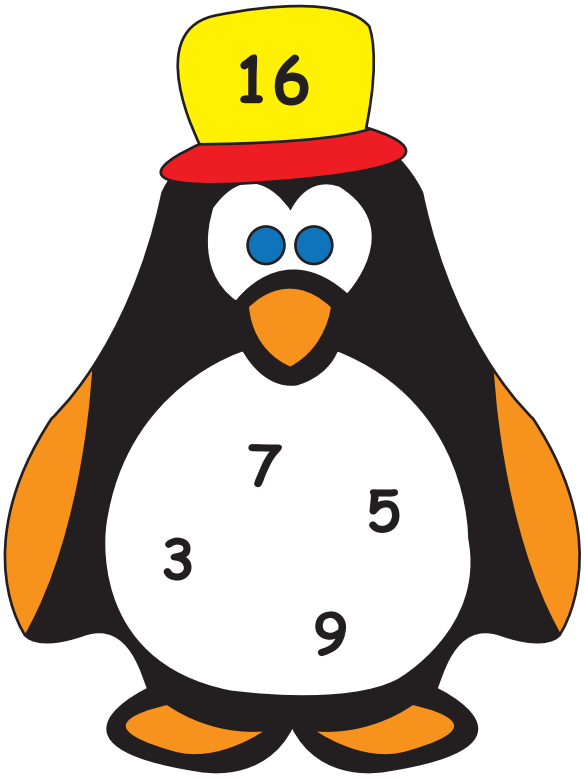

2)

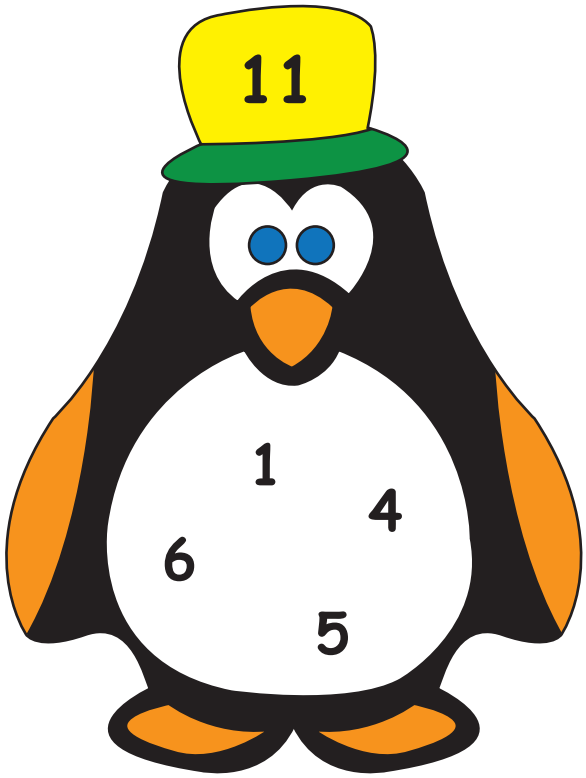

3)

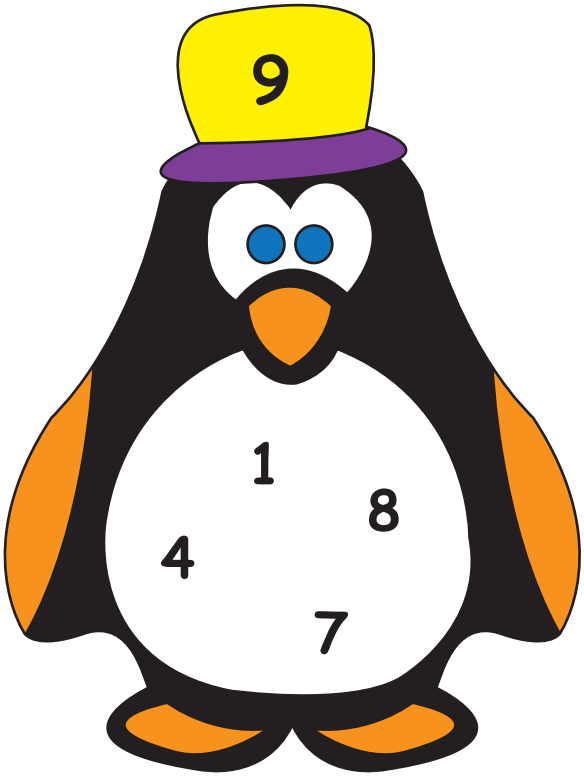

4)

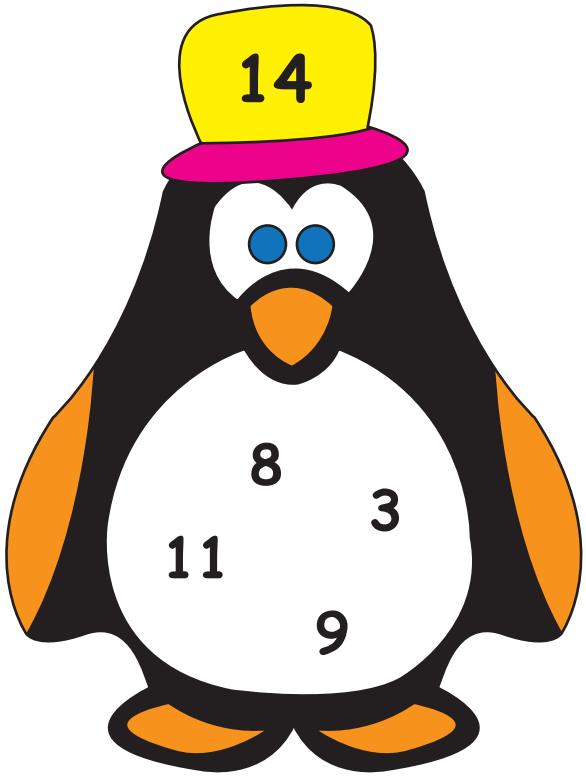

Circle the Sum

Name _____

Score _____

Answer key

AS:V:05

Circle the two numbers which gives the sum shown on the penquine's hat.

1)

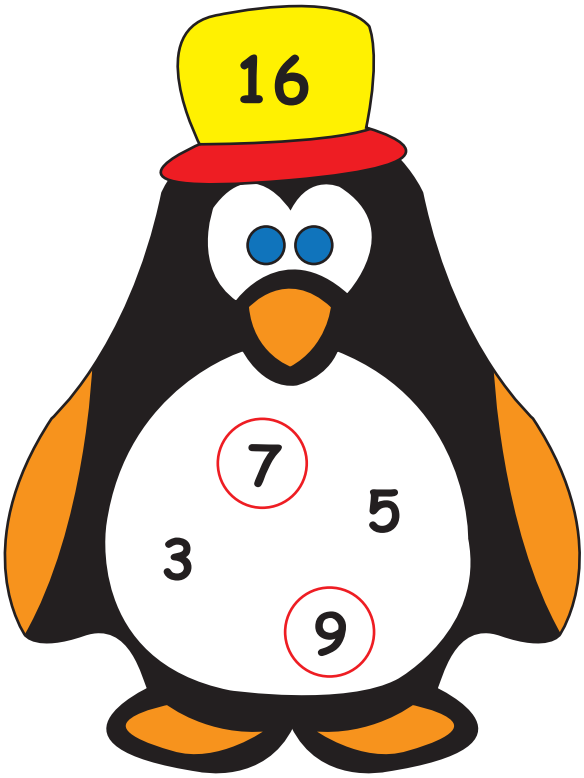

2)

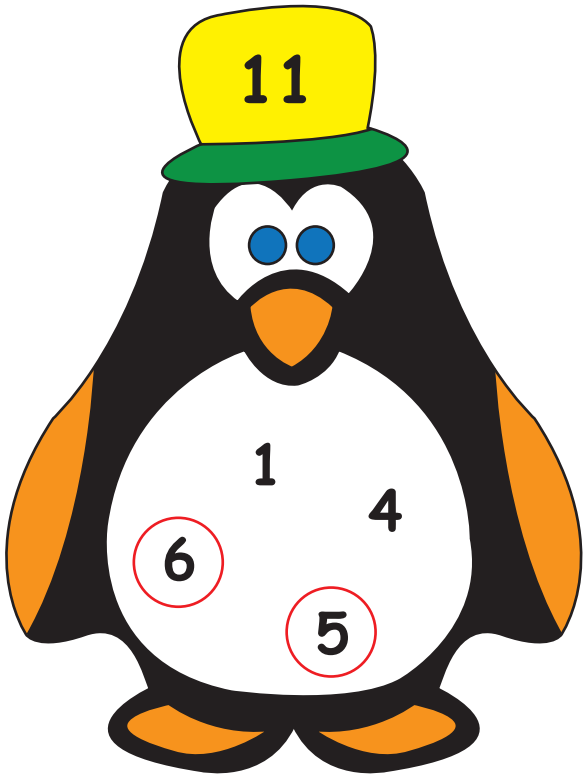

3)

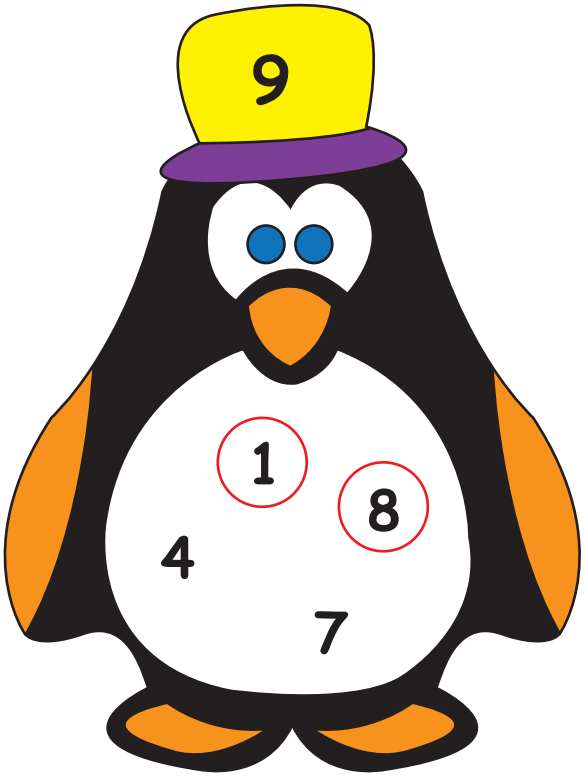

4)

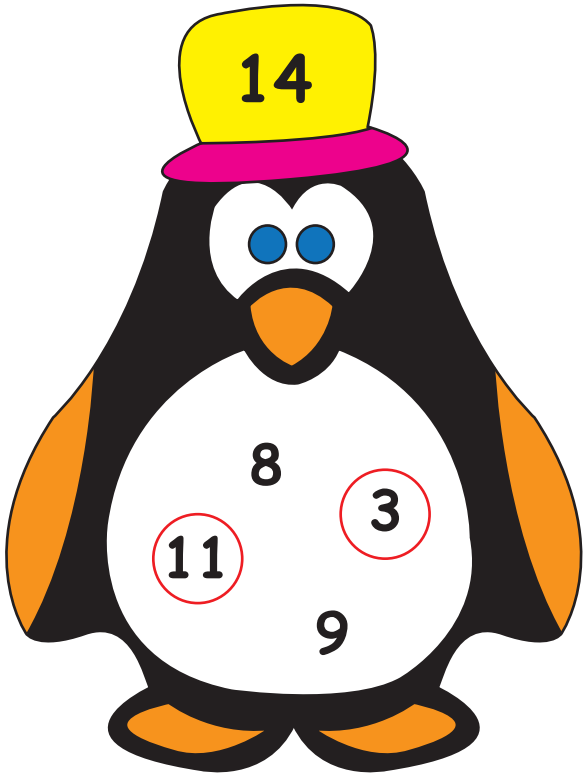