Add the Shapes

Name _____

Score _____

AS:III:14

Count and add the shapes.

1)

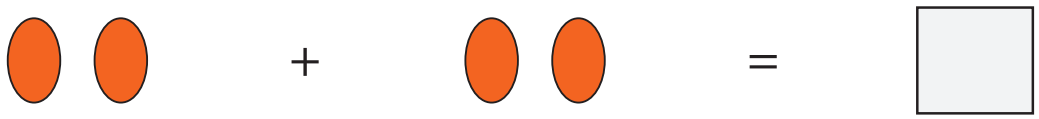

2)

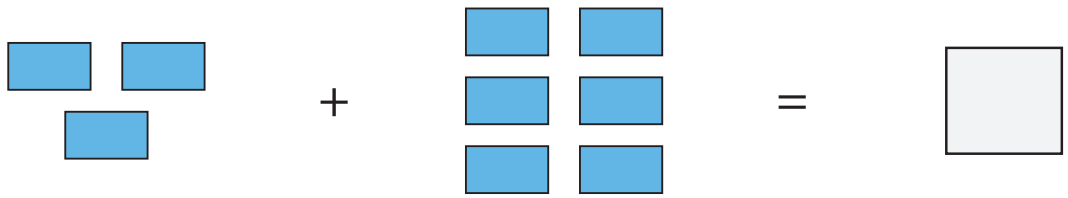

3)

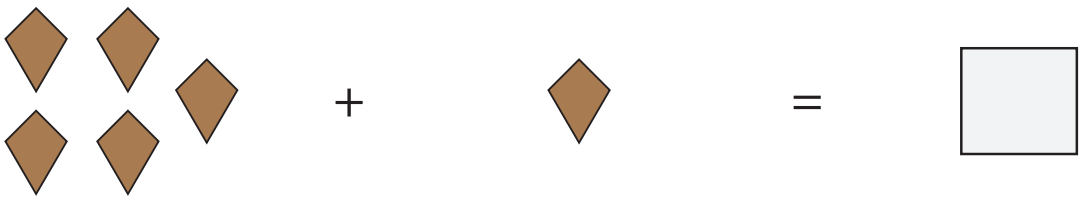

4)

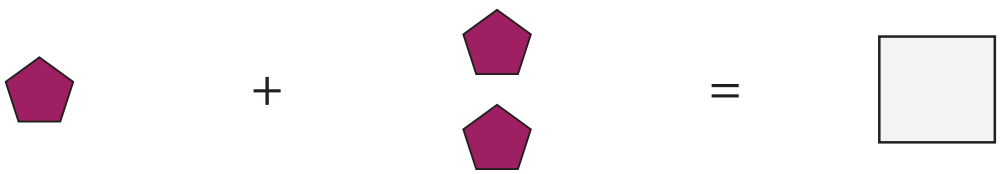

5)

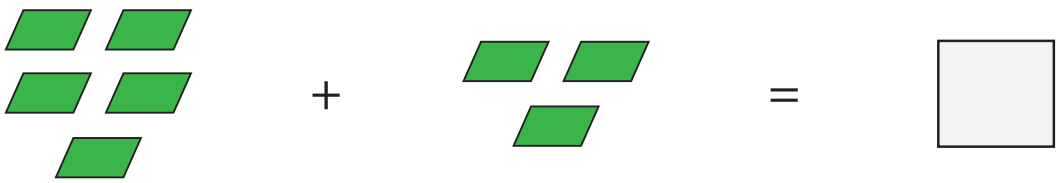

Name _____

Add the Shapes

Score _____

Answer key

AS:III:14

Count the shapes.

1)

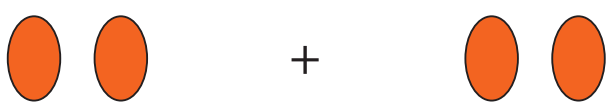

= **4**

2)

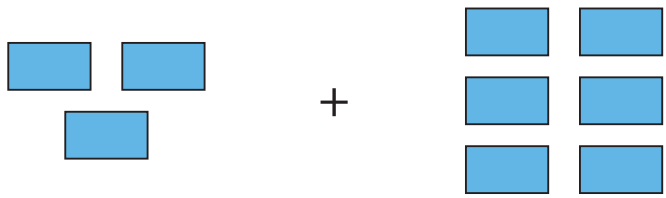

= **9**

3)

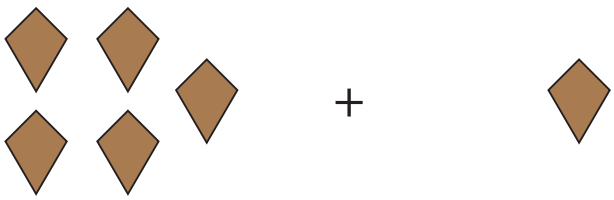

= **6**

4)

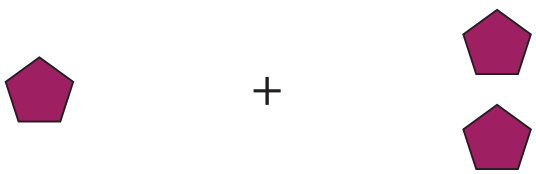

= **3**

5)

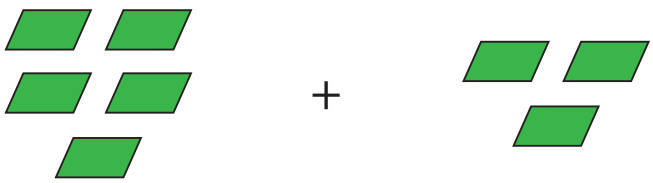

= **8**