Add the Shapes

Name _____

Score _____

AS:III:13

Count the shapes.

1)

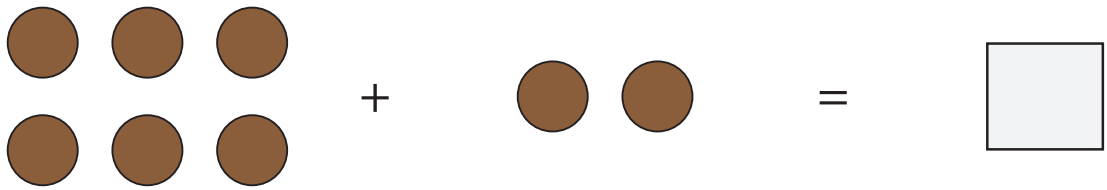

2)

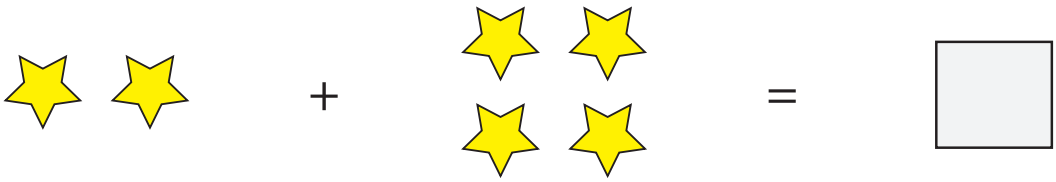

3)

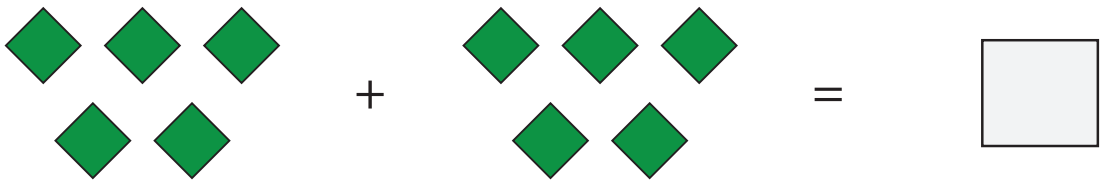

4)

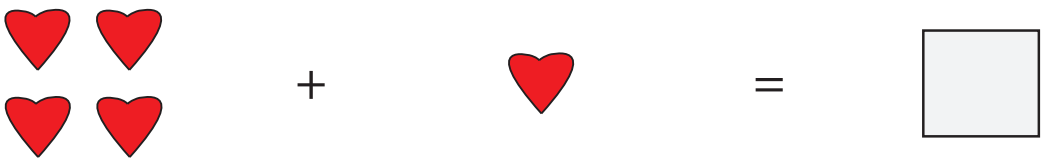

5)

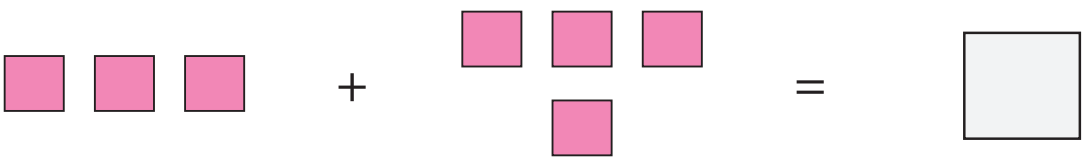

Name _____

Add the Shapes

Score _____

Answer key

AS:III:13

Count the shapes.

1) 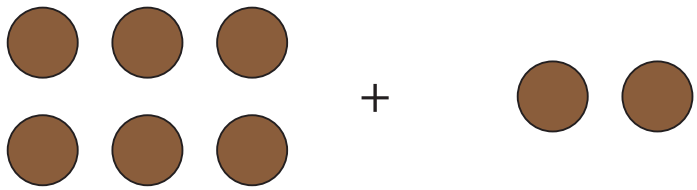 = **8**

2) 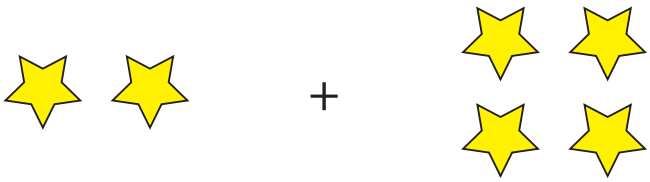 = **6**

3) 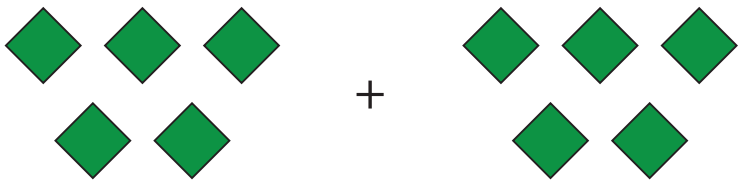 = **10**

4) 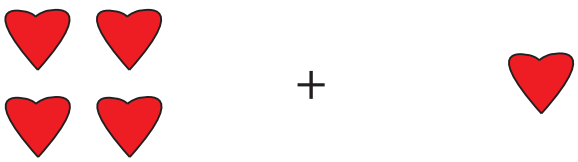 = **5**

5) 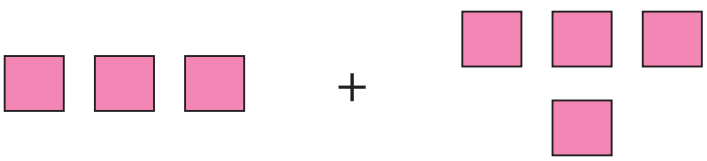 = **7**