DICE - TALLY

Name _____

Score _____

TS35

Count the number of dots in each dice, represent them using tally marks and write them down in numbers.

Dice	Tally Marks	Total
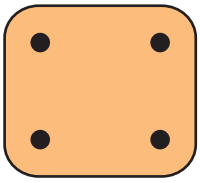		
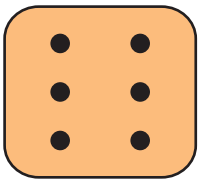		
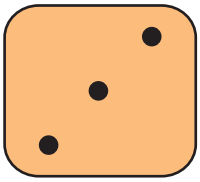		
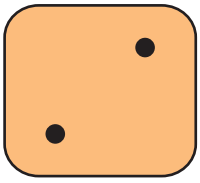		
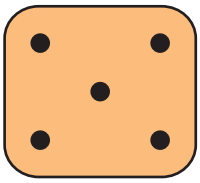		
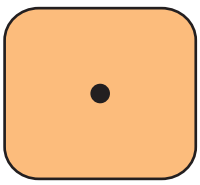		

Name _____

Score _____

DICE - TALLY

Answer key

TS35

Count the number of dots in each dice, represent them using tally marks and write them down in numbers.

Dice	Tally Marks	Total
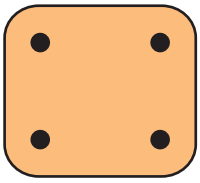	||||	4
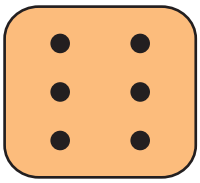	~~||||~~ |	6
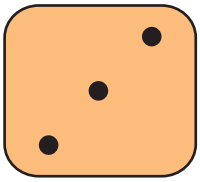	|||	3
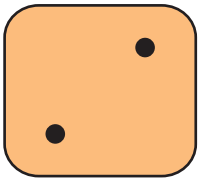	||	2
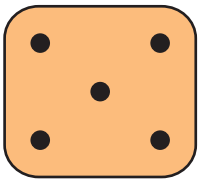	~~||||~~	5
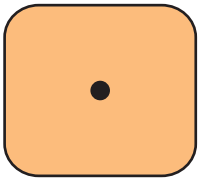	|	1