TALLY - DRAWING SHAPES

Name _____

Score _____

TS13

Count the tally marks and write them. Also draw the shape to represent the tally marks shown in each problem.

𝍸 𝍸 II	⬡	
𝍸 III	⌐	
𝍸 𝍸 𝍸	◇	
II	□	
𝍸	✚	

TALLY - DRAWING SHAPES

Name _____

Score _____

Answer key

TS13

Count the tally marks and write them. Also draw the shape to represent the tally marks shown in each problem.

12		
8		
15		
2		
5		