TALLY - COUNTING OBJECTS

Name _____

Score _____

TS08

Count the number of objects and represent them using tally marks. Write the equivalent numbers.

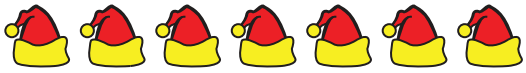		
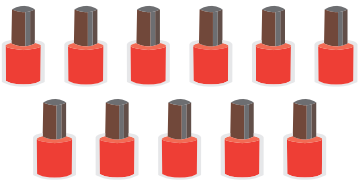		
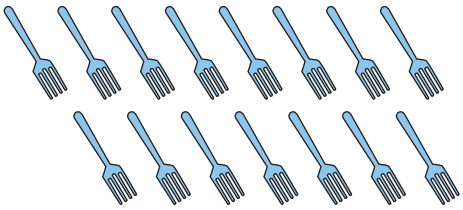		
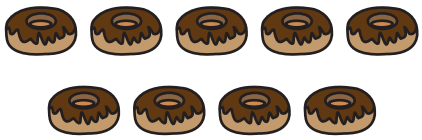		
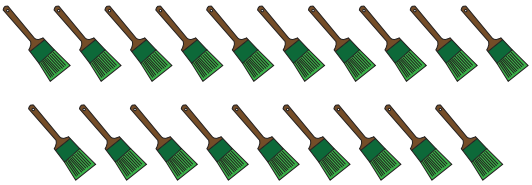		
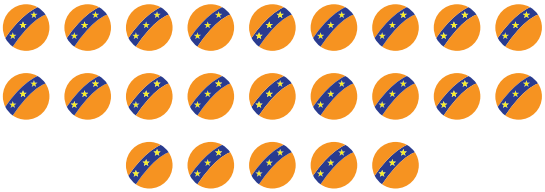		

TALLY - COUNTING OBJECTS

Name _____

Score _____

Answer key

TS08

Count the number of objects and represent them using tally marks. Write the equivalent numbers.

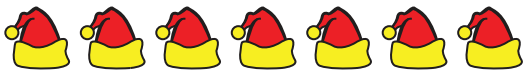	𝍸 ||	7
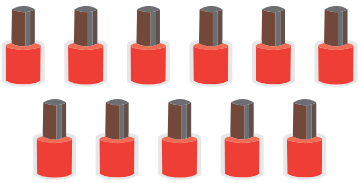	𝍸 𝍸 |	11
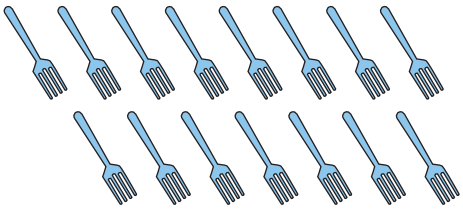	𝍸 𝍸 𝍸	15
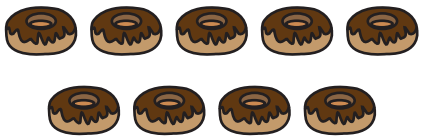	𝍸 ||||	9
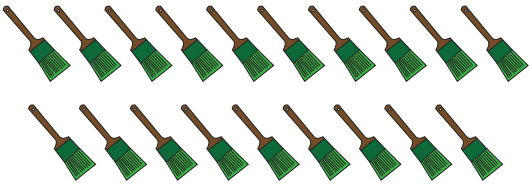	𝍸 𝍸 𝍸 ||||	19
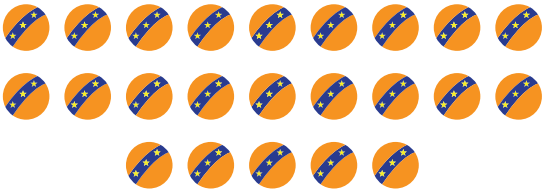	𝍸 𝍸 𝍸 𝍸 |||	23