TALLY - COUNTING OBJECTS

Name _____

Score _____

TS07

Count the number of objects and represent them using tally marks. Write the equivalent numbers.

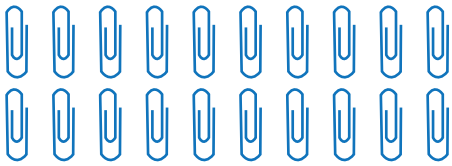		
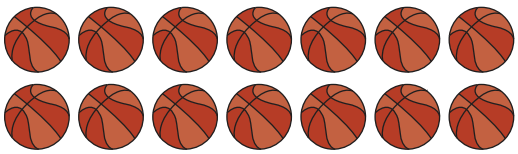		
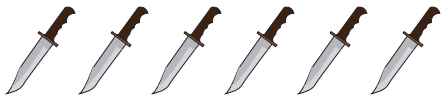		
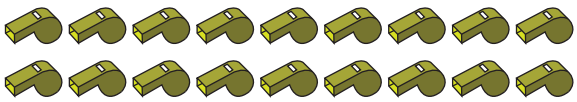		
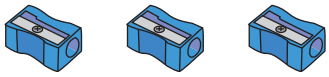		
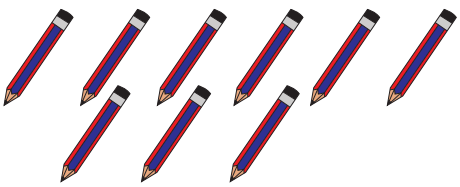		

TALLY - COUNTING OBJECTS

Name _____

Score _____

Answer key

TS07

Count the number of objects and represent them using tally marks. Write the equivalent numbers.

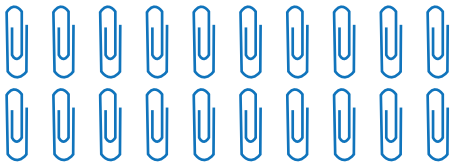	𝍸 𝍸 𝍸 𝍸	20
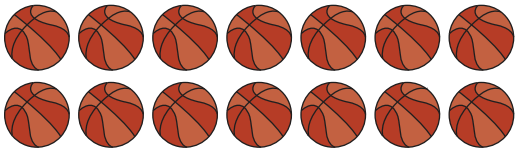	𝍸 𝍸 IIII	14
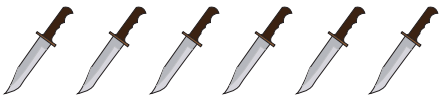	𝍸 I	6
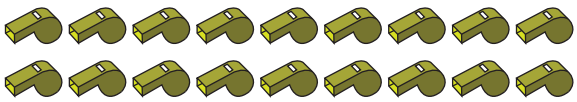	𝍸 𝍸 𝍸 III	18
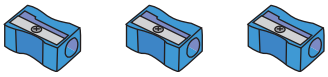	III	3
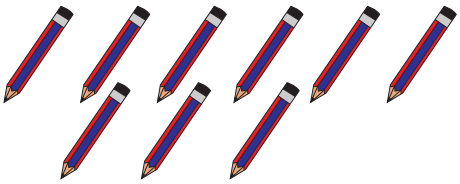	𝍸 IIII	9