# COUNTING TALLY MARKS

Name _____

Score _____

TS03

Write the equivalent number for the tally marks shown.

| | |
|---|---|
| 𝍸 𝍸 𝍸 | |
| IIII | |
| 𝍸 III | |
| 𝍸 𝍸 II | |
| 𝍸 𝍸 𝍸 𝍸 I | |
| 𝍸 𝍸 | |
| III | |
| 𝍸 𝍸 𝍸 III | |

# COUNTING TALLY MARKS

Name _____

Score _____

Answer key

TS03

Write the equivalent number for the tally marks shown.

| | |
|---|---|
| 𝍸 𝍸 𝍸 | 15 |
| IIII | 4 |
| 𝍸 III | 8 |
| 𝍸 𝍸 II | 12 |
| 𝍸 𝍸 𝍸 𝍸 I | 21 |
| 𝍸 𝍸 | 10 |
| III | 3 |
| 𝍸 𝍸 𝍸 III | 18 |