Pattern - Shapes

Name _____

Score _____

PS:26

Draw the missing shapes to complete the pattern.

1) 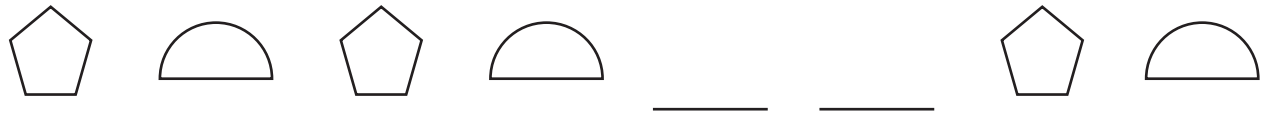

2) 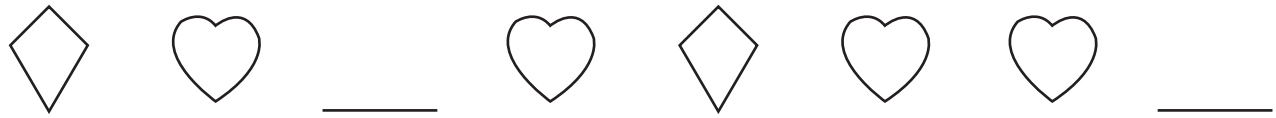

3) 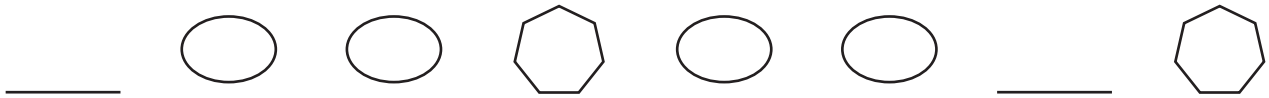

4) 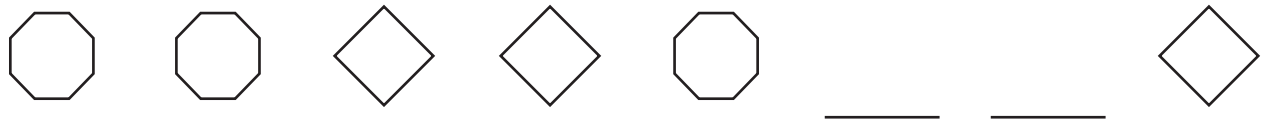

5) 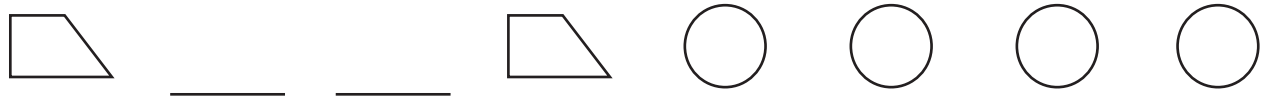

6) 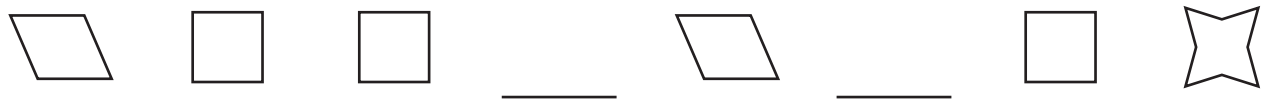

Pattern - Shapes

Name _____

Score _____

Answer key

PS:26

Draw the missing shapes to complete the pattern.

1) 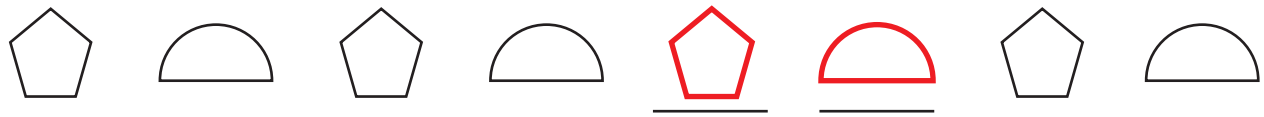

2) 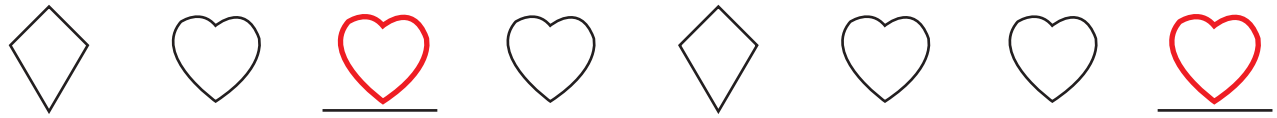

3) 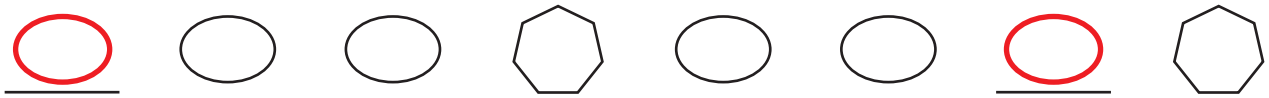

4) 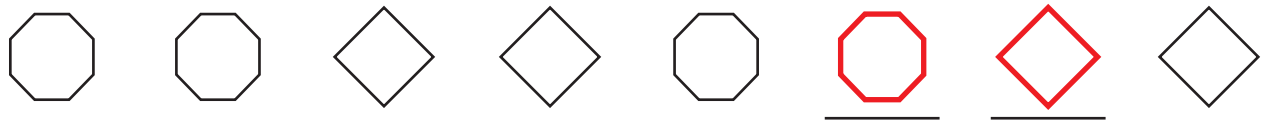

5) 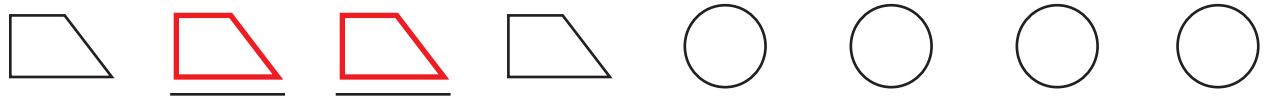

6) 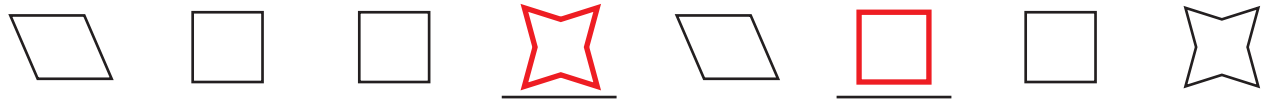